ENGINEERING DRAWING

(NSQF)

1st YEAR
(For 2 Year Trades)

(As per Revised Syllabus July 2022)

Group 19

Group 19 CTS Trades Covered

Electrician, Wireman, Electroplater, Lift & Escalator Mechanic,
Electrician Power Distribution

© NIMI
NOT TO BE REPUBLISHED

Directorate General of Training

DIRECTORATE GENERAL OF TRAINING
MINISTRY OF SKILL DEVELOPMENT & ENTREPRENEURSHIP
GOVERNMENTOF INDIA

NATIONAL INSTRUCTIONAL MEDIA INSTITUTE, CHENNAI

Post Box No. 3142, CTI Campus, Guindy, Chennai - 600 032

Engineering Drawing (NSQF) 1st Year (For 2 Year Trades)

Group 19 Engineering Trades

As per Revised syllabus July 2022 under CTS

Developed & Published by

National Instructional Media Institute
Post Box No.3142
Guindy, Chennai - 600032
INDIA
Email: chennai-nimi@nic.in
Website: www.nimi.gov.in

Copyright © 2022 National Instructional Media Institute, Chennai

First Edition : September 2022 Copies : 1000

Rs.75/-

All rights reserved.

No part of this publication can be reproduced or transmitted in any form or by any means, electronic or mechanical, including photocopy, recording or any information storage and retrieval system, without permission in writing from the National Instructional Media Institute, Chennai.

© NIMI NOT TO BE REPUBLISHED

FOREWORD

The Government of India has set an ambitious target of imparting skills to 30 crores people, one out of every four Indians, by 2020 to help them secure jobs as part of the National Skills Development Policy. Industrial Training Institutes (ITIs) play a vital role in this process especially in terms of providing skilled manpower. Keeping this in mind, and for providing the current industry relevant skill training to Trainees, ITI syllabus has been recently updated with the help of comprising various stakeholder's viz. Industries, Entrepreneurs, Academicians and representatives from ITIs.

The National Instructional Media Institute (NIMI), Chennai, has now come up with instructional material to suit the revised curriculum for **Engineering Drawing 1st Year (For 2 Year Trades)** NSQF **Group 19 Engineering Trades (Revised 2022)** under CTS will help the trainees to get an international equivalency standard where their skill proficiency and competency will be duly recognized across the globe and this will also increase the scope of recognition of prior learning. NSQF trainees will also get the opportunities to promote life long learning and skill development. I have no doubt that with NSQF the trainers and trainees of ITIs, and all stakeholders will derive maximum benefits from these IMPs and that NIMI's effort will go a long way in improving the quality of Vocational training in the country.

The Executive Director & Staff of NIMI and members of Media Development Committee deserve appreciation for their contribution in bringing out this publication.

Jai Hind

© NIMI
NOT TO BE REPUBLISHED

SHRI. ATUL KUMAR TIWARI., I.A.S.,
Secretary
Ministry of Skill Development & Entrepreneurship,
Government of India.

New Delhi - 110 001

PREFACE

The National Instructional Media Institute(NIMI) was set up at Chennai, by the Directorate General of Training, Ministry of skill Development and Entrepreneurship, Government of India, with the technical assistance from the Govt of the Federal Republic of Germany with the prime objective of developing and disseminating instructional Material for various trades as per prescribed syllabus and Craftsman Training Programme(CTS) under NSQF levels.

The Instructional materials are developed and produced in the form of Instructional Media Packages (IMPs), consisting of Trade Theory, Trade Practical, Test and Assignment Book, Instructor Guide, Wall charts, Transparencies and other supportive materials. The above material will enable to achieve overall improvement in the standard of training in ITIs.

A national multi-skill programme called SKILL INDIA, was launched by the Government of India, through a Gazette Notification from the Ministry of Finance (Dept of Economic Affairs), Govt of India, dated 27th December 2013, with a view to create opportunities, space and scope for the development of talents of Indian Youth, and to develop those sectors under Skill Development.

The emphasis is to skill the Youth in such a manner to enable them to get employment and also improve Entrepreneurship by providing training, support and guidance for all occupation that were of traditional types. The training programme would be in the lines of International level, so that youths of our Country can get employed within the Country or Overseas employment. The **National Skill Qualification Framework (NSQF)**, anchored at the National Skill Development Agency(NSDA), is a Nationally Integrated Education and competency-based framework, to organize all qualifications according to a series of **levels of Knowledge, Skill and Aptitude.** Under NSQF the learner can acquire the Certification for Competency needed at any level through formal, non-formal or informal learning.

The **Engineering Drawing** 1st Year (For 2 Year Trades) NSQF Group 19 - Engineering Trades (Revised 2022) under CTS is one of the book developed by the core group members as per the NSQF syllabus.

The **Engineering Drawing** 1st Year (For 2 Year Trades) NSQF Group 19 - Engineering Trades under (Revised 2022) CTS as per NSQF is the outcome of the collective efforts of experts from Field Institutes of DGT, Champion ITI's for each of the Sectors, and also Media Development Committee **(MDC)** members and Staff of **NIMI.** NIMI wishes that the above material will fulfill to satisfy the long needs of the trainees and instructors and shall help the trainees for their Employability in Vocational Training.

NIMI would like to take this opportunity to convey sincere thanks to all the Members and Media Development Committee (MDC) members.

NOT TO BE REPUBLISHED © NIMI

Chennai - 600 032 **EXECUTIVE DIRECTOR**

ACKNOWLEDGEMENT

The National Instructional Media Institute (NIMI) sincerely acknowledge with thanks the co-operation and contribution of the following Media Developers to bring this IMP for the course **Engineering Drawing 1st Year (For 2 Year Trades) Group 19 - Engineering Trades** as per NSQF Revised 2022.

MEDIA DEVELOPMENT COMMITTEE MEMBERS

Shri. M. Sangara pandian	-	Training Officer (Retd.) CTI, Govt. of India, Guindy, Chennai - 32.
Shri. G. Sathiamoorthy	-	Jr.Training Officer - SG (Retd.) Govt I.T.I, Trichy, DET - Tamilnadu.
Shri. R. N. Krishnasamy	-	Vocational Instructor (Retd.) MDC Member, NIMI, Chennai - 32.
Shri. D. S. Varadarajulu	-	DD/Principal (Retd), Govt. I.T.I., Ambattur, Chennai.
Shri. C.C. Subramanian	-	Training Officer (Retd.) Balamandir PHMITI, Chennai - 17.

NIMI CO-ORDINATORS

Shri. Nirmalya Nath	-	Deputy General Manager, NIMI, Chennai - 32.
Shri. G. Michael Johny	-	Manager, NIMI, Chennai - 32.

NIMI records its appreciation of the **Data Entry, CAD, DTP Operators** for their excellent and devoted services in the process of development of this IMP.

NIMI also acknowledges with thanks, the efforts rendered by all other staff who have contributed for the development of this book.

© NIMI NOT TO BE REPUBLISHED

INTRODUCTION

Theory and procedure along with the related exercises for further practice

This book on theory and procedure along with related exercises contains theoretical information on **1st Year Engineering drawing** NSQF (For 2 Year Revised syllabus July 2022 Group 19 - Engineering Trades) and procedure of drawing/ sketching different exercise for further practice are also available. Wherever required, BIS specification has been used.

Exercise for further practice

The practice exercise is given with Theory and procedure for 1st Year book made obsolete as it was felt that, it is very difficult to work in workbook using drawing instruments. It is well known fact that, any drawing is prepared on suitable standard size of drawing sheets only.

The instructor is herewith advised to go through the instructions given below and to follow them in view of imparting much drawing skill in the trainees.

Acquiring the above said ability and doing small drawings is not a simple task. These books will provide a good platform for achieving the said skills.

Time allotment:

Duration of 1st Year : 40 Hrs

Sl. No.	Topic	Exercise No.	Time Allotment
1	Introduction to Engineering Drawing and Drawing Instruments	1.1.01 - 1.1.05	2
2	Free hand drawing	1.2.06 - 1.2.08	6
3	Drawing of Geometrical Figures	1.3.09 - 1.3.12	4
4	Dimensioning Practice	1.4.13	2
5	Symbolic Representation	1.5.14	4
6	Reading of Electrical Circuit Diagram	1.6.15	14
7	Reading of Electrical Layout drawing	1.7.16	8
			40 Hrs

Instructions to the Instructors

It is suggested to get the drawing prepared on A4/A3 sheets preferably on only one side. If separate table and chair facility is available for every trainee then it is preferred to use A3 sheets and if the drawing hall is provided with desks then A4 sheets may be used. However while preparing bigger drawings on A4 sheets suitable reduction scale to be used or multiple sheets may be used for detailed and assembly drawings.

First the border and the title block to be drawn only for the first sheet of the chapter. Eg. for conical sections only first sheet will have the title block whereas the rest of the sheets of that chapter will have only borders.

Serial number of sheet and total no. of sheets to be mentioned on each sheet.

The completed sheet to be punched and filled in a box file/ suitable files and preserved by the trainees carefully after the approval of instructor, VP and Principal of the Institute.

The file may be referred by the authority before granting the internal marks at the end of the Year.

© NIMI NOT TO BE REPUBLISHED

CONTENTS

Exercise No.	Topic of the Exercise	Page No.
	Introduction to Engineering Drawing and Drawing Instruments	
1.1.01	Introduction to engineering drawing and drawing instruments	1
1.1.02	Conventions	4
1.1.03	Sizes and layout of drawing sheets	5
1.1.04	Title block, its position and content	7
1.1.05	Drawing instruments	11
	Free hand drawing	
1.2.06	Free hand drawing of - Geometrical figures and blocks with dimension	16
1.2.07	Free hand drawing of - Transferring measurement from the given object to the free hand sketches	20
1.2.08	Free hand drawing of hand tools	24
	Drawing of Geometrical Figures	
1.3.09	Drawing of geometrical figures - Angle & triangle	30
1.3.10	Drawing of geometrical figures - Circle	33
1.3.11	Geometrical figures - Square, rectangle and parallelogram	35
1.3.12	Lettering and numbering - Single stroke	37
	Dimensioning Practice	
1.4.13	Dimensioning Practice - Types of arrowhead	41
	Symbolic Representation	
1.5.14	Symbolic representation - Different electrical symbols used in the related trades	43
	Reading of Electrical Circuit Diagram	
1.6.15	Reading of electrical circuit diagram	47
	Reading of Electrical Layout drawing	
1.7.16	Reading of electrical layout drawing	51

© NIMI NOT TO BE REPUBLISHED

LEARNING / ASSESSABLE OUTCOME

On completion of this book you shall be able to

- **Read and apply engineering drawing for different application in the field of work.**

SYLLABUS

1st Year **Group 19 - Revised syllabus July 2022** **Duration: 1 Year**

2 Year Engineering trades under CTS

CTS Trades Covered: Electrician, Wireman, Electroplater, Lift & Escalator Mechanic, Electrician Power Distribution

S.no.	Syllabus	Time in Hrs
1	Introduction to Engineering Drawing and Drawing Instruments – • Conventions • Sizes and layout of drawing sheets • Title Block, its position and content • Drawing Instruments	2
2	Free hand drawing of - • Geometrical figures and blocks with dimension • Transferring measurement from the given object to the free hand sketches. • Free hand drawing of hand tools.	6
3	Drawing of Geometrical figures: • Angle, Triangle, Circle, Rectangle, Square, Parallelogram. • Lettering & Numbering - Single Stroke.	4
4	Dimensioning Practice • Types of arrowhead	2
5	Symbolic representation - • Different electrical symbols used in the related trades	4
6	Reading of Electrical Circuit Diagram	14
7	Reading of Electrical Layout drawing	8
	Total	**40**

© NIMI NOT TO BE REPUBLISHED

Introduction to engineering drawing and drawing instruments

Communication

There are many different ways of communicating ideas, information, instructions, requests, etc. They can be transmitted by signs or gestures, by word of mouth, in writing, or graphically. In an industrial context the graphical method is commonly used with communication is achieved by means of engineering drawings.

If oral and written communication only were used when dealing with technical matters, misunderstandings could arise, particularly in relation to shape and size. The lack of a universal spoken language makes communication and understanding even more difficult because of the necessity to translate both words and meaning from one language to another.

However, the universally accepted methods used in graphical communication through engineering drawings eliminate many of these difficulties and make it possible for a drawing prepared by a British designer to be correctly interpreted or "read" by, for example, his German, French or Dutch counterparts.

Equally important, the components shown on the drawings could be made by suitably skilled craftsmen of any nationality provided they can "read" an engineering drawing.

Conventionally prepared engineering drawings provide the main means of communication between the "ideas" men (the designers and draughtsman) and the craftsmen (machinists, fitters, assemblers, etc.). For the communication to be effective, everyone concerned must interpret the drawing in the same way. Only then will the finished product be exactly as the designer envisages it.

To ensure uniformity of interpretation, the British Standards Institution has prepared a booklet entitled BS 308:1972, Engineering Drawing Practice. Now in three parts, this publication recommends the methods which should be adopted for the preparation of drawing used in the engineering industry.

The standards and conventions in most common use and hence those required for a basic understanding of engineering drawing are illustrated and explained in this book.

Language

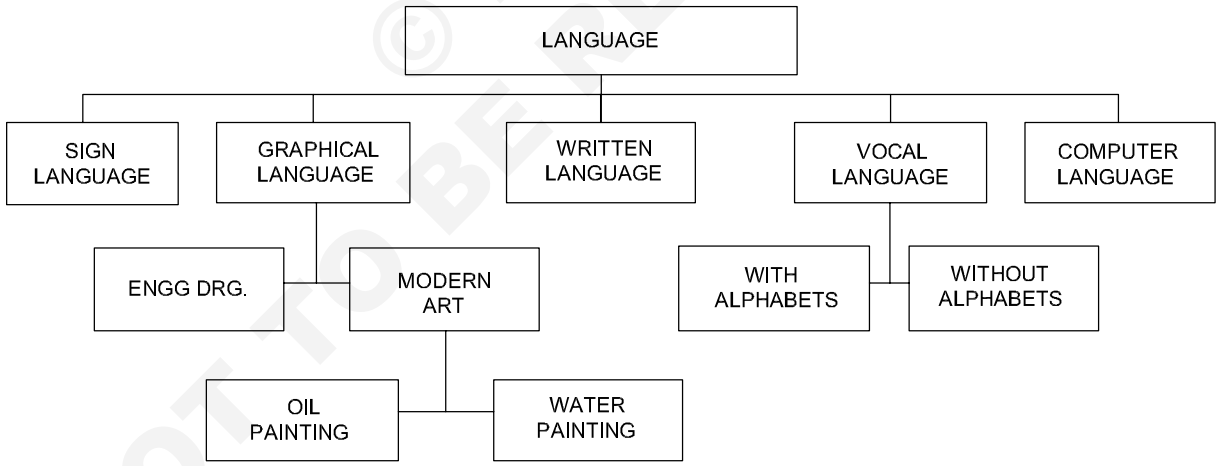

Fig 1

1 It is the media of communication (Fig 1)

EDNEL110111

© NIMT NOT TO BE REPUBLISHED

Conclusion

Effective communication is possible when graphical language is supported by written language/vocal language and vice versa.

Engineering drawing is a language that uses both graphical language and written language for effective communication.

Engineering drawing is a graphical language that also uses written language for effective communication.

The importance of Engineering Drawing

The economic success of any country is mainly dependent on its industrial development. Due to globalization, any industry in our country is expected to be of a global market standard. For the above-mentioned reasons, our Indian products require very high quality for their size, dimension, fit, tolerance, and finish etc.

To produce the best standard product, all the technical personnel (Engineers to Craftsman) in an industry must have a sound knowledge of engineering drawing because engineering drawing is the language of engineers. Engineering drawing is a universal language. Different types of lines make up their alphabets. Technical personnel in any industry, including craftsman, are expected to communicate anything concerning a part or a component by means of drawings involving lines, symbols, conventions, abbreviations etc.

With our spoken languages, it is impossible to express the details of a job or a product. Engineering drawing knowledge and practise are a must for designing or producing a component or part. Even a small mistake in the drawing may reflect very badly on the product. Therefore, reading and doing engineering drawings are very essential for craftsmen and engineers.

A drawing is a graphical representation of an object, or part of it, and is the result of creative thought by an engineer or technician. When one person sketches a rough map in giving direction to another, this is graphic communication. Graphic communication involves using visual materials to relate ideas drawings, photographs, slides, transparencies, and sketches are all forms of graphic communication. Any medium that uses a graphic image to aid in conveying a message, instructions, or an idea is involved in graphic communication.

One of the most widely used forms of graphic communication is the drawing. Technically, it can be defined as **"a graphic representation of an idea, a concept or an entity which actually or potentially exists in life"**

Drawing is one of the oldest forms of communicating, dating back even farther than verbal communication. The drawing itself is a method of communicating necessary information about an abstract, such as an idea or concept or a graphic representation of some real entity, such as a machine part, house or tools. There are two basic types of drawings: Artistic and Technical drawings.

Technical drawings

Technical drawings allows efficient communication among engineers and can be kept as a record of the planning process. Since a picture is worth a thousand words, a technical drawing is a much more effective tool for engineers than a written plan.

The technical drawing, on the other hand is not subtle, or abstract. It does not require an understanding of its creator, only on understanding of technical drawings. A technical drawing is a means of clearly and concisely communicating all of the information necessary to transform an idea or a concept in to reality. Therefore, a technical drawing often contains more than just a graphic representation of its subject. It also contains dimensions, notes and specifications.

Fields of use

Technical drawing is the preferred method of drafting in all engineering fields, including, but not limited to, civil engineering, electrical engineering, mechanical engineering and architecture.

Purpose of studying engineering drawing

1 To develop the ability to produce simple engineering drawing and sketches based on current practice

2 To develop the skills to read manufacturing and construction drawings used in industry.

3 To develop a working knowledge of the layout of plant and equipment.

4 To develop skills in abstracting information from calculation sheets and schematic diagrams to produce working drawings for manufacturers, installers and fabricators.

Main types of Engineering drawing

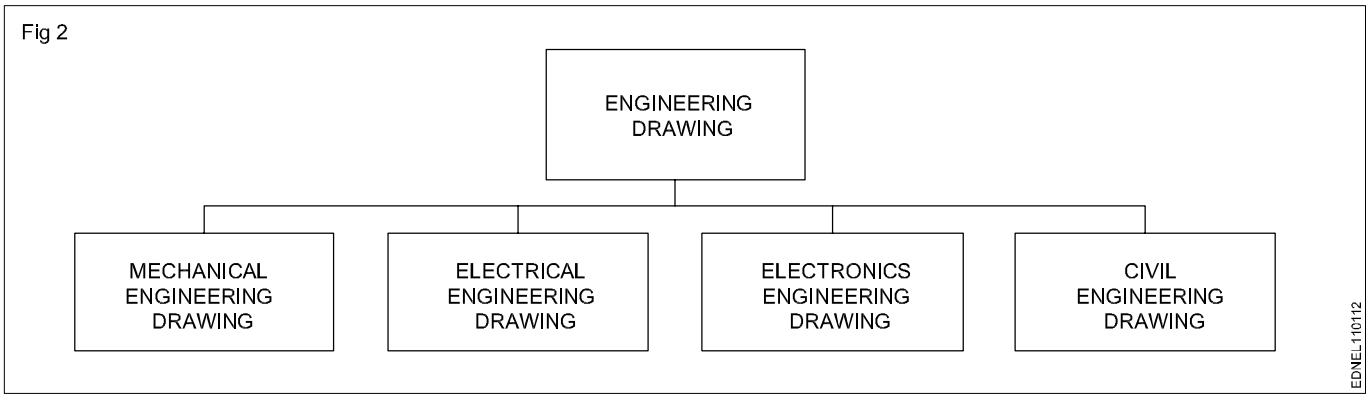

Fig 2

Regardless of branch of engineering the engineering drawing is used. However based on the major engineering branches, engineering drawing can be classified as follows: (Fig 2)

Mechanical Engineering drawings

Some examples of mechanical engineering drawings are part and assembly drawings, riveted joints, welded joints, fabrication drawings, pneumatics and hydraulics drawings, pipeline diagrams, keys coupling drawings etc. (Fig 3&4)

Electrical Engineering drawing

Wiring diagrams of home and industries, circuit diagrams, electrical installation drawings etc.

Example

The voltage supply to a filament lamp is 10.8V. The voltage should be 12V. (Fig 5)

NOT TO BE REPUBLISHED

Mechanical Engineering Drawings (Fig 3&4)

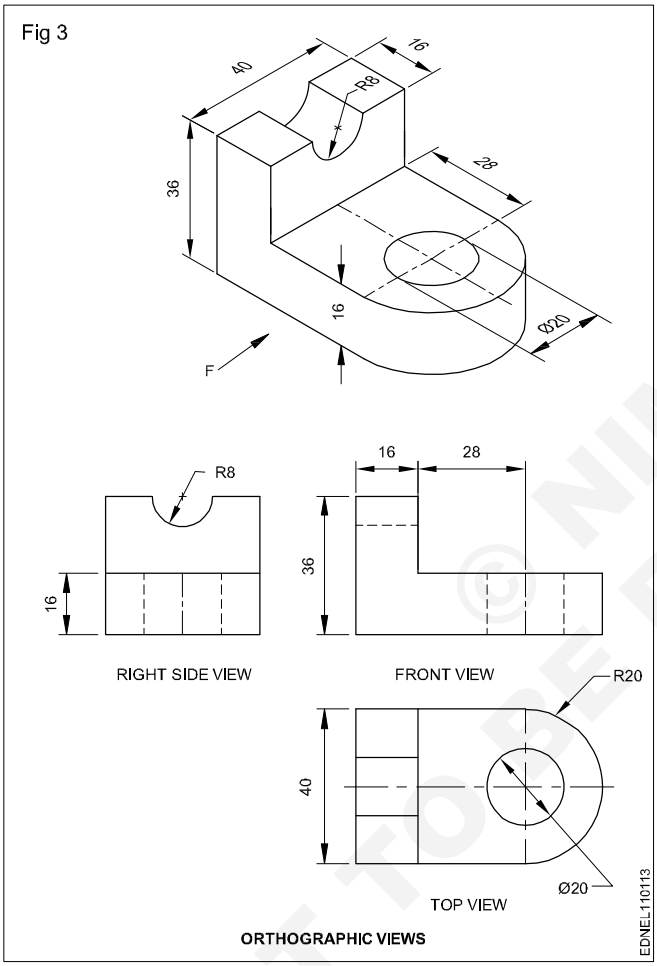

Fig 3

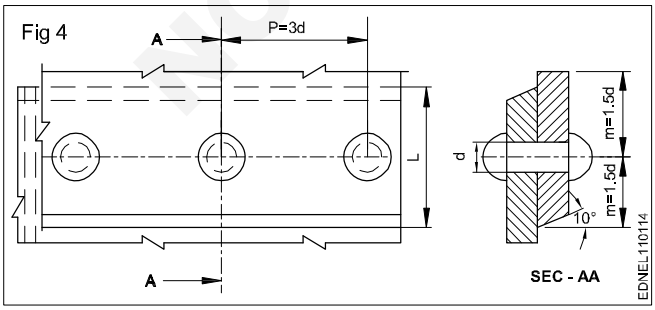

Fig 4

Electrical Engineering Drawing (Fig 5)

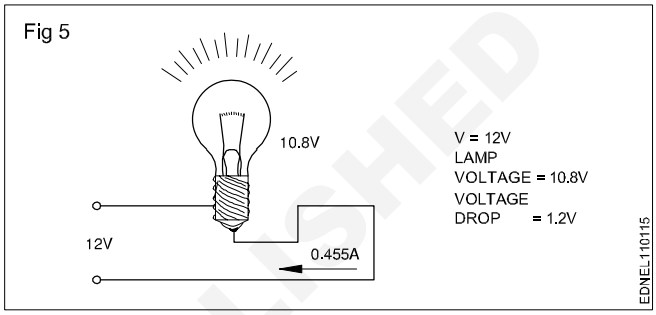

Fig 5

Electronics Engineering Drawing

Audio amplifier (Fig 6)

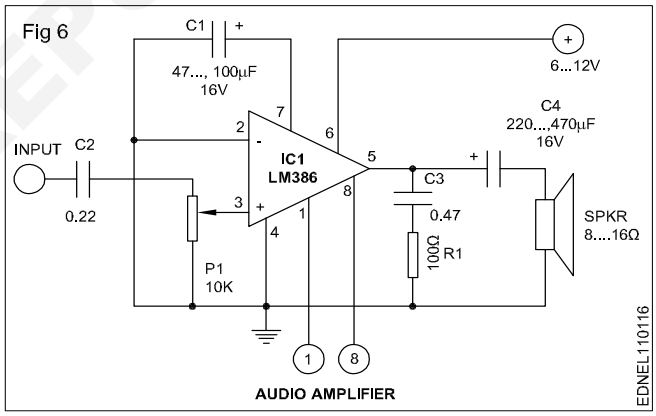

Fig 6

Civil Engineering Drawing (Fig 7)

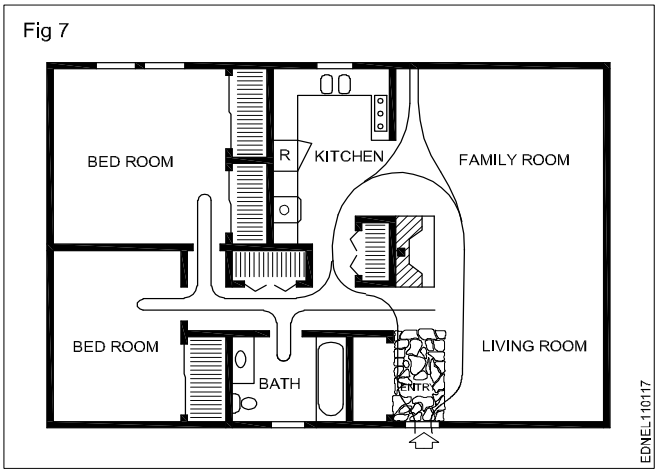

Fig 7

© NIMI NOT TO BE REPUBLISHED

Conventions

TYPE	CONVENTION	MATERIALS
Metals	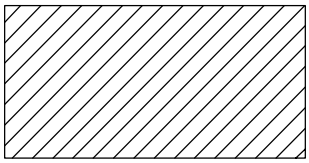	Steel, Cast Iron, Copper and its Alloys, Aluminium and its alloy, etc
	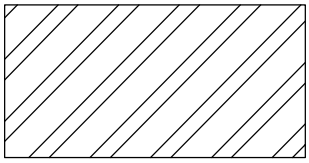	Lead, Zinc, Tin, White-metal, etc.
Glass	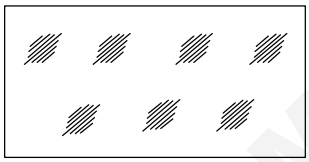	Glass
Packing and Insulating materials	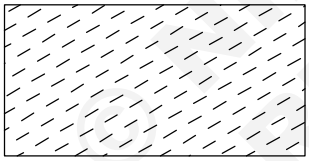	Porcelain, Stoneware, Marble, Slate etc
	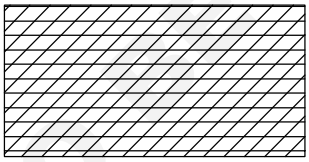	Asbestos, Fibre, Felt, Synthetic resin products, Paper, Cork, Linoleum, Rubber, Leather, Wax, insulating & Filling Materials etc
Liquid	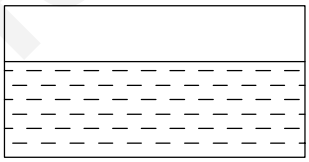	Water, Oil, Petrol, Kerosene etc
Wood	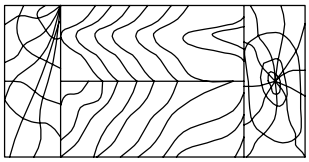	Wood, Plywood etc
Concrete	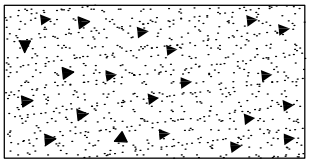	Concrete

NOT TO BE REPUBLISHED

Sizes and layout of drawing sheets

Size of drawing sheets (in mm): While being worked on or handled, the drawing sheets are prone to tear along the edges. So slightly larger(untrimmed) sheets are preferred. They are trimmed afterwards. IS:10811:1983 lays down such as designation of preferred trimmed and untrimmed sizes.

Designation of sheets: The drawing sheets are designated by symbols such as A0, A1, A2, A3, A4 and A5. A0 being the largest and A5 is smallest. Table 1 below gives the length and breadth of the above sizes of sheets. (Trimmed and untrimmed)

The relationship between two sides is same as that between a side of a square and its diagonal.

TABLE 1

Designation	Trimmed size	Untrimmed size
A0	841 x 1189	880 x 1230
A1	594 x 841	625 x 880
A2	420 x 594	450 x 625
A3	297 x 420	330 x 450
A4	210 x 297	240 x 330
A5	148 x 210	165 x 240

Special elongated series increasing its widths, double, treble etc. are denoted as follows A3 x 3, A3 x 4, A4 x 3, A4 x 4, A4 x 5. Please refer Table 2.

TABLE 2

Special elongated series

Designation	Size
A3 x 3	420 x 891
A3 x 4	420 x 1189
A4 x 3	297 x 630
A4 x 4	297 x 841
A4 x 5	297 x 1051

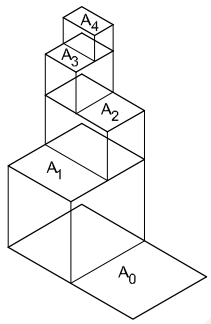

Fig 1

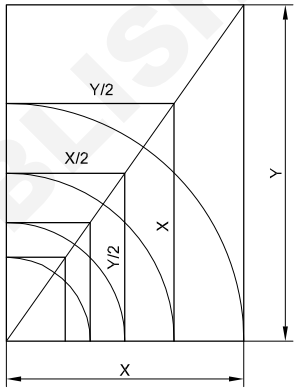

Fig 2

Fig 1 & 2 shows how the sheet sizes are formed by halving/ doubling and similarity of format.

White drawing papers that do not turn yellow on exposure to air are used for finished drawings, maps, charts and drawings for photographic reproductions.

For pencil layouts and working drawings, cream-coloured papers are best suited.

Quality drawing paper: The drawing papers should have sufficient teeth or grain to take the pencil lines and withstand repeated erasing.

To get uniform lines, backing paper is to be placed on the drawing board before fixing drawing/tracing paper,. Before starting the drawing, the layout should be drawn. (Ref: IS:10711)

HALVING AND DOUBLING

EDNEL110311

SIMILARITY OF FORMATIONS

EDNEL110312

The following is the method of folding printed drawing sheets as recommended by BIS. (Fig 3)

Method of folding of printed drawing sheets as per BIS SP: 46-2003

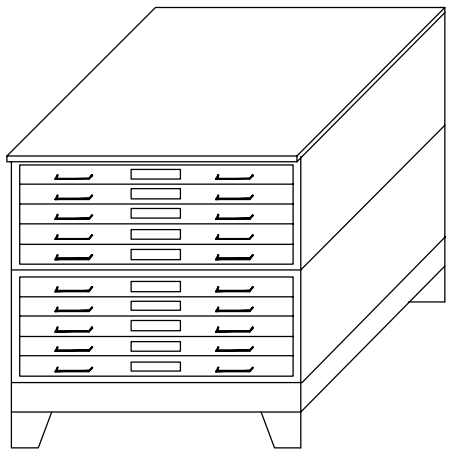

Fig 4

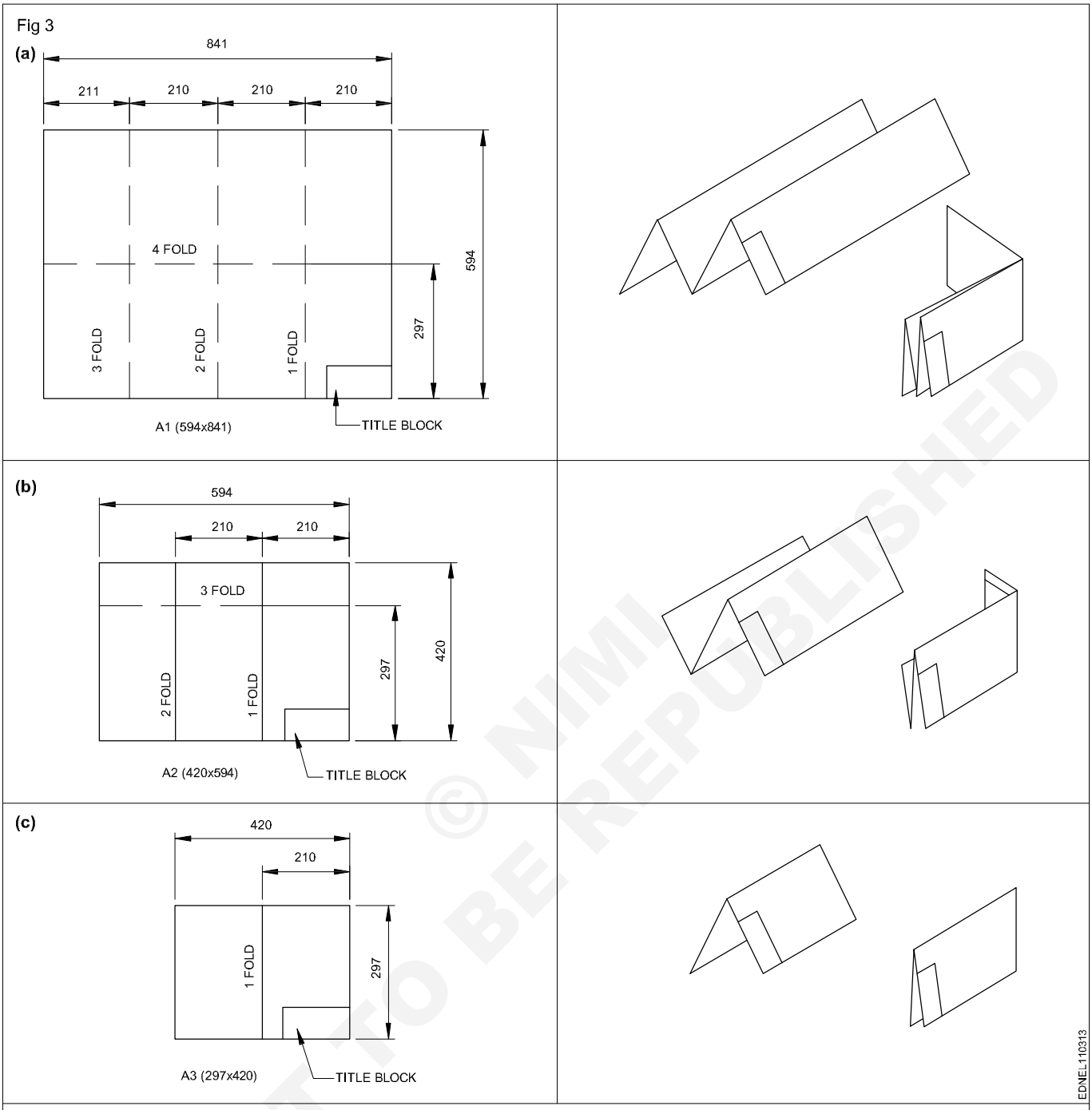

When drawings sheets are in more numbers, they have to be folded and kept in order to save the trace required for preserving them (Fig 4).

DRAWING CABINET

EDNEL110314

© NIMI NOT TO BE REPUBLISHED

Method of folding printed drawing sheets (Fig 3)

METHOD OF FOLDING OF PRINTED DRAWING SHEETS

© NIMI NOT TO BE REPUBLISHED

Title block, its position and content

Layout of drawing sheet

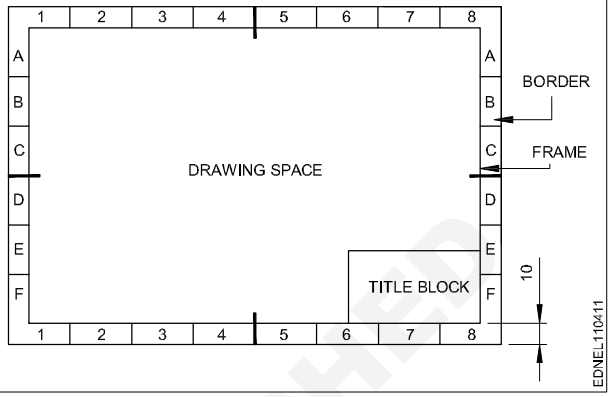

Fig 1

As a standard practice, sufficient margins are to be provided on all sides of the drawing sheet. The drawing sheet should have drawing space and title space. A typical layout of a drawing sheet is shown in the (Fig 1 & 2).

Title Block - 1

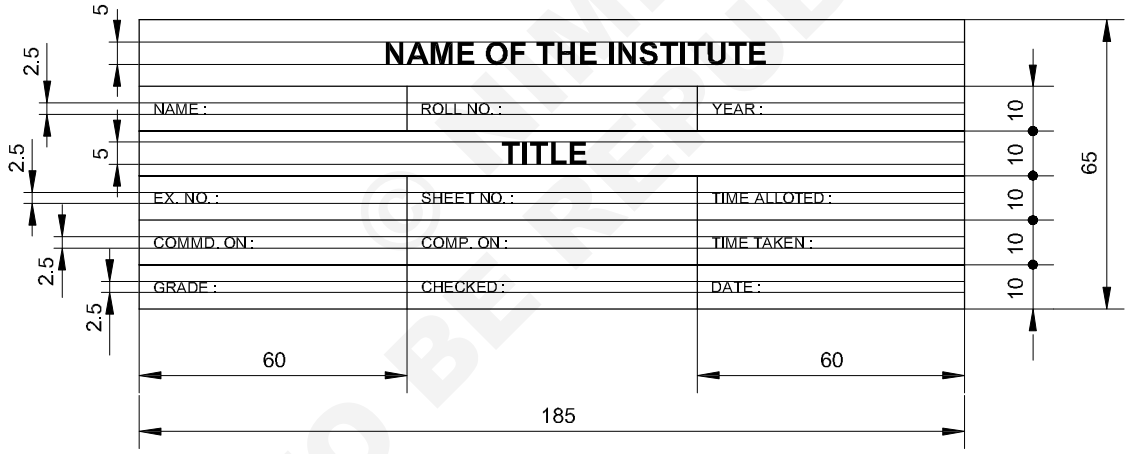

Fig 2

© NIMI NOT TO BE REPUBLISHED

Title Block - 2

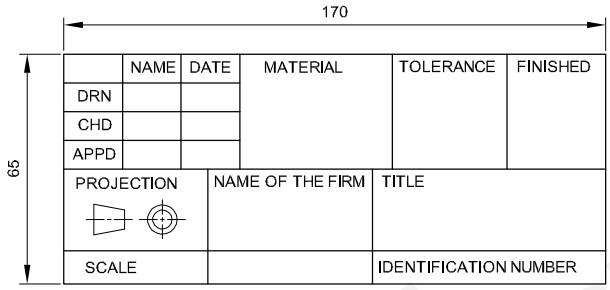

Fig 3

Title Block - 3

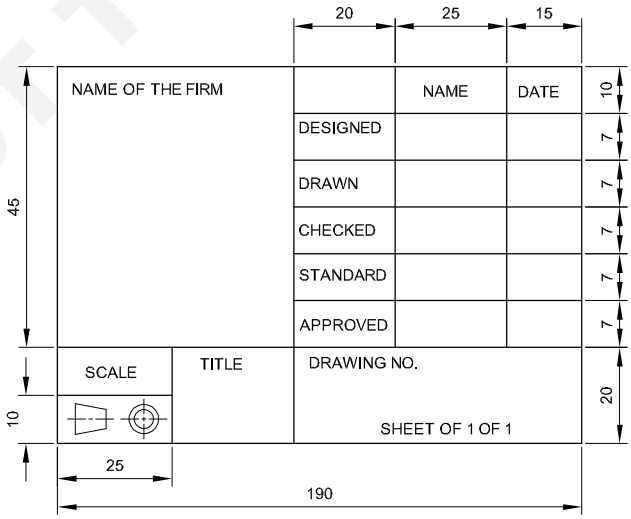

Fig 4

© NIMI NOT TO BE REPUBLISHED

Title Block - Position and content - 1

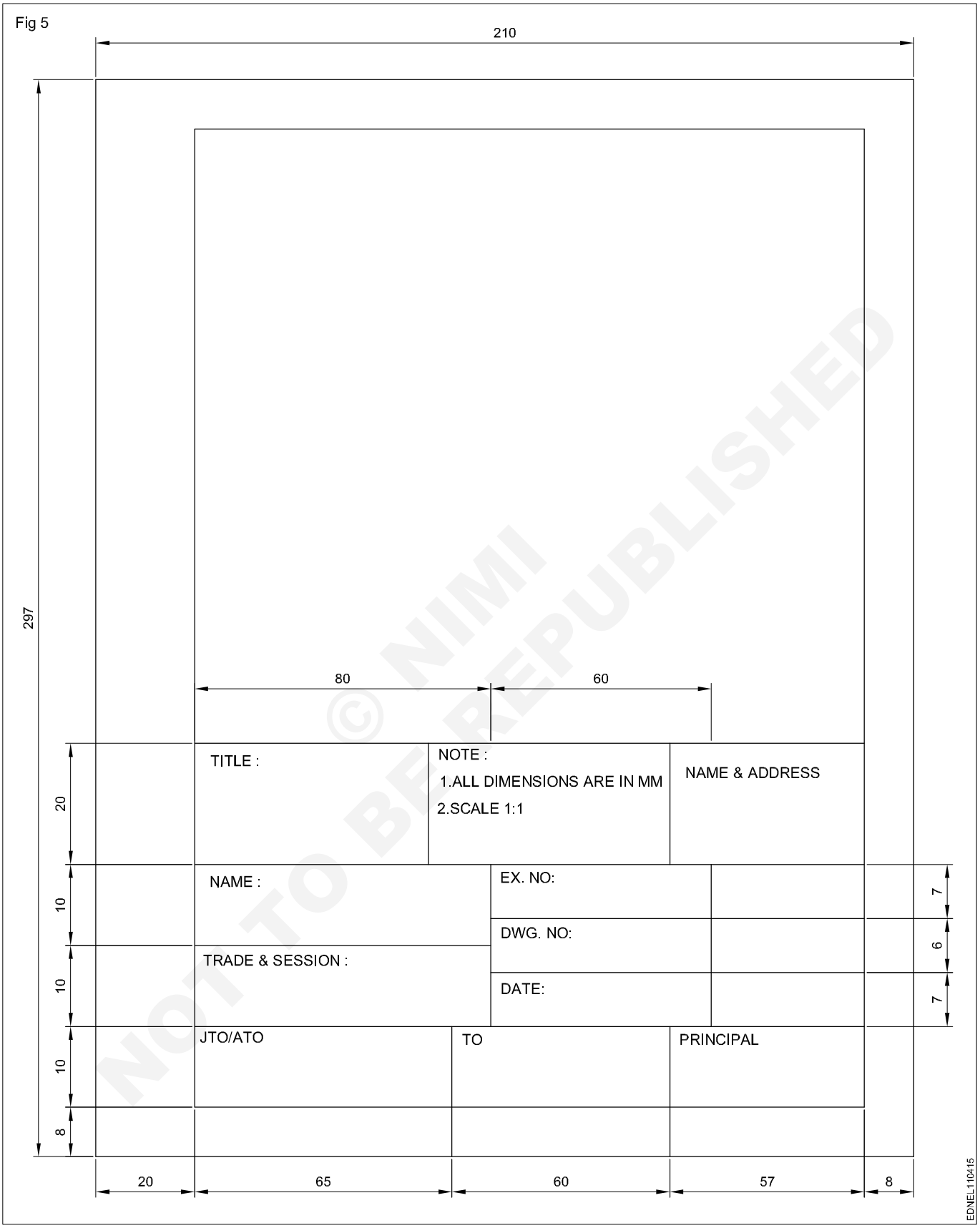

Fig 5

© NIMI NOT TO BE REPUBLISHED

Title Block - Position and content - 2

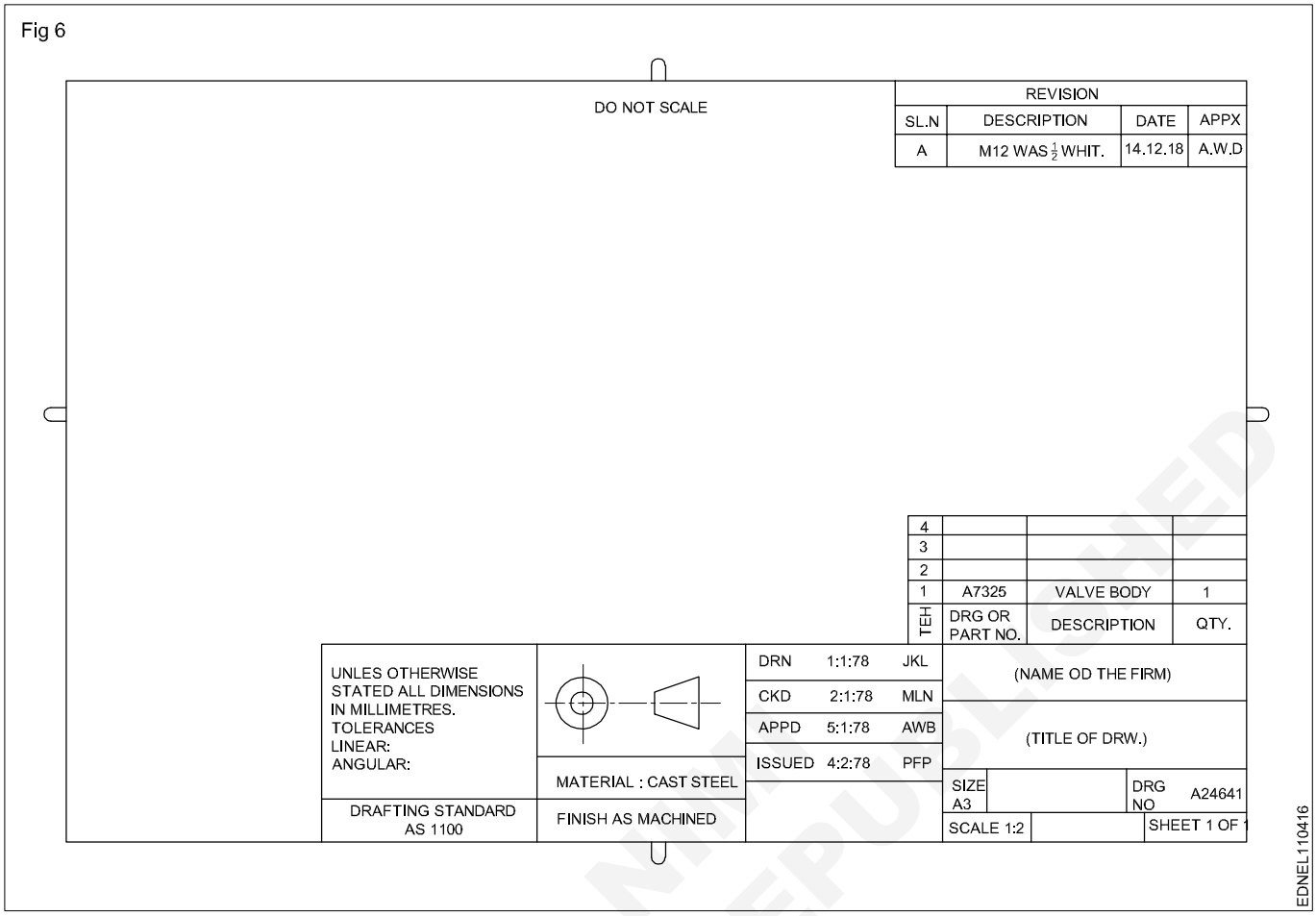

Fig 6

Item Reference on Drawing Sheet

05	TIGHTENING PIN	01	MILD STEEL	
04	WORK PIECE	01	ANY MATL.	
03	SCREW ROD	01	STD.	
02	“U” CLAMP	01	CAST IRON	
01	“V” BLOCK	01	CAST IRON	
PART NO	DESCRIPTION OF ITEM	QTY/ASSY	MATERIAL	REMARKS
BILL OF MATERIALS				

The drawing sheet on which the drawings to be prepared should be prepared first by following the procedure given below:

1 Take A4/A3 drawing sheet.

2 Mark the borders and draw the title block as mentioned.

3 Follow the same procedure for A3 drawing sheet where the title block is to be drawn right side bottom corner and the border dimensions remain same.

4 Title block to be drawn whenever the title of the drawing changes. Eg. for the geometrical construction chapter the title block may be drawn in the first sheet only where as on the remaining sheets borders to be drawn before they are used for preparing drawings.

© NIMI NOT TO BE REPUBLISHED

Drawing instruments

The following are the commonly used equipment in a drawing office.

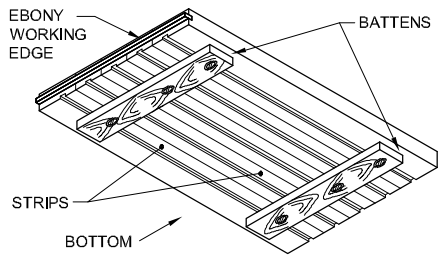

Fig 1

Drawing board (Fig 1): Drawing board is one of the main item of equipment for Draughtsman. It is used for supporting the drawing paper/tracing paper for making drawings. It is made of well-seasoned wood strips of about 25 mm thick or masonite, free from knots and warping. It should be softer enough to allow insertion and removal of drawing pins. Two battens are fastened to the board by screws, in slotted joints. They prevent warping and at the same time permit expansion and contraction of the strips due to the change of moisture in the atmosphere.

DRAWING BOARD

One of the shorter edges of the drawing board is provided with an "ebony edge" (hardwood) fitted perfectly straight.

Standard drawing boards are designated as follows as per IS:1444-1989.

Sl. No.	Designation	Size (mm)
1	D0	1500 x 1000 x 25
2	D1	1000 x 700 x 25
3	D2	700 x 500 x 15
4	D3	500 x 350 x 15

The working edge (ebony) must be straight.

Now-a-days drawing boards are available with laminated surfaces. The flatness can be checked by placing a straight edge on its surface. If no light passes between them, the surface is perfectly flat.

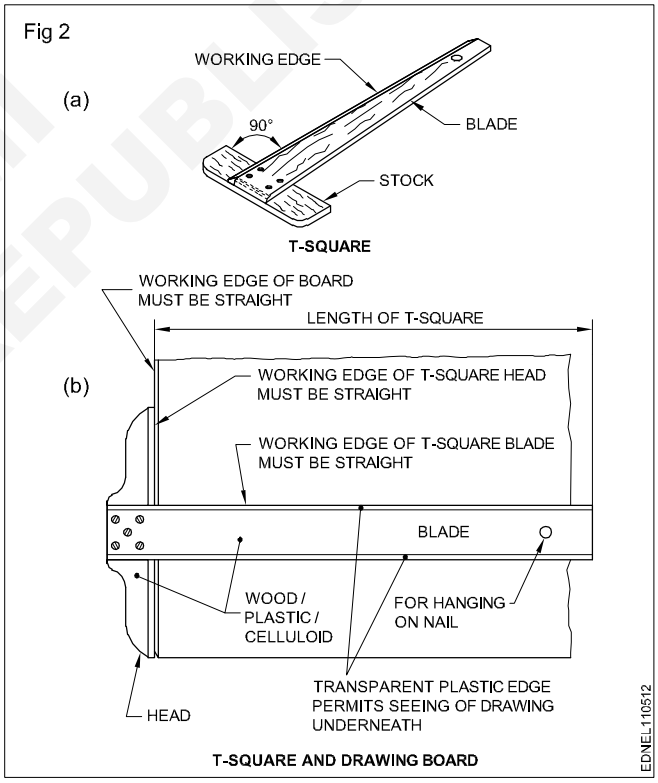

Fig 2

'T' Square: It is of 'T' shape, made of well-seasoned wood. It has two parts., head/stock and blade. One of the edges of the blade is the working edge. The blade is screwed to this head such that the working edge is at a right angle to the head. (Fig 2a)

The standard 'T' square is designated as follows with dimensions shown in mm; as per IS:1360-1989.

Sl. No.	Designation	Blade length
1	T0	1500
2	T1	1000
3	T2	700
4	T3	500

The 'T' square is used with its head against the ebony edge of the drawing board to draw horizontal lines, and parallel lines and to guide/hold the set squares, stencils etc.

Fig 2b shows how the 'T' square is used.

'T' square should never be used as a hammer or as a guide for trimming papers.

T-SQUARE AND DRAWING BOARD

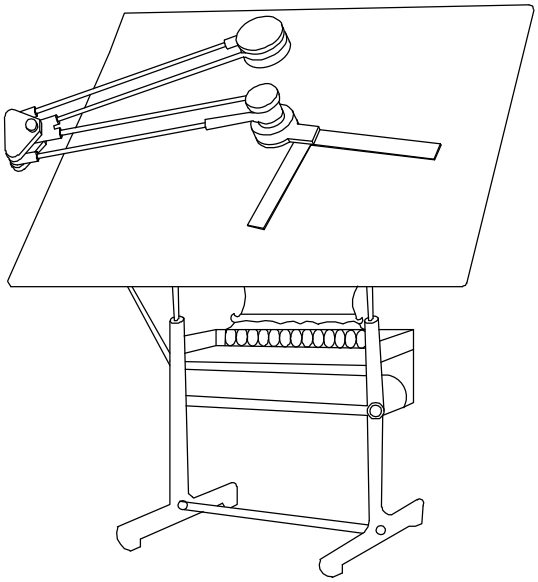

Fig 3

Drafting in the machine (Fig 3): It serves the functions of a Tee square, set square, protractor and scale. They come in different sizes and have a pattern called the 'Pantograph' type. It is fitted on the top left side, edge of the drafting board, mounted on an adjustable frame or table. It requires a large area of working place. The angle of the drafting board can be adjusted by the pedal operating system. There are two counterweights to balance the angular position of the board and the drafting head. It is more suitable for the production drawing office.

© NIMI NOT TO BE REPUBLISHED

DRAFTING MACHINE

EDNEL110513

On the other end, a protractor head H with swivelling and locking arrangement is fitted with two scales at right angles.

The protractor head has a spring-loaded clutch relieving handle, which rotates and locks at 15° intervals automatically. For setting any angle other than multiples of 15°, the clutch spring is released and by rotating the centre knob, the zero line is set to the required angle and the friction clutch knob is tightened. It is capable of rotating 180°, thereby any angle can be set.

The scales are bevelled on both sides, graduates to 1:1 & 1:2. They can be reversed with the help of dovetail slide fitting.

There is a fine adjusting mechanism on the drafting head to set the scale parallel to the edge of the board. The scales also can be adjusted if there is an error in measuring 90° between them.

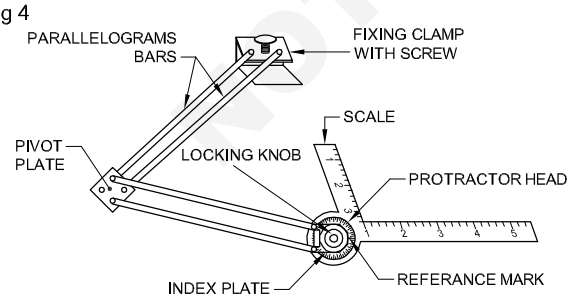

Fig 4

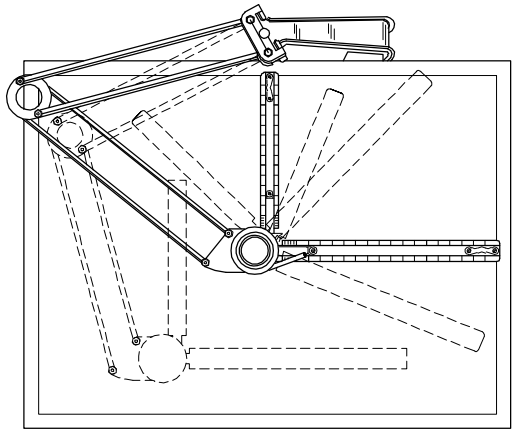

Fig 5

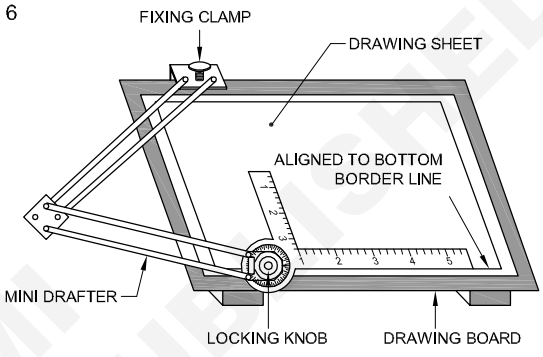

Fig 6

The mini drafter is an important device used for making drawing quickly & accurately. This instrument has the combination of T-square, set square, protractor and scales, it helps to draw the drawings at a faster rate. (Fig 4,5 & 6)

MINI DRAFTER PARTS

EDNEL110514

MINI DRAFTER ADJUSTMENT

EDNEL110515

FIXING MINI DRAFTER

EDNEL110516

Erasing shield: When, on a drawing, if a part of a line or some lines among many other lines needs to be erased or modified, in a normal way erasing will damage the other nearby lines. In such a situation an erasing shield is effectively useful. It is a thin metallic sheet having small openings of different sizes and shapes. A suitable opening is aligned to the line to be erased and the line is removed by the eraser. (Fig 7)

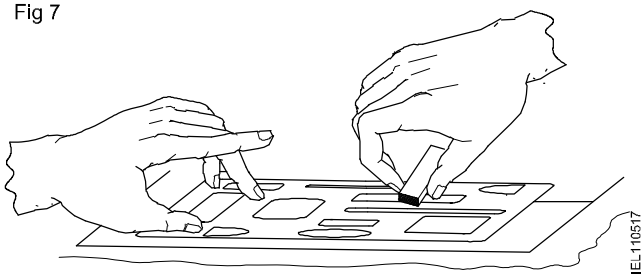

Fig 7

USE OF ERASER SHIELD

EDNEL110517

Set square (IS:1361-1988): Transparent celluloid /Plastic set squares are preferred and are commonly used rather than ebonite ones. They are two in number, each having one corner with 90°. The set square with 60° & 30° of 250 mm long and 45° of 200mm long is convenient for use. (Fig 8)

© NIMI NOT TO BE REPUBLISHED

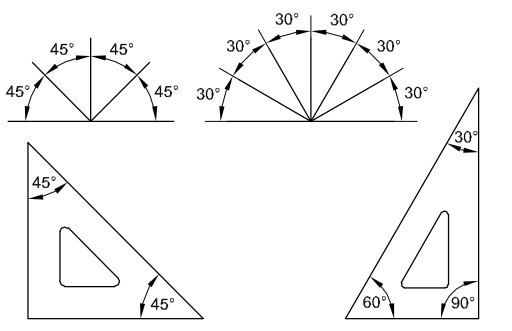

Fig 8

Scales: Scales are used to transfer and or measure the dimensions. They are made of wood, steel, ivory, celluloid or plastic, stainless steel scales are more durable. different types of scales used are shown in Fig 9. They are either flat, bevel-edged or triangular cross-sections. Scales of 15cm long, 2cm wide or 30cm long 3.5cm wide are in general use.

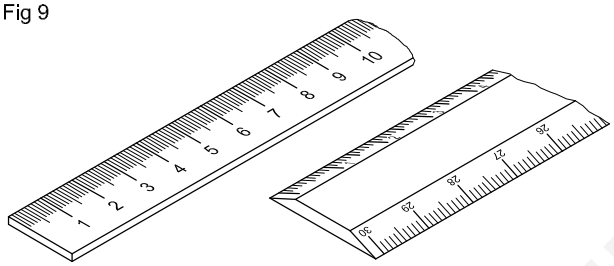

Fig 9

Protractor: A protractor is an instrument for measuring angles. It is semi-circular or circular and is made of a flat celluloid sheet.

The angles can be set or measured from both sides, aligning the reference line and point '0' with the corner point of the angle.

Figure 10 shows how to read or set the angle. A protractor can also be used to divide a circle or draw sectors.

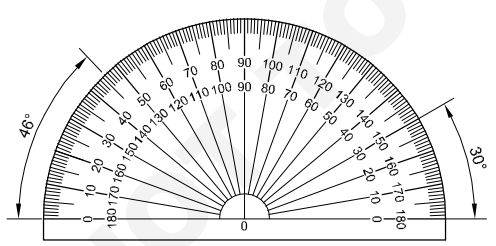

Fig 10

French curves (Fig 11)

These are made in many different shapes, normally come in sets of 6, 12, 16 etc. French curves are best suited to draw smooth curves/ arcs (which cannot be drawn by a compass) with ease. To draw a smooth curve using a french curve first set it by trial against a part of the line to be drawn, then shift it to the next portions.

Fig 12 shows how to use the french curve and draw smooth curves. They are made of transparent celluloid (no bevel edge).

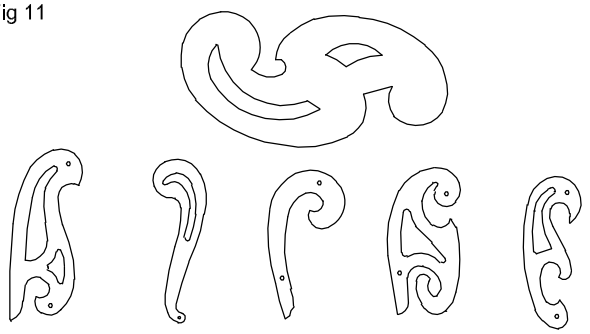

Fig 11

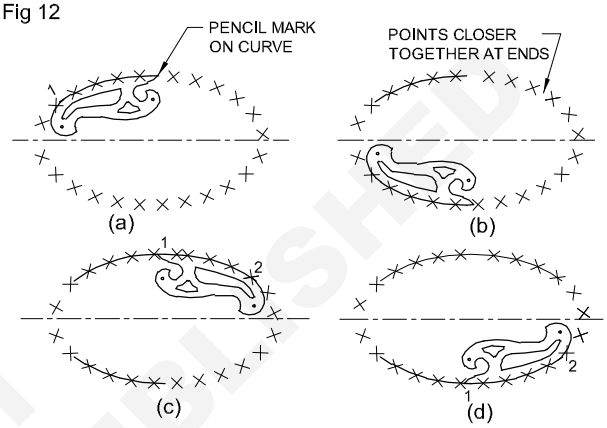

Fig 12

An instrument box contains the following: (Fig 13a to h)

- Large compass (with attachment facility) (a)
- Large divider (b)
- Bow compasses(pencil/ink), bow divider (c)
- Lengthening bar (d)
- Pen point for attachment (e)
- Screwdriver (f)
- Lead case (g)
- Liner (h)

Large compass (Fig 14): It has a knee joint in one leg that permits the insertion of a pen or pencil point or attaching a lengthening bar with a pen or pencil point attached to it. It is used for drawing large circles/arcs and also for taking large measurements.

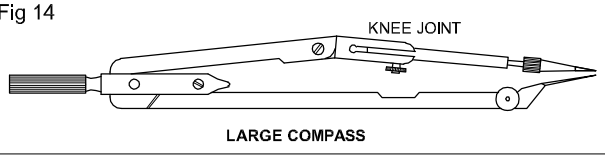

Fig 14

As a rule, while drawing concentric circles, small circles should be drawn first before the centre hole gets worn.

Large divider: It is used to transfer dimensions and divide lines into several equal parts. Divider with adjustable joints is preferable rather than plain legs. (Fig 15)

© NIMI NOT TO BE REPUBLISHED

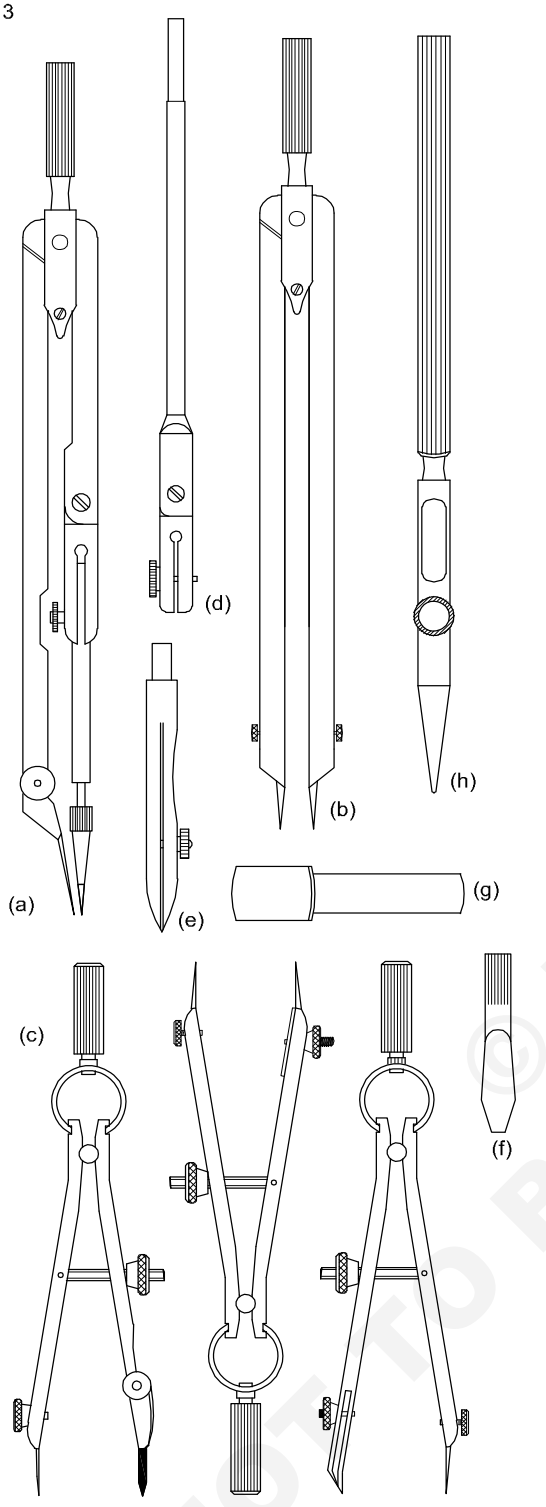

Fig 13

DRAWING INSTRUMENTS

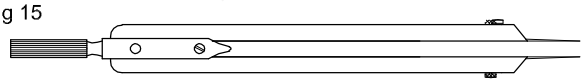

Fig 15

DIVIDER

Bow instruments: Bow pencil and bow pen compass are used for drawing circles of approximately 25 mm radius. A bow divider is used for marking or dividing smaller spaces. There are two types (i) Integral legs with spring action (ii) two legs are held with a curved spring on top with a handle on it.

Fig 16 shows different types of bow instruments. Adjustments should be made with the thumb and middle finger.

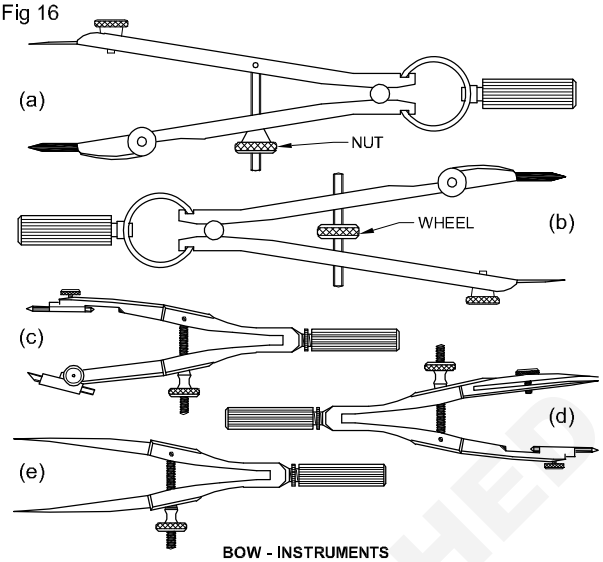

Fig 16

BOW - INSTRUMENTS

Drop spring bow pencil and pen (Fig 17)**:** Drop spring bow pencil and pen are designed for drawing multiple identical small circles. Example: rivet holes, drilled/ reamed holes. The central pin is made to move freely up and down through the tube attached to the pen or pencil unit.

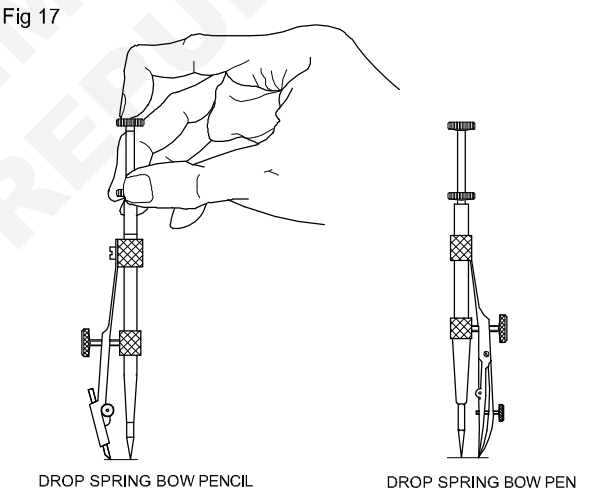

Fig 17

DROP SPRING BOW INSTRUMENT

Inking pen or liner or ruling pen (Fig 18): It is used to ink the straight lines drawn with the instruments but never for freehand lines or lettering.

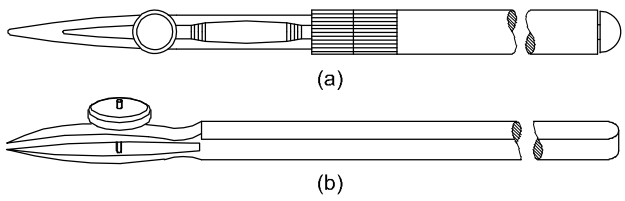

Fig 18

RULING PENS

© NIMI NOT TO BE REPUBLISHED

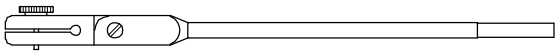

Fig 19

Lengthening bar (Fig 19): To draw larger circles, it is fitted to the compass. The pencil point or pen point is inserted into its end.

LENGTHENING BAR

EDNEL11051J

Replaceable spare pencils, pens and needle points for the compass are available in the instrument box.

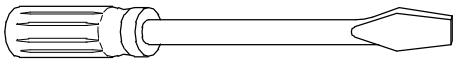

Fig 20

Screwdriver (Fig 20): Used for adjusting the screws of the instruments.

SCREW DRIVER

EDNEL11051K

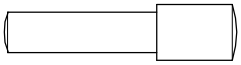

Fig 21

Lead case (Fig 21): Lead case is the box for holding the pencil leads.

LEAD CASE

EDNEL11051L

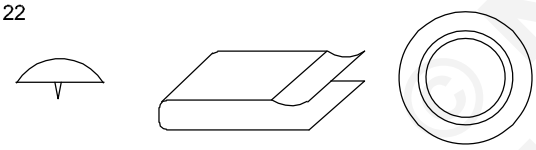

Fig 22

Pin, Clip, Cello tape: Drawing sheet should be fastened onto the drawing board firmly temporarily so that it does not shake during preparing the drawing. For this purpose, the pins, clips and cello tapes are used (Fig 22)

PIN,CLIP AND TAPE

EDNEL11051M

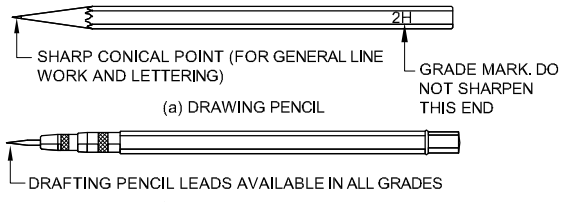

Fig 23

Pencils, Grade and Selection (Fig 23)

DRAWING PENCILS

EDNEL11051N

Grades of pencils: Pencils are graded according to the hardness or softness of the lead.

The hardest pencil is 9H grade and the softest pencil is 7B grade. The selection of the grade of pencils depends on the type of line work required and the paper on which it is used.

Softer lead pencils are used to produce thicker and darker line work, but they wear out quickly. Medium grades of H and 2H are used for general line work as well as for lettering.

Selection of pencils: Pencil grades vary from one brand to another brand. Select the grades of the pencil depending upon the type of line work. For construction lines, you can choose 2H or 3H, for lettering and object lines grade H pencils. In general H, HB and 2H are used.

H - medium-hard

HB - medium-soft

2H - hard

Now-a-days automatic (Mechanical) pencils or clutch pencils are available in different sizes (lead dia. 0.3, 0.5, 0.7 or 0.9). Leads can be replaced as per the required grade of hardness. They produce lines of uniform width without sharpening.

© NIMI NOT TO BE REPUBLISHED

Free hand drawing of - Geometrical figures and blocks with dimension

Drawings are made up of different types of lines. Just a language with alphabet and grammar.

Lines of different thicknesses and features are used for specific use.

Technical drawings are drawn with different types of lines. By proper choice and application of lines, product features can be correctly defined in a drawing. Different types of lines recommended for specific applications are given in Table 1.

Table 1

Types of lines and their application

Lines	Description	General applications See figure and other relevant figure
A 0.5	Continuous thick	A1 Visible outlines A2 Visible edges
B 0.2	Continuous thin (straight)	B1 Imaginary lines of intersection B2 Dimension lines B3 projection lines or extension line B4 Leader lines B5 Hatching B6 Outlines of revolved sections in place B7 Short centre lines B8 Thread line B9 Diagonal line
C 0.2	Continuous thin free hand	C1 Limits of partial or interrupted views & sections, if the limit is not a chain thin
D 0.2	Continuous thin (Straight) with zig-zags	D1 Line (See figures)
E 0.3	Dashed thick	E1 Hidden outlines E2 Hidden edges
F 0.2	Dashed thin	F1 Hidden outlines F2 Hidden edges
G 0.2	Chain thin	G1 Centre lines G2 Lines of symmetry G3 Trajectories
H 0.3	Chain thin, thick at ends & changes of direction	H1 Cutting planes
J 0.5	Chain thick	J1 Indication of lines or surfaces to which a special requirement applies
K 0.2	Chain thin double-dashed	K1 Outlines of adjacent parts K2 Alternative and extreme positions of movable parts K3 Centroidal lines K4 Initial outlines prior to forming K5 Parts situated in front of the cutting plane

1 This type of line is suited for production of drawings by machines.
2 Although two alternatives are available, it is recommended that on any one drawing, only one type of line be used.

In the above range, for craftsmen, 0.5 is preferred. This table shows the 0.5 line range and other lines under this range.

The numbers on the right side of the lines refer to the line thickness in mm.

© NIMI NOT TO BE REPUBLISHED

Geometrical figures and blocks with dimension

Freehand sketching: Apart from making drawing using instruments, often craftsmen will be required to make drawings with their free hand.

Freehand sketching is the easiest method to express the shape of a piece part or a component by an engineer or craftsman.

Freehand sketches are not usually made to scale. However, they should be as nearly to the proportions as possible.

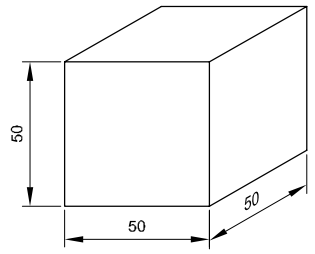

Fig 1

Cube (Fig 1)

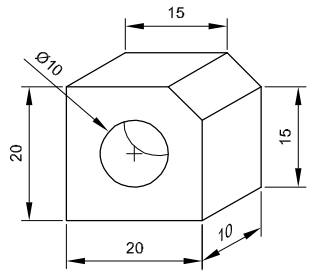

Fig 2

Square block (Fig 2)

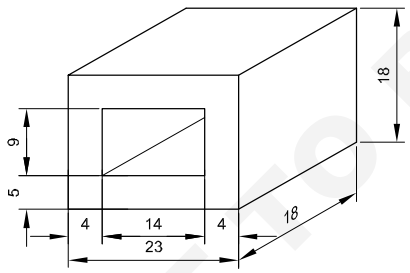

Fig 3

Rectangular block (Fig 3)

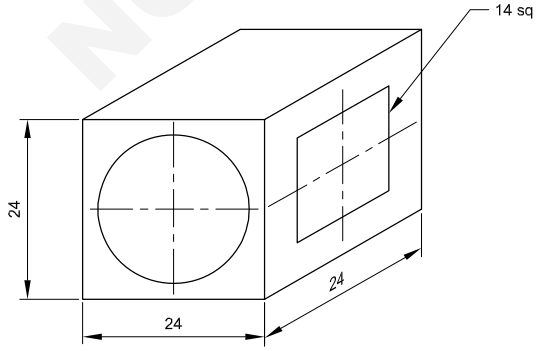

Fig 4

Cube block (Fig 4)

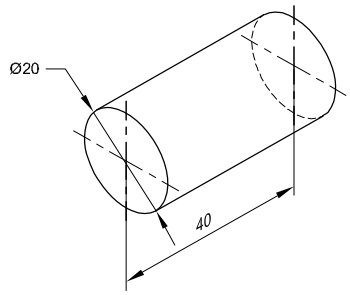

Fig 5

Cylinder (Fig 5)

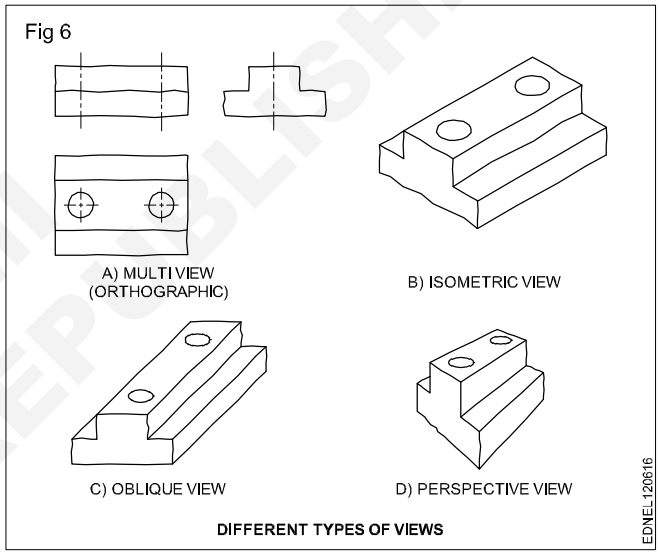

Fig 6

Materials for free hand sketching: A4 size sheet (preferably a pad instead of loose papers) pencils of soft grade. Example H, HB, and a good quality eraser are the only materials required. For drawing different darkness, the pencil points should be sharpened to a conical shape. Fig 6 shows some free hand sketches of different types of views.

Procedure

Freehand drawing of solid figures, cubes, cuboids, cone, prism, pyramid, frustum of a cone with dimensions

Cube (Fig 1)

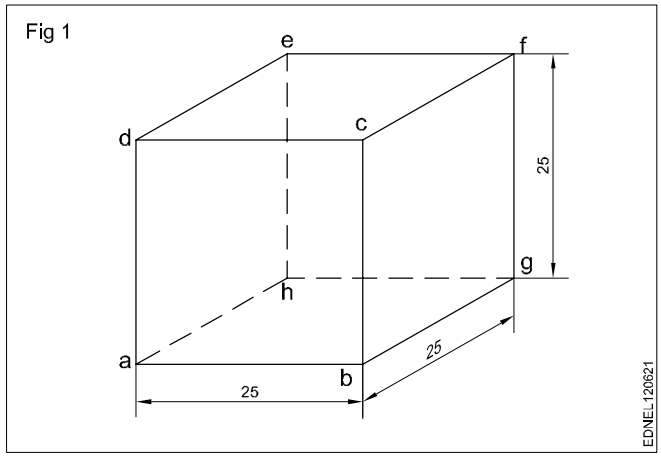

Fig 1

© NIMI NOT TO BE REPUBLISHED

- Draw squares of a, b, c and d.
- Draw 30° from points b, c and d for the length of 25mm.
- Mark point g from b, f from c and e from d as shown in the figure.
- Joint all points.

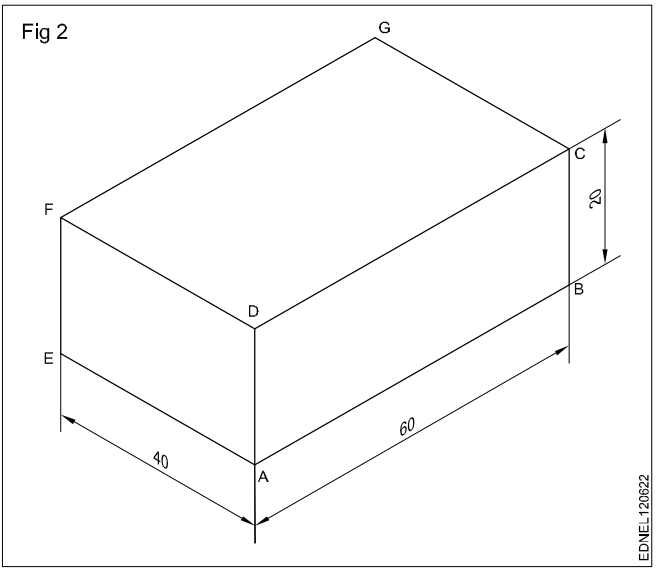

Fig 2

Cuboid (Fig 2)

Draw the isometric drawing of a cuboid of base 60 mm x 40 mm and the height of 20 mm. (Fig 2)

Draw the three isometric axes through the point 'A'.

- Mark AB = 60mm, AE = 40mm and AD= 20mm representing the three sides of cuboid.
- Draw two vertical lines EF and BC parallel to AD from points E and B respectively.
- Similarly, draw two more lines parallel to AB and AE to mark G's interesting point from F and C.
- Draw lines parallel to DC and FG Draw lines parallel to DF and GC.
- Join all the points.

Cylinder (Fig 3)

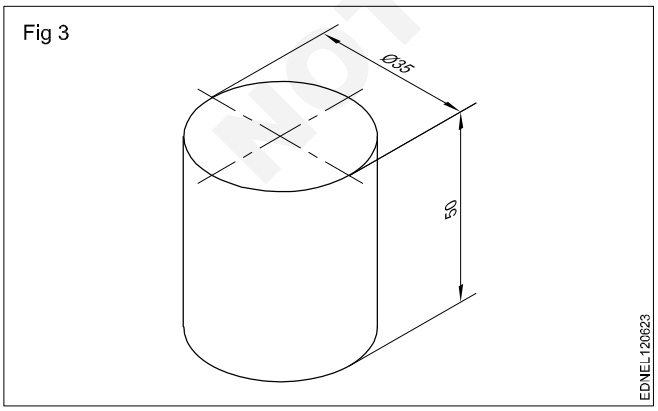

Fig 3

Rectangular prism (Fig 4)

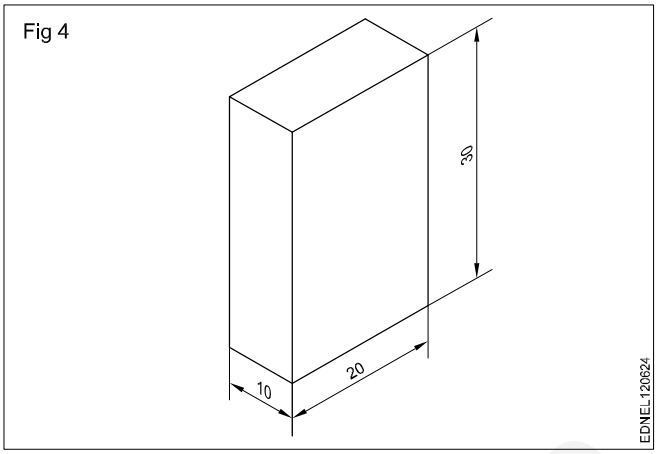

Fig 4

Square Prism (Fig 5)

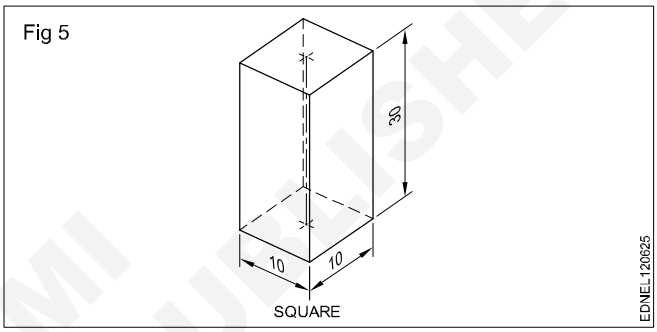

Fig 5

Triangular Prism (Fig 6)

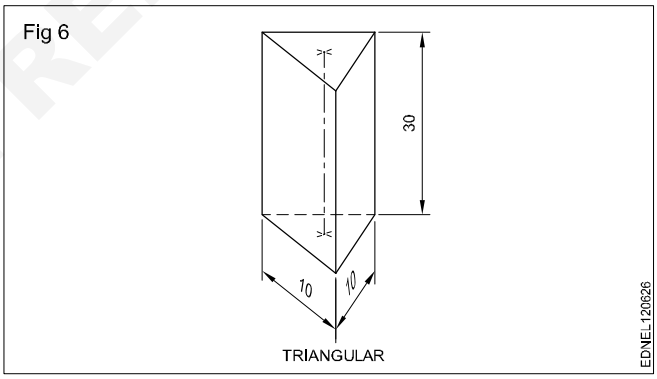

Fig 6

Pentagonal prism (Fig 7)

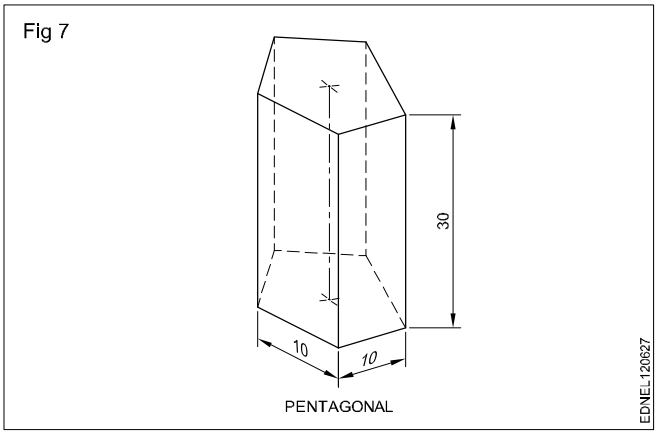

Fig 7

© NIMI NOT TO BE REPUBLISHED

Hexagonal prism (Fig 8)

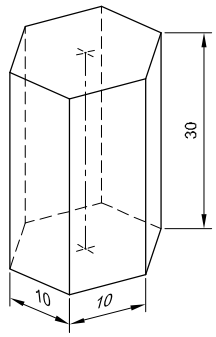

Fig 8

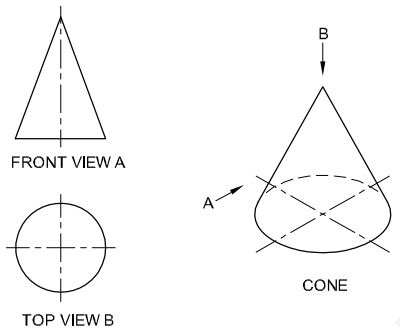

Fig 9

Cone: When a right-angled triangle revolves about one of its sides forming the right angle, a cone is generated. Cone forming has a circular face and a slant curved surface. (Fig 9)

Pyramids: Pyramids are polyhedron solids having a base surface whose shape may be triangular, square or polygon and as many slant triangular faces as there are sides in the base. All the slant triangular faces join at a common point called APEX.

Similar to prisms, pyramids also are known by the shape of their base viz triangular, square, rectangular, pentagonal, hexagonal etc. The imaginary line joining the centre of the base to the apex is called the AXIS.

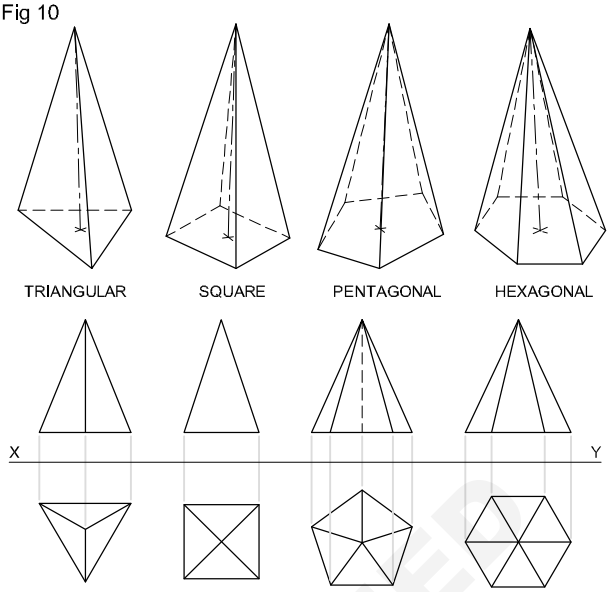

Fig 10

Fig 10 shows some pyramids and their views.

When a semi-circle revolves about its diameter a sphere is generated. A sphere has no flat surface. (Fig 11D)

Frustums: Pyramid/cone is cut parallel to the base and the top portion is removed. The remaining bottom portion is called the frustum of a pyramid/cone.

If the cutting plane is at an angle to the axis/base, the pyramids or cones are called "Truncated pyramids or cones".

Fig 11

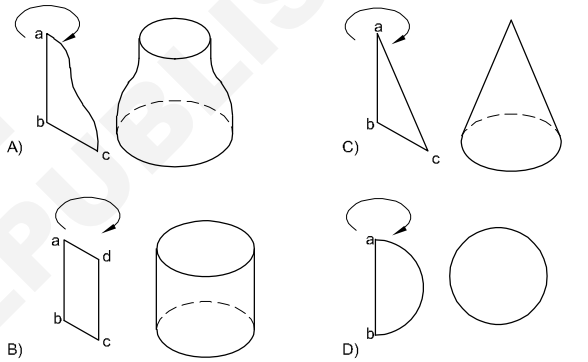

Fig 12 shows frustums and truncated pyramids.

All items we use are solids. Their shapes may confirm individual geometrical solids like prisms, cones or other combinations.

Fig 12

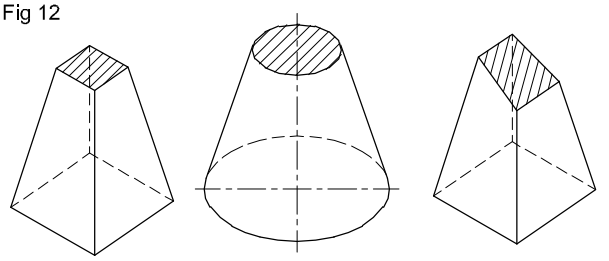

© NIMI NOT TO BE REPUBLISHED

Free hand drawing of - Transferring measurement from the given object to the free hand sketches

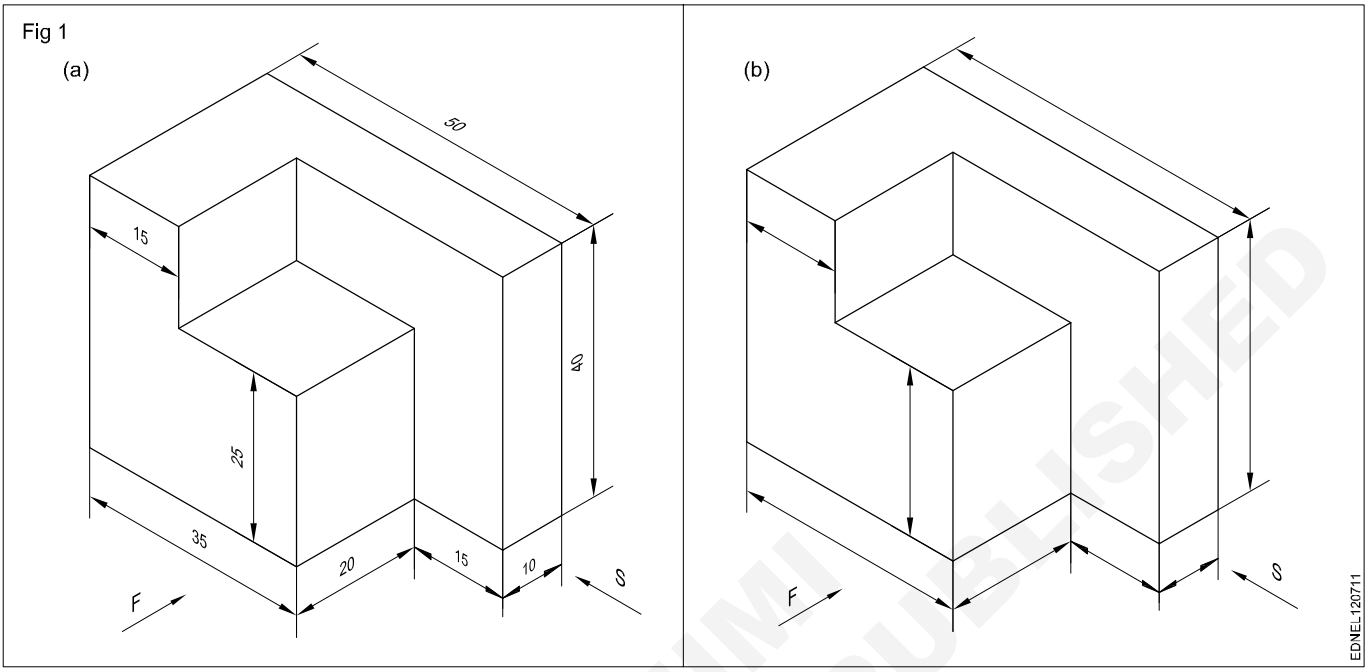

Fig 1

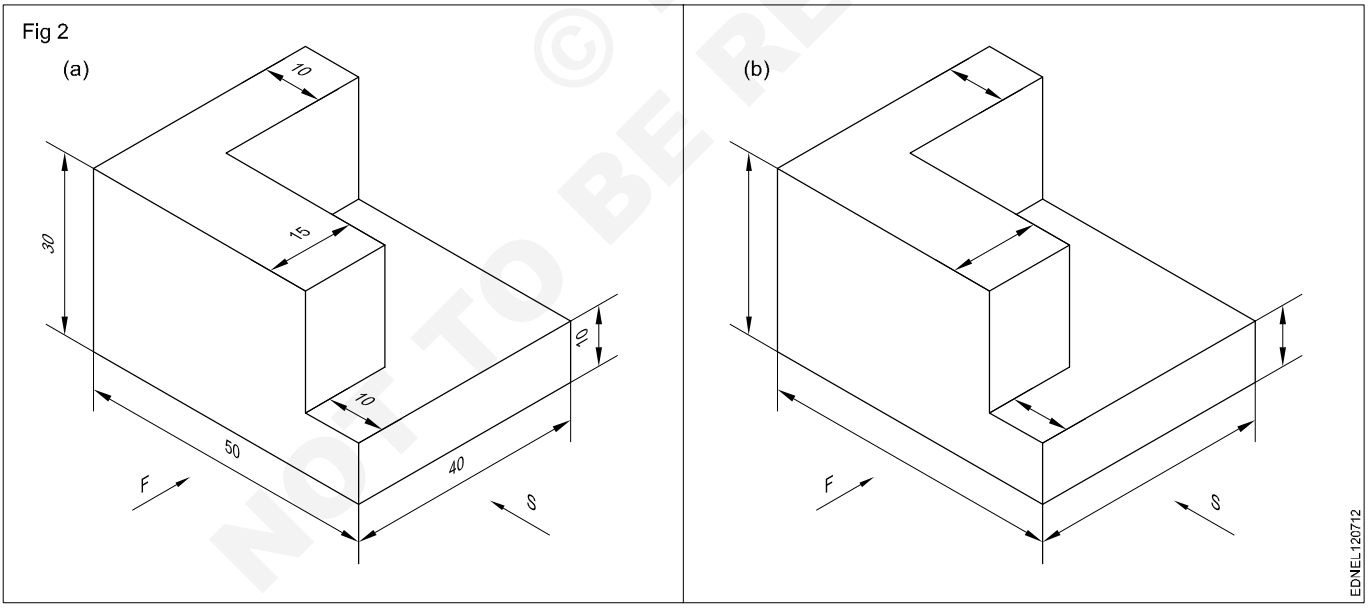

Fig 2

© NIMI NOT TO BE REPUBLISHED

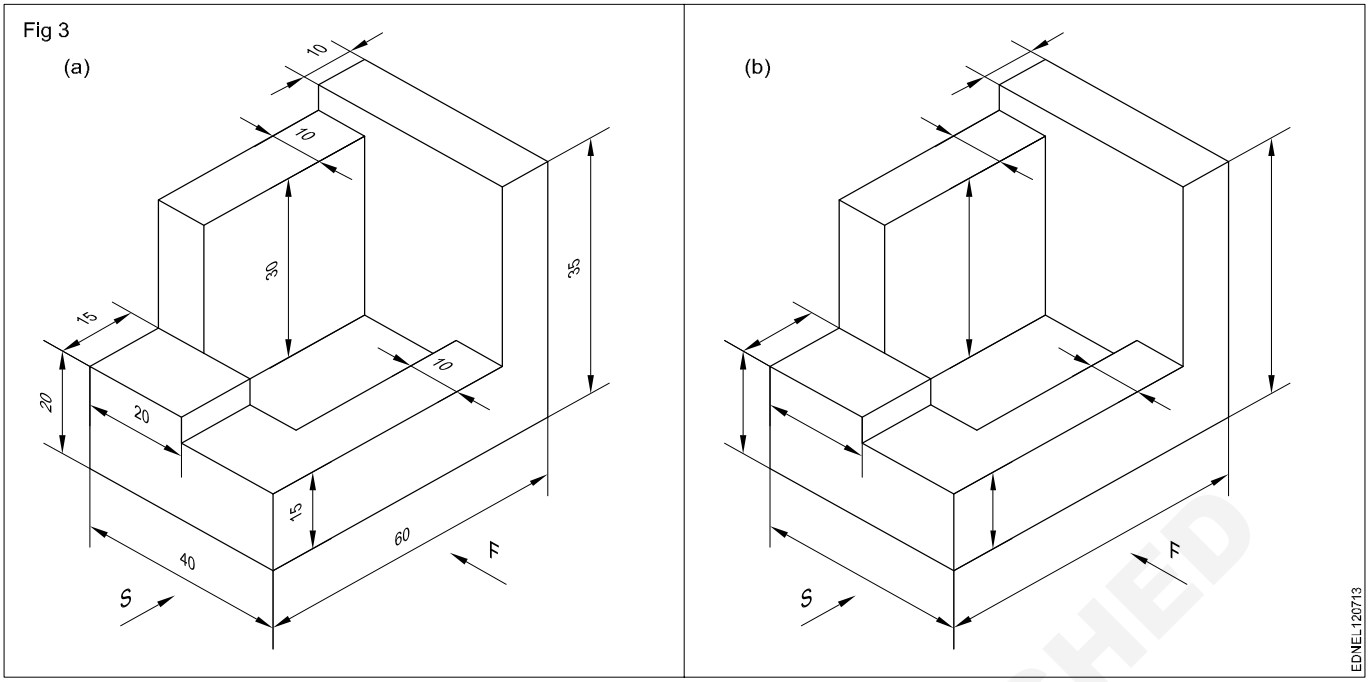

Fig 3

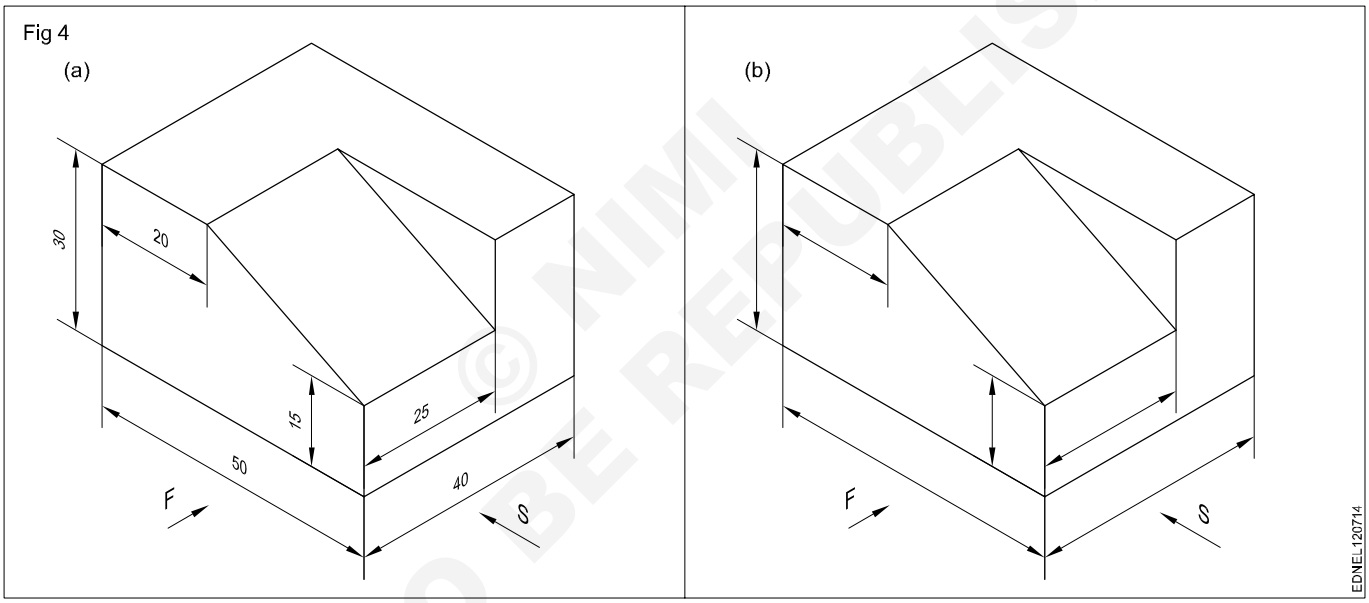

Fig 4

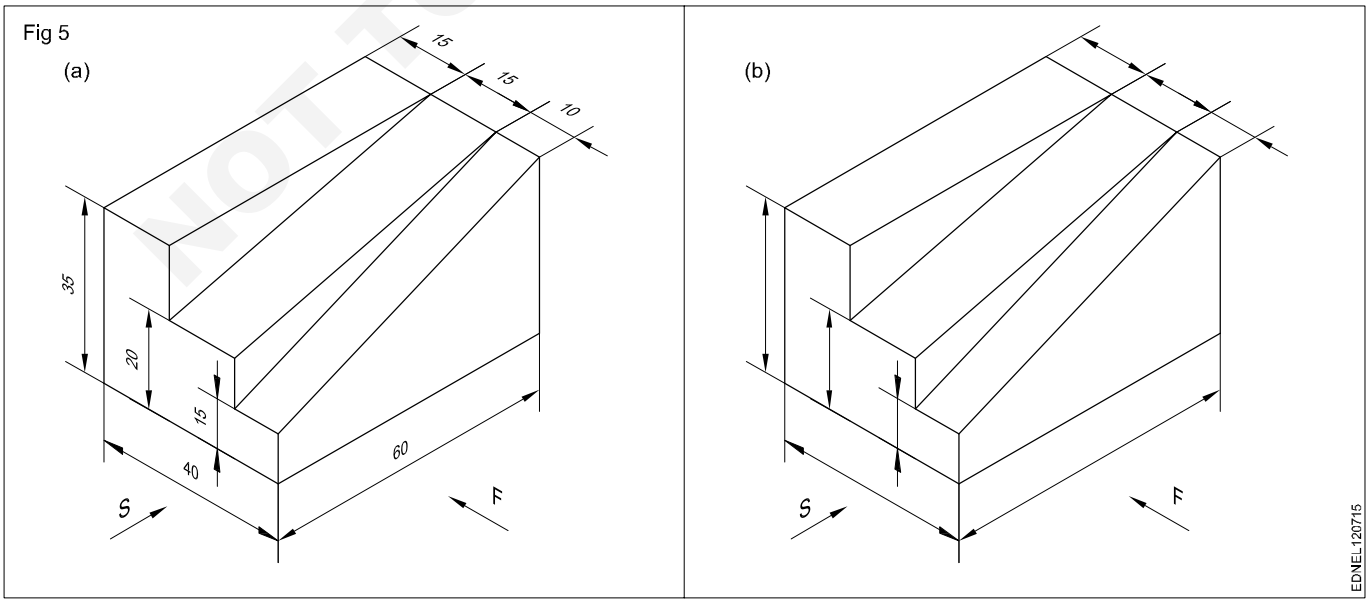

Fig 5

© NIMI NOT TO BE REPUBLISHED

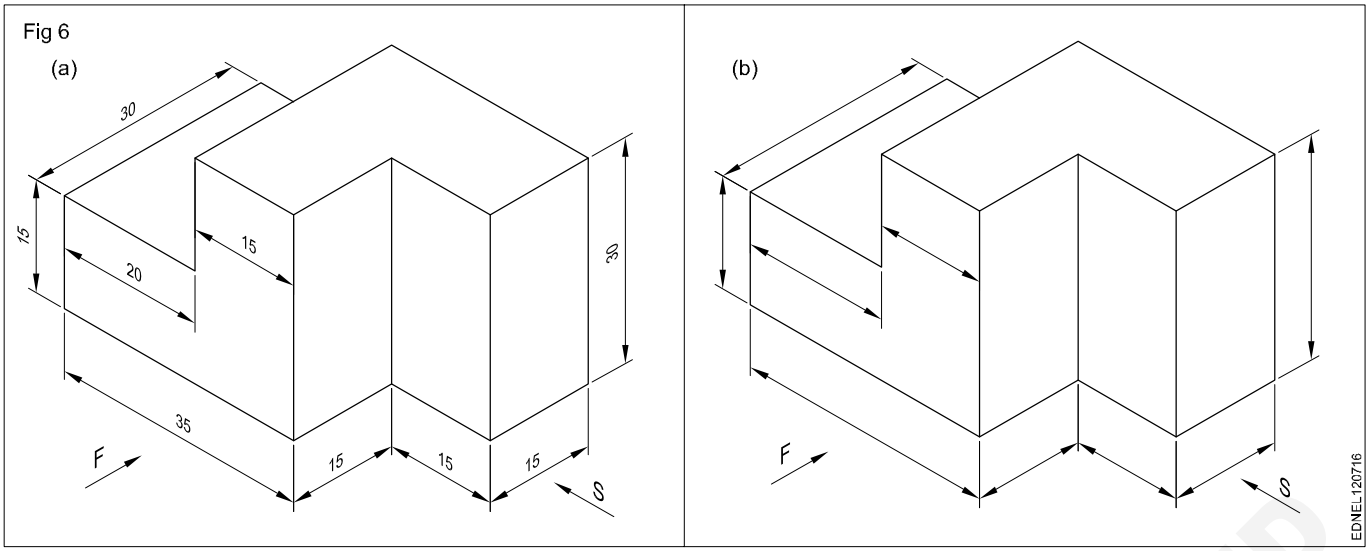

Fig 6

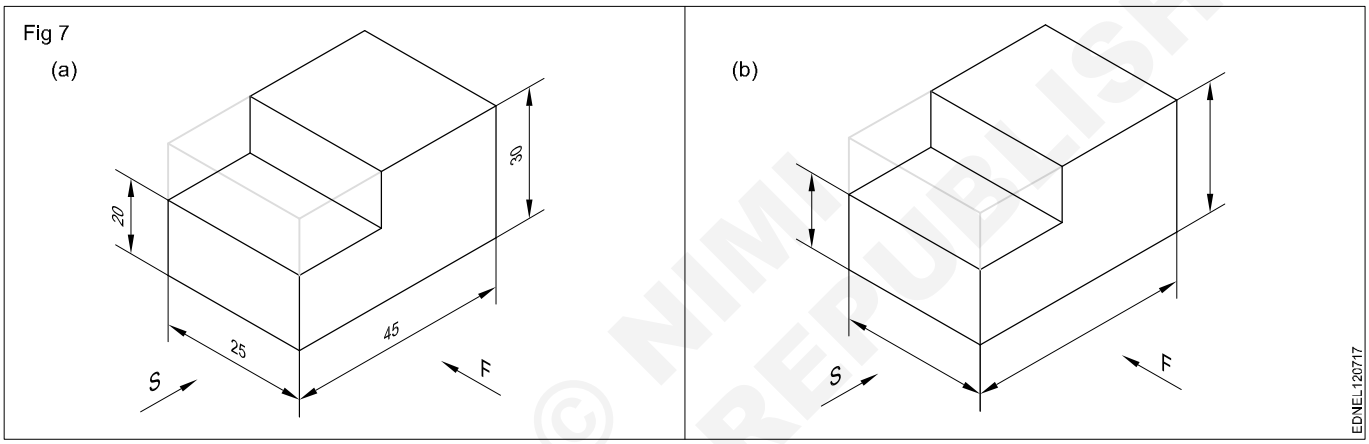

Fig 7

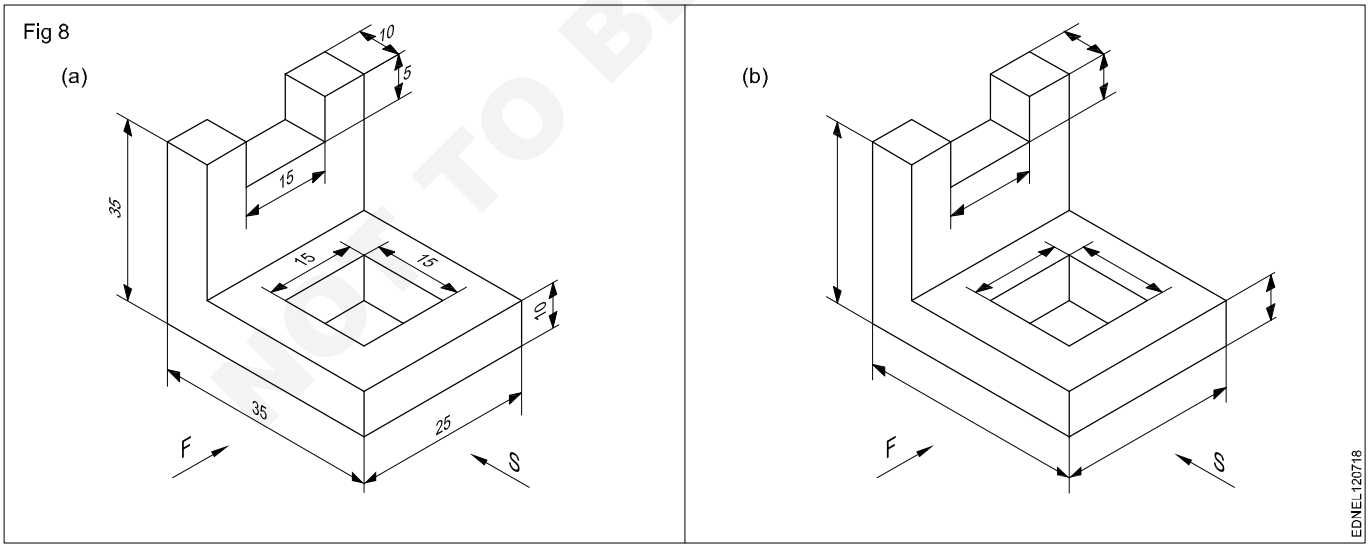

Fig 8

© NIMI NOT TO BE REPUBLISHED

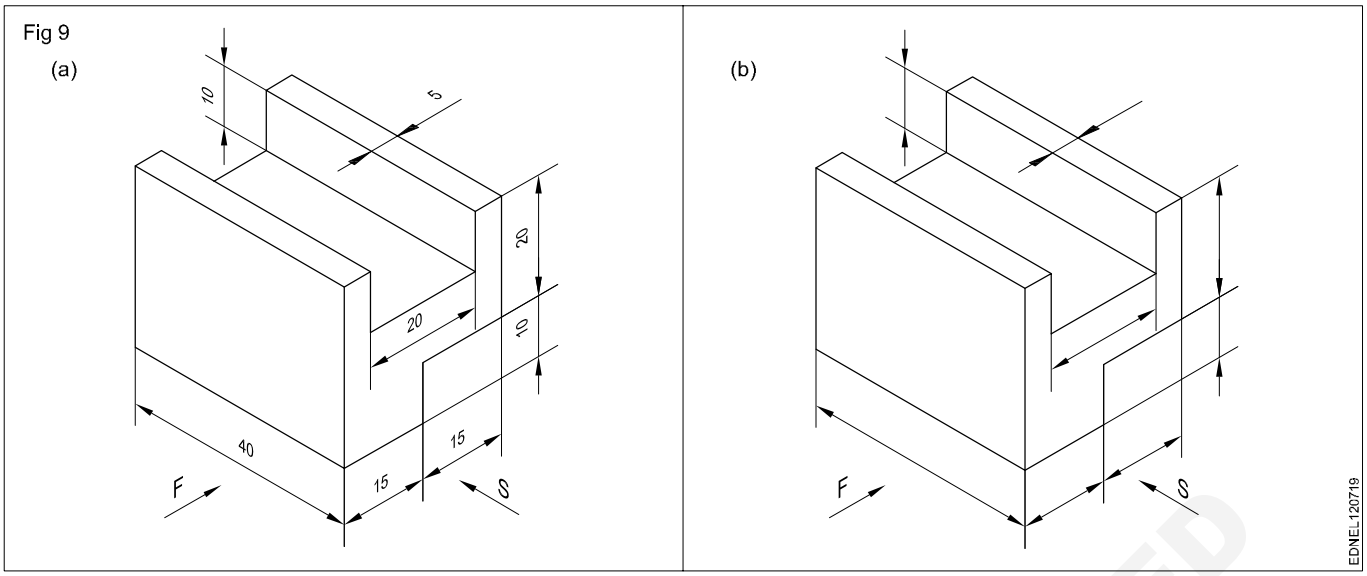

Fig 9

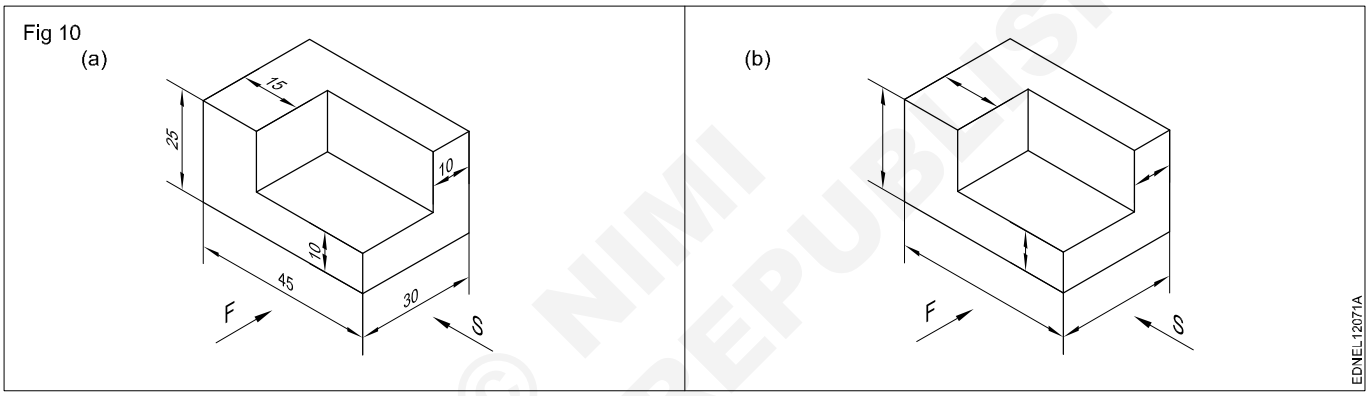

Fig 10

© NIMI
NOT TO BE REPUBLISHED

Free hand drawing of hand tools

Hand Tools

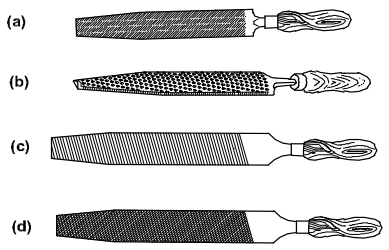

Fig 1

Files (Fig 1)

a Curved cut file b Rasp cut file

c Single cut file d Double cut file

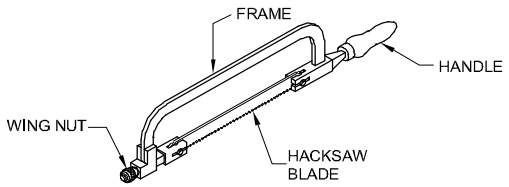

Fig 2

Hacksaw (Fig 2)

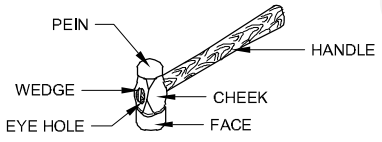

Fig 3

Ball pein hammer (Fig 3)

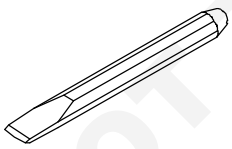

Fig 4

Chisel (Fig 4)

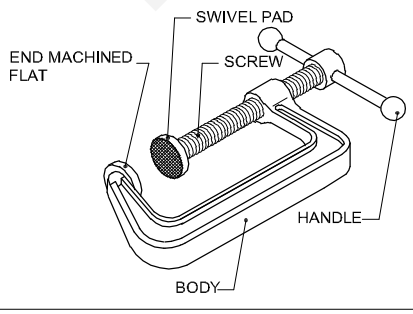

Fig 5

'C' clamp (Fig 5)

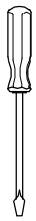

Fig 6

Screw driver (Fig 6)

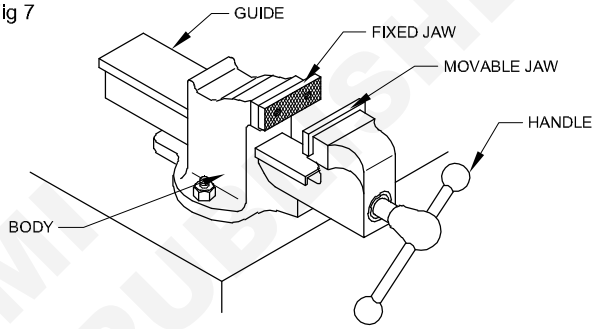

Fig 7

Bench vice (Fig 7)

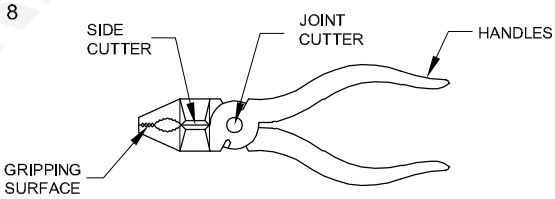

Fig 8

Cutting plier (Fig 8)

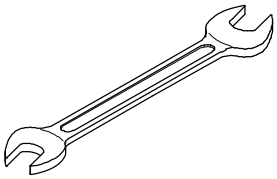

Fig 9

Open end spanner (Fig 9)

Measuring Tools

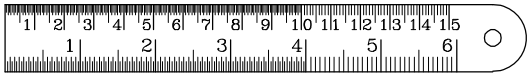

Fig 10

Steel rule (Fig 10)

© NIMI NOT TO BE REPUBLISHED

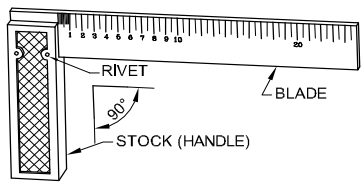

Fig 11

Try square (Fig 11)

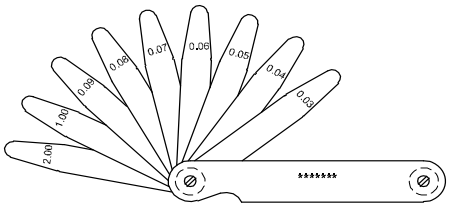

Fig 12

Feeler gauge (Fig 12)

Hand Tools

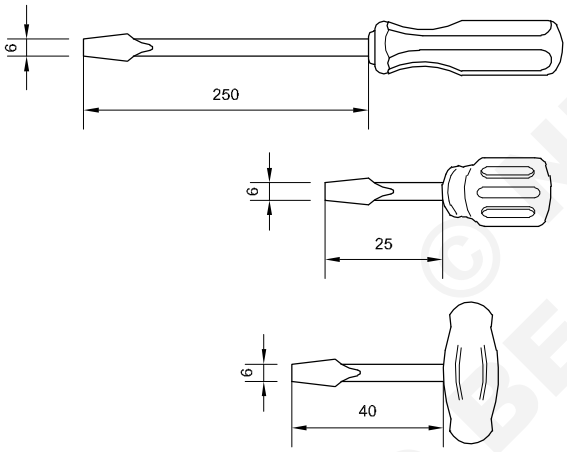

Fig 13

Screw driver (Fig 13)

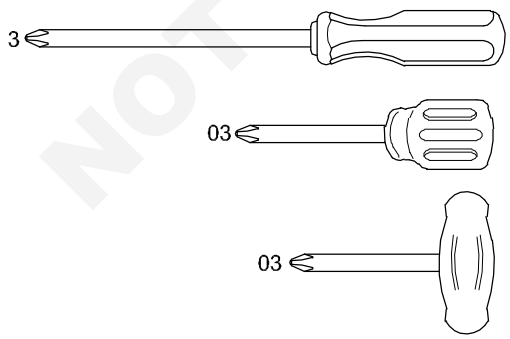

Fig 14

Screw driver with cross type tips (Fig 14)

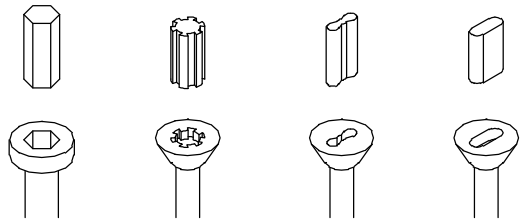

Fig 15

Screw tips aided screw heads (Fig 15)

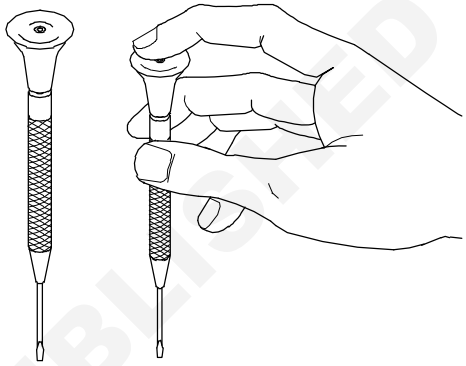

Fig 16

Instrument screw driver (Fig 16)

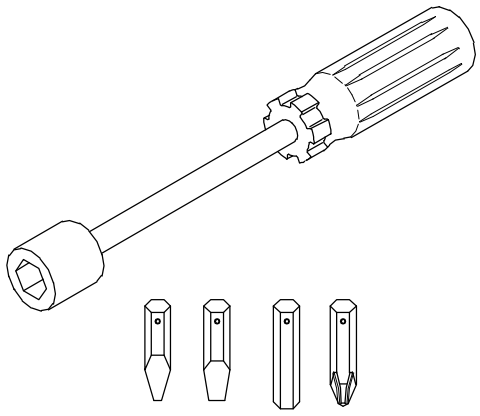

Fig 17

Screw driver interchangable tips (Fig 17)

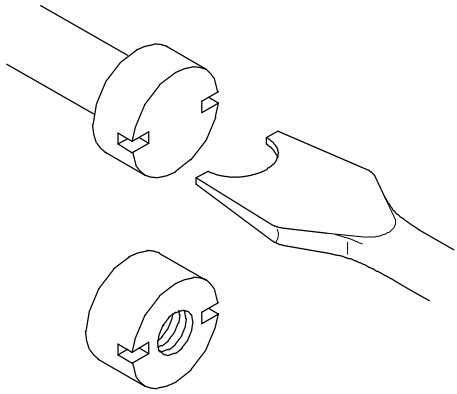

Fig 18

Special type screw driver (two rectangular recesses) (Fig 18)

© NIMI NOT TO BE REPUBLISHED

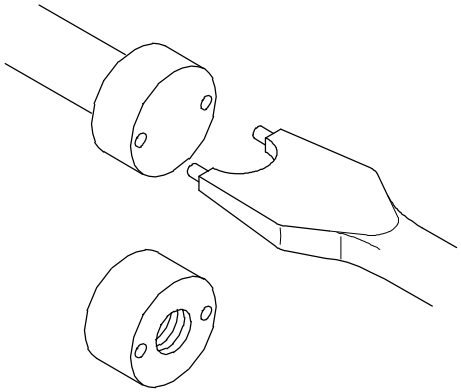

Fig 19

Special type screw driver (two round recesses) (Fig 19)

EDNEL12081J

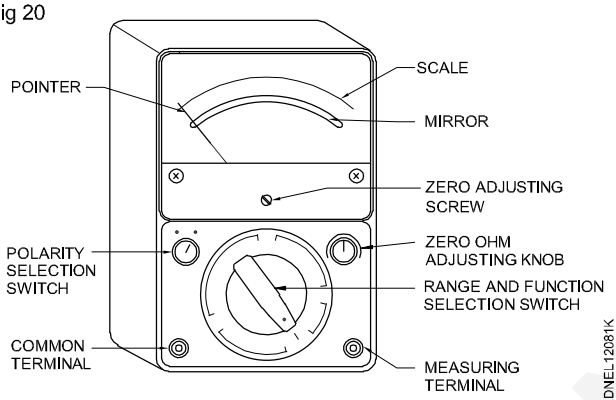

Fig 20

Analog multimeter (Fig 20)

EDNEL12081K

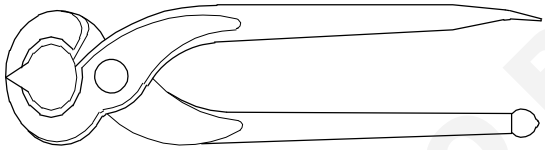

Fig 21

Pincers (Fig 21)

PINCERS

EDNEL12081L

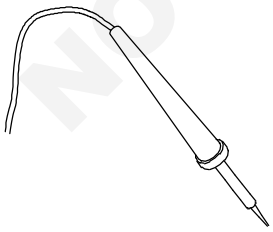

Fig 22

Soldering iron (Fig 22)

EDNEL12081M

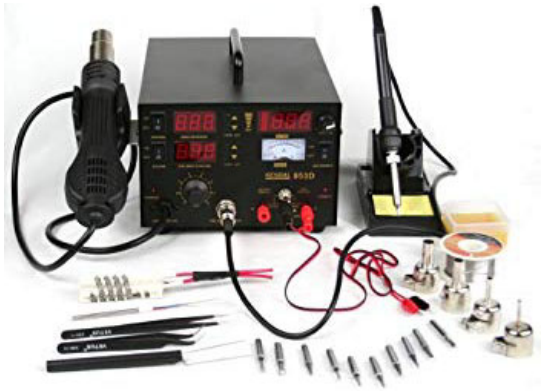

Fig 23

Soldering work station (Fig 23)

EDNEL12081N

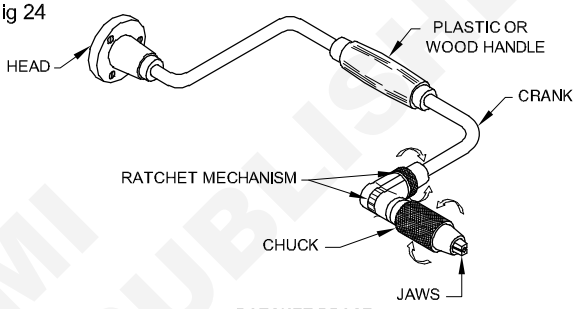

Fig 24

Ratchet brace (Fig 24)

RATCHET BRACE

EDNEL12081O

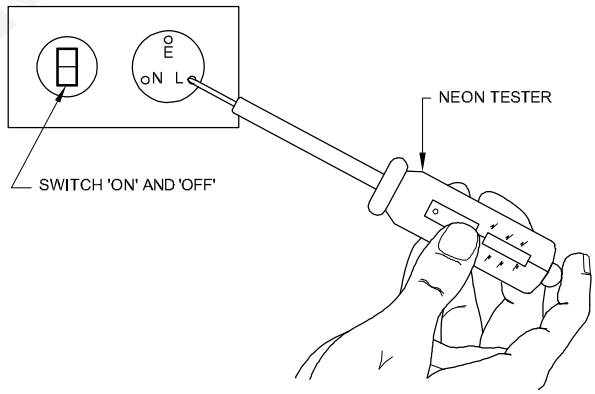

Fig 25

Neon Tester (Fig 25)

NEON TESTER

EDNEL12081P

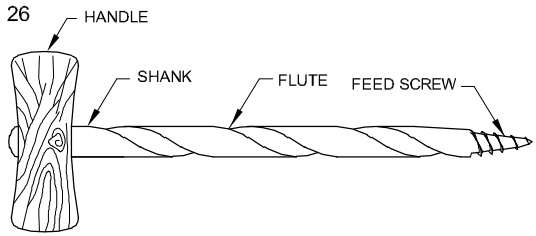

Fig 26

Gimlet (Fig 26)

GIMLET

EDNEL12081Q

© NIMI NOT TO BE REPUBLISHED

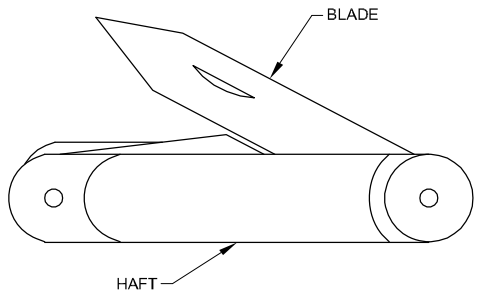

Fig 27

Electrician's knife (Fig 27)

ELECTRICIAN'S KNIFE

EDNEL12081R

Mallet (Fig 28)

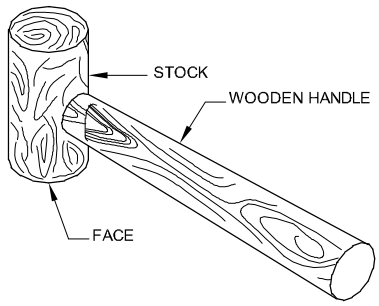

Fig 28

MALLET

EDNEL12081S

Electric drilling machine (Fig 29)

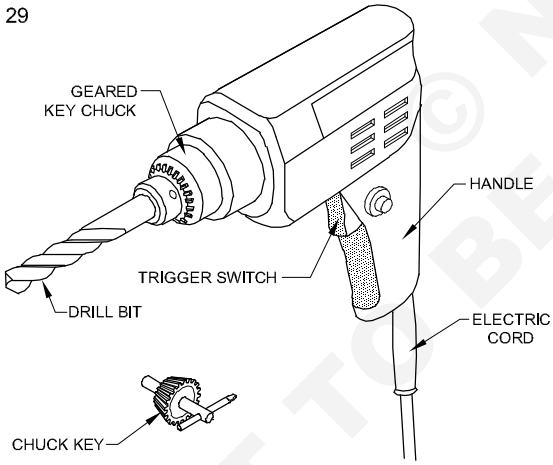

Fig 29

ELECTRIC DRILLING MACHINE

EDNEL12081T

Hand drill (Fig 30)

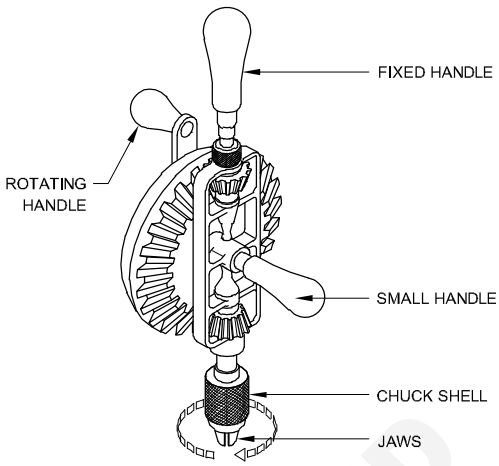

Fig 30

HAND DRILL

EDNEL12081U

Rawl plug tool (Fig 31)

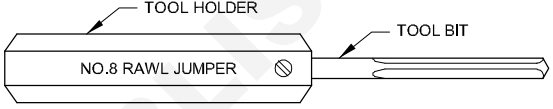

Fig 31

RAWL PLUG TOOL

EDNEL12081V

Pliers (Fig 32)

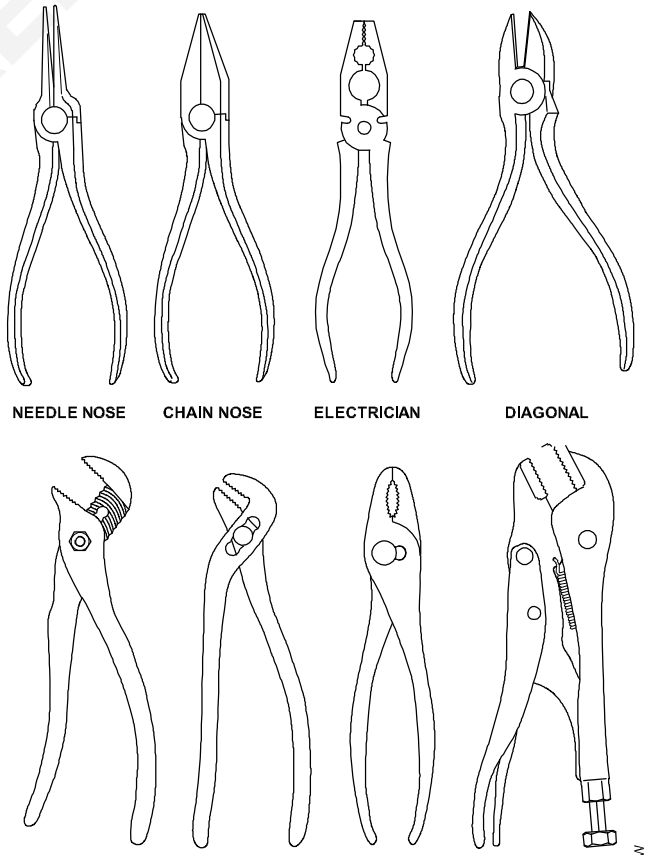

Fig 32

PLIERS

EDNEL12081W

NOT TO BE REPUBLISHED © NIMI

Tweezers (Fig 33)

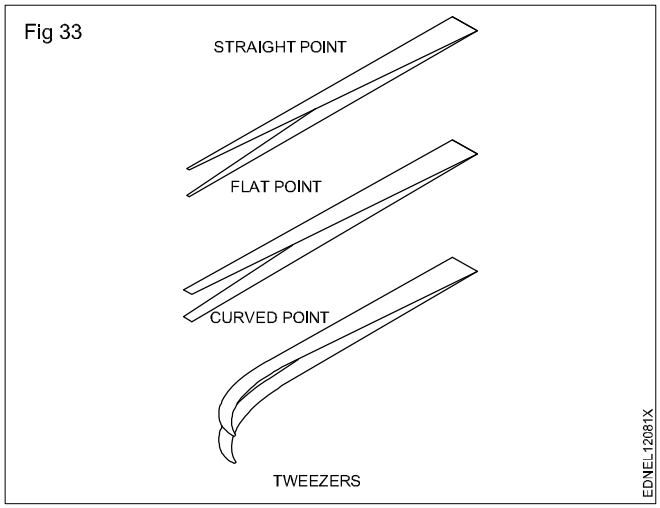

Socket extension bars (Fig 34)

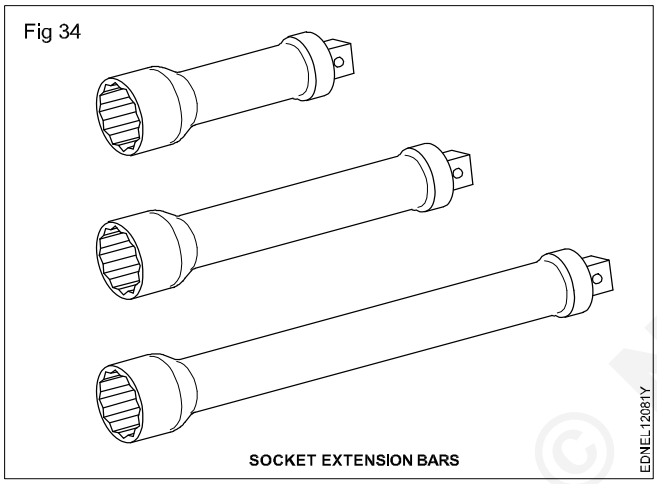

Round nose plier (Fig 35)

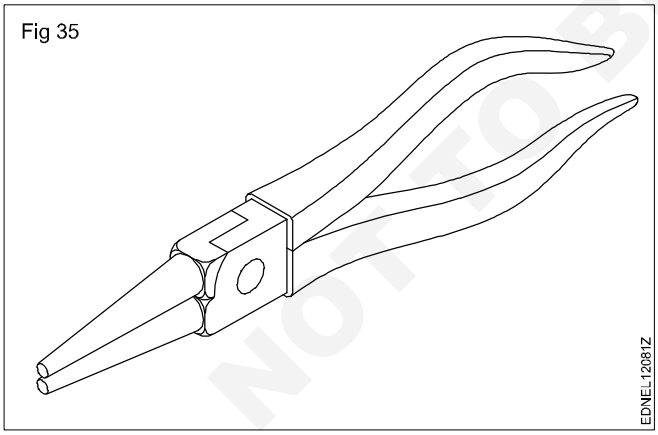

Stillson pipe wrench (Fig 36)

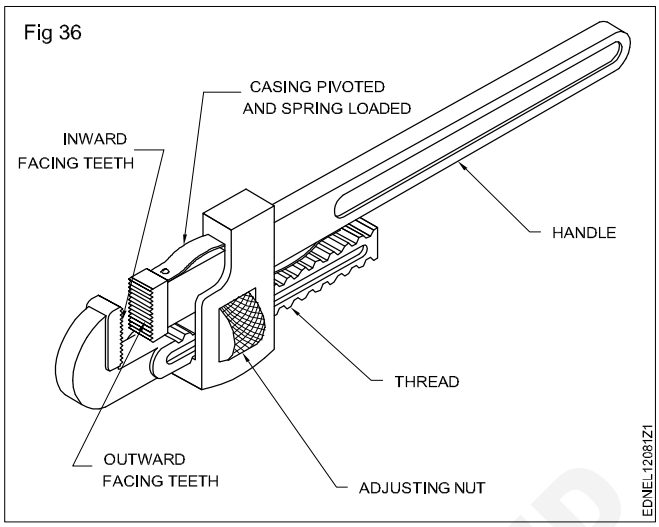

Puller (Fig 37)

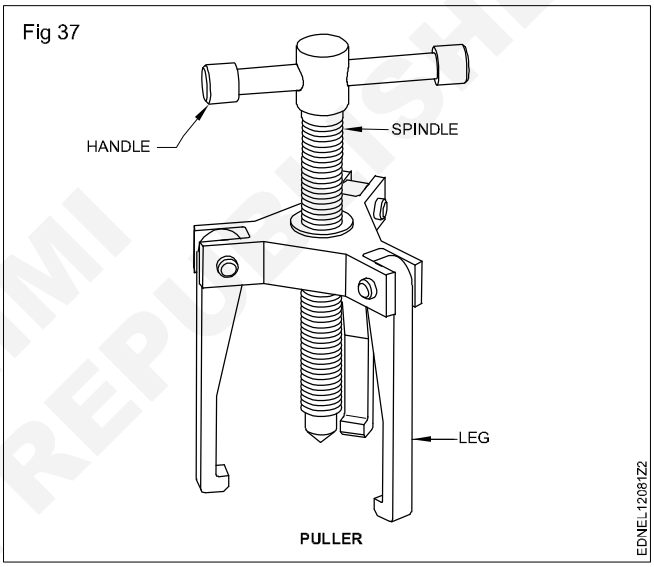

Standard wire gauge (Fig 38)

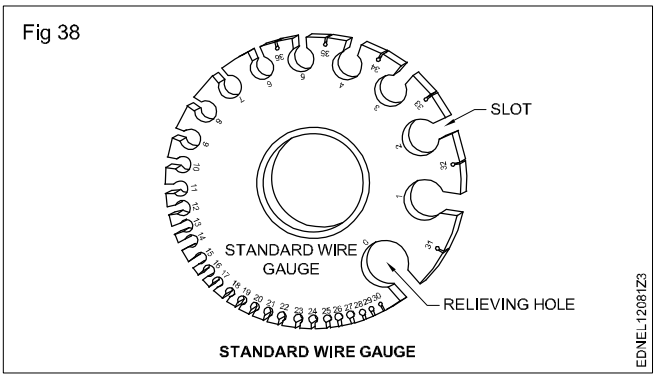

Tenon-saw (Fig 39)

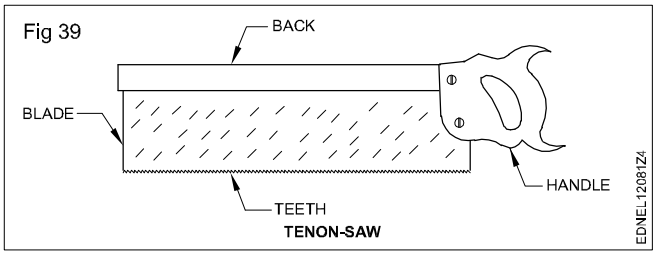

© NIMI NOT TO BE REPUBLISHED

Plumb bob (Fig 40)

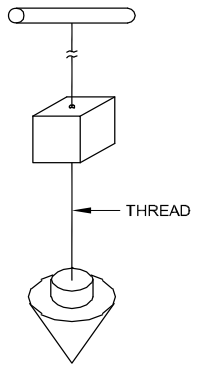

Fig 40

PLUMB BOB

EDNEL1208125

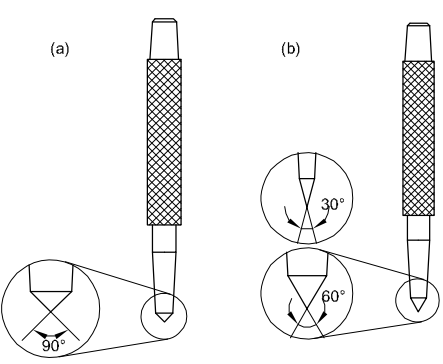

Fig 41

Centre punch (Fig 41)

EDNEL1208126

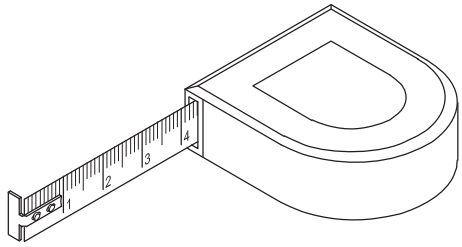

Fig 42

Tape measure (Fig 42)

TAPE MEASURE

EDNEL1208127

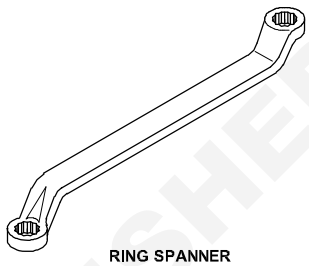

Fig 43

Ring spanner (Fig 43)

RING SPANNER

EDNEL1208128

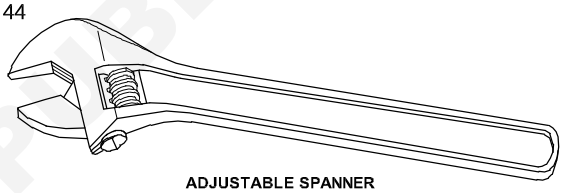

Fig 44

Adjustable spanner (Fig 44)

ADJUSTABLE SPANNER

EDNEL1208129

© NIMI NOT TO BE REPUBLISHED

Drawing of geometrical figures - Angle & triangle

Angles: Angle is the inclination between two straight lines meeting at a point or meeting when extended. AB and BC are two straight lines meeting at B. The inclination between them is called an angle. The angle is expressed in degrees or radians.

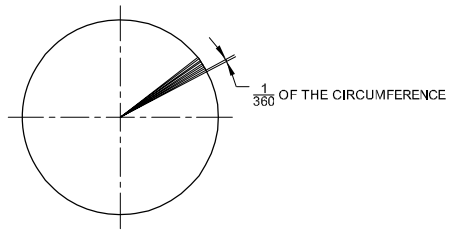

Fig 1

Concept of a degree: When the circumference of a circle is divided into 360 equal parts and radial lines are drawn through these points, the inclination between the two adjacent radial lines is defined as one degree. Thus a circle is said to contain 360°. (Fig 1)

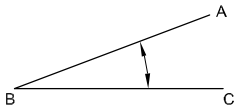

Fig 2

Acute angle: An angle that is less than 90° is called an acute angle. (Fig 2)

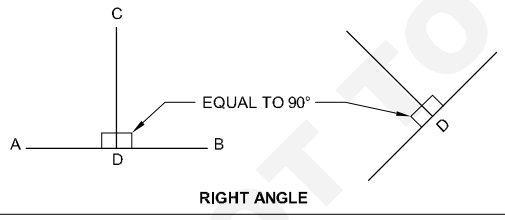

Fig 3

Right angle: The angle between a reference line and a perpendicular line is called a right angle. (Fig 3)

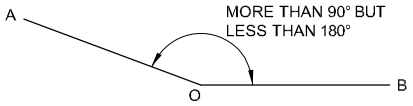

Fig 4

Obtuse angle: This refers to an angle between 90° and 180°. (Fig 4)

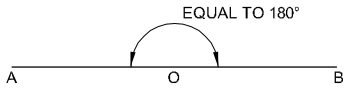

Fig 5

Straight angle: This refers to an angle of 180°. This is also called the angle of a straight line. (Fig 5)

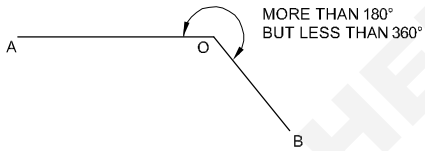

Fig 6

Reflex angle: It is the angle that is more than 180°, but less than 360°. (Fig 6)

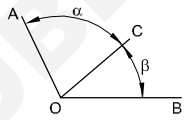

Fig 7

Adjacent angles: These are the angles lying on either side of a line. (Fig 7)

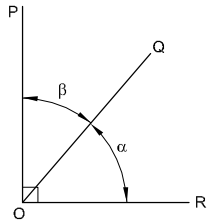

Fig 8

Complementary angles: When the sum of the two angles is equal to 90°, angle POQ + angle QOR = 90° angle POQ and angle QOR are complementary angles to each other. (Fig 8)

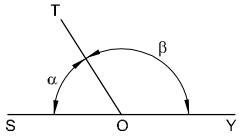

Fig 9

Supplementary angle: When the sum of the two adjacent angles is equal to 180°, for example, angle SOT + angle TOY = 180°, angle SOT and angle TOY are supplementary angles to each other. (Fig 9)

© NIMI NOT TO BE REPUBLISHED

Triangle - different types

Triangle is a closed plane figure having three sides and three angles. The sum of the three angles always equals to 180°.

To define a triangle, we need to have a minimum of three measurements as follows:

- 3 sides or
- 2 sides and one angle or
- 2 angles and one side

Types of triangles

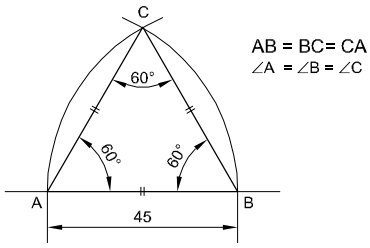

Fig 1

1 **Equilateral triangle** is a triangle having all the three sides equal. Also all the three angles are equal (60°). (Fig 1)

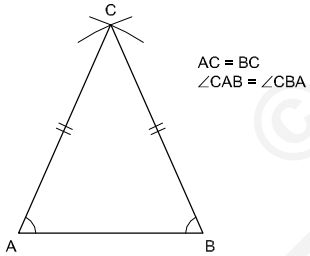

Fig 2

2 **Isosceles triangle** has two of its sides equal. The angles opposite the two equal sides are also equal. (Fig 2)

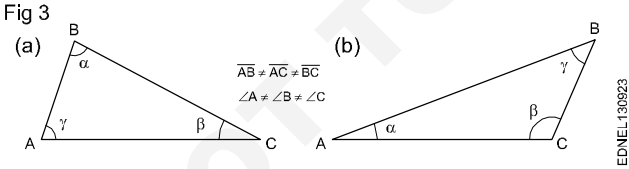

Fig 3

3 **Scalene triangle** has all three sides unequal in length. All three angles are also unequal. (Fig 3)

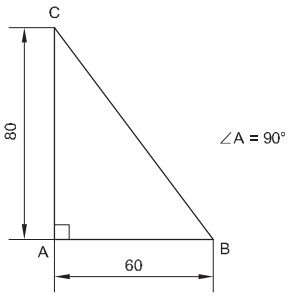

Fig 4

4 **A right-angled triangle** is one in which one of the angles is equal to 90° (Right angle). The side opposite the right angle is called the hypotenuse. (Fig 4)

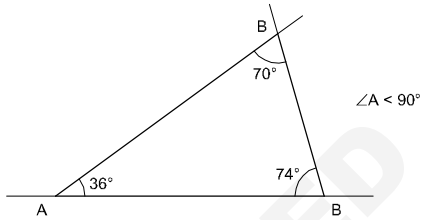

Fig 5

5 **An Acute angled triangle** is one in which all the three angles are less than 90°. (Fig 5)

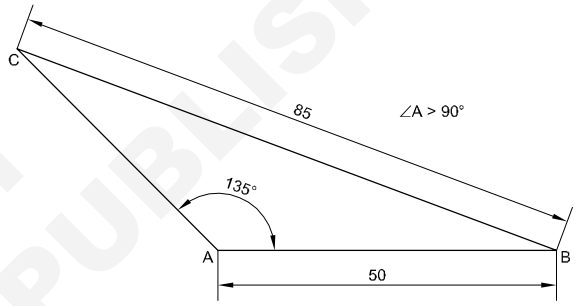

Fig 6

6 **Obtuse angled triangle** has one of the angles more than 90°. (Fig 6)

The sum of the three angles in any triangle is equal to 180°.

The sum of any two sides is more than the third side.

Procedure to draw the triangle

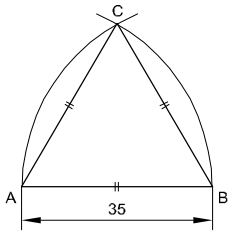

Fig 1

1 **Equilateral triangle (Fig 1) AB = BC = CA = 35 mm.**

- Draw a line and mark AB 35 mm side of the triangle.
- Draw radius from centre A and B, arcs cutting mark at C (Fig 1).
- Join CA and CB.
- ABC is a required triangle.

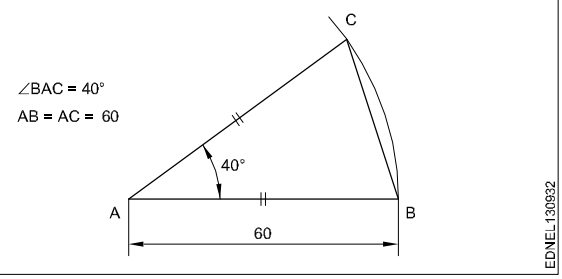

Fig 2

2 **Isosceles triangle : AB = AC = 60 mm &** $\angle BAC = 40°$ **.**

- Draw the side AB equal to 40 mm. `A' as the centre, draw an arc of radius AB.
- Draw a line AC at 40° to AB.
- Join BC to form the triangle ABC. (Fig 2)

© NIMI NOT TO BE REPUBLISHED

Exercise

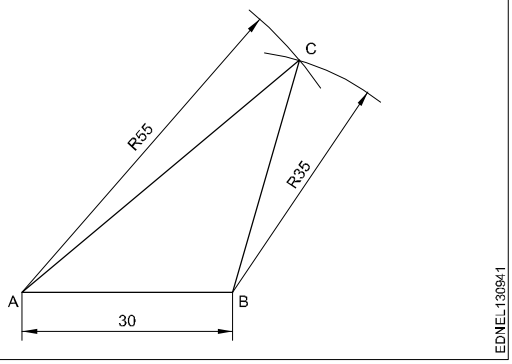

Fig 1

1 Scalene triangle: AB = 30 mm, AC = 55 mm & BC= 35 mm. (Fig 1)

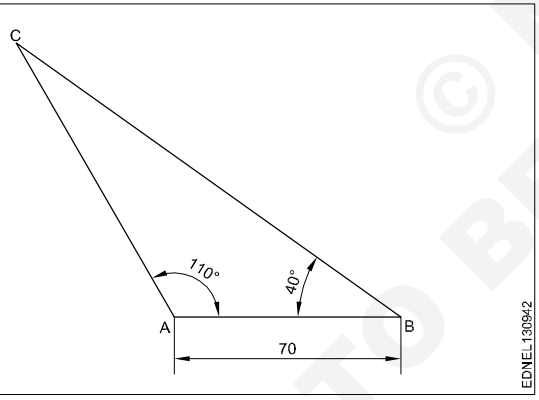

Fig 2

2 Scalene triangle: AB = 70 mm. (Fig 2)

$\angle ABC = 40° \ \& \ \angle BAC = 110°$

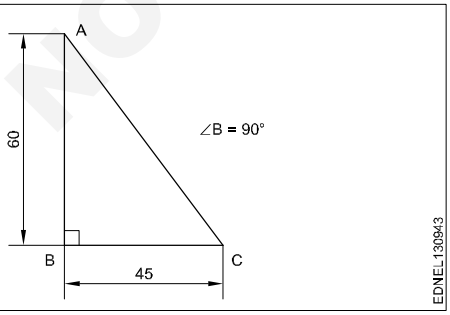

Fig 3

3 Right angled triangle: AB = 60 mm, BC = 45 mm. (Fig 3)

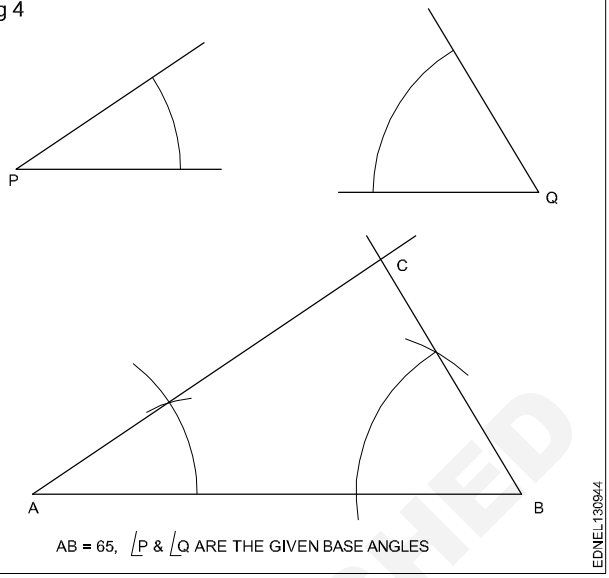

Fig 4

4 Draw a triangle when one side and 2 angles being given in Fig 4.

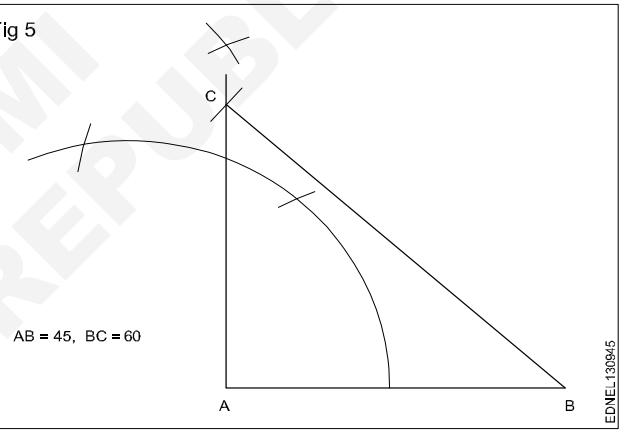

Fig 5

5 Draw a right angled triangle when the base and hypotenuse being given in Fig 5.

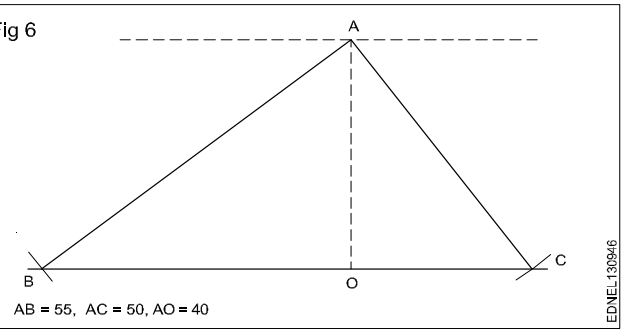

Fig 6

6 Draw a triangle with the altitude and two sides being given in Fig 6.

© NIMI NOT TO BE REPUBLISHED

Drawing of geometrical figures - Circle

Circle: Circle is a plane figure bounded by a curve, formed by the locus of a point which moves so that it is always at a fixed distance from a stationary point the "Centre".

Radius: The distance from the centre to any point on the circle is called the "Radius".

Diameter: The length of a straight line between two points on the curve, passing through the centre is called the "Diameter". (D: Dia or d) It is twice the radius.

Circumference: It is the linear length of the entire curve, equal to πD .

Arc: A part of the circle between any two points on the circumference or periphery is called an 'Arc'.

Chord: A straight line joining the ends of an arc is called the chord. (Longest chord of the circle is the diameter)

Segment: A part of the circle or area bound by the arc and chord is the segment of the circle.

Sector: It is the part of a circle bounded by two radii (plural of radius) meeting at an angle and an arc.

Quadrant: Part of a circle with radii making 90° with each other is a quadrant (one-fourth of the circle).

Half of the circle is called a semi-circle.

Tangent: The tangent of a circle is a straight line just touching the circle at a point. It does not cut or pass through the circle when extended.

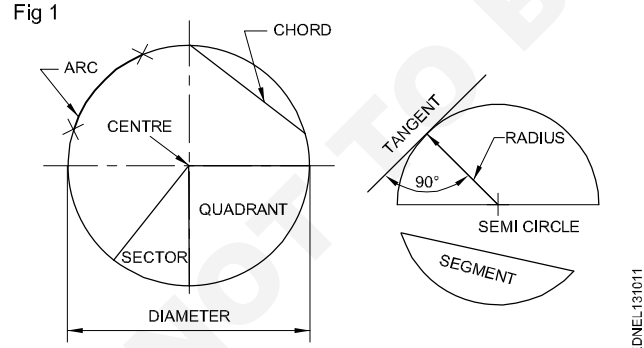

Fig 1

Fig 1 shows all the above elements.

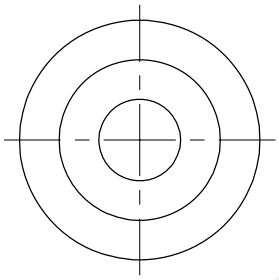

Fig 2

Concentric circles: When two or more circles (drawn) have a common centre, they are called concentric circles. Ball-bearing is the best example of concentric circles. (Fig 2)

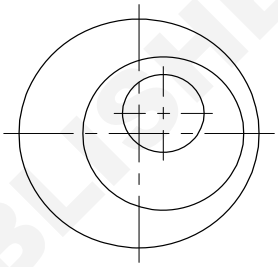

Fig 3

Eccentric circles: Circles within a circle but with different centres are called eccentric circles. (Fig 3)

Circle and Arcs

Exercise

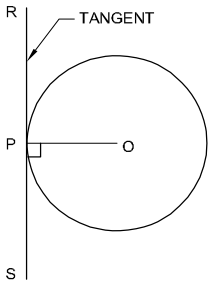

Fig 1

1 Draw a tangent to a given circle of ϕ 50 mm at any point `P' on it. (Fig 1)

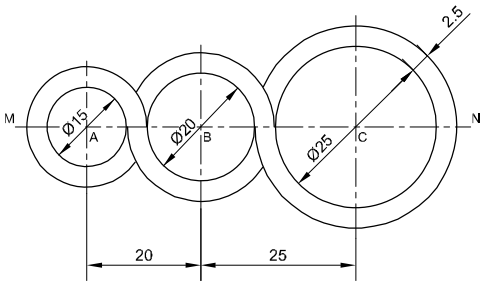

Fig 2

2 Draw a loop of 3 circles pattern. (Fig 2)

Draw any line MN and mark points A,B and C. So that AB = 20 mm and BC = 25 mm.

© NIMI NOT TO BE REPUBLISHED

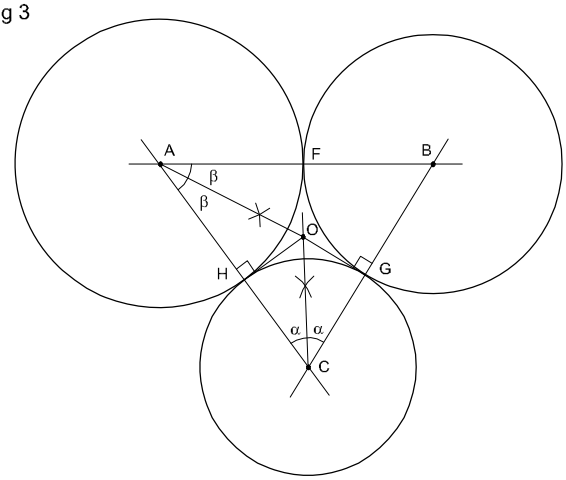

Fig 3

3 3 Draw three circles tangential to each other if centres A, B & C are given. (Fig 3)

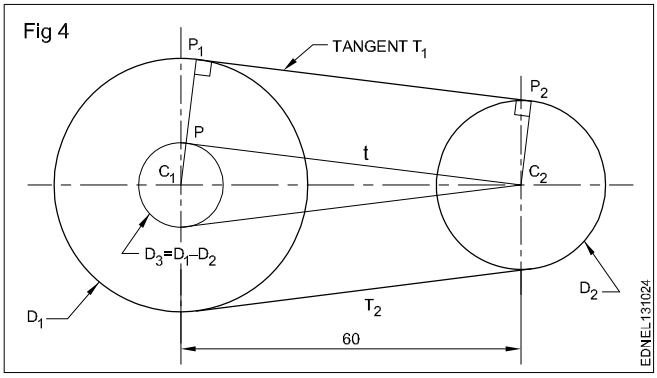

Fig 4

4 Draw external tangents to circles of dia 40 and 30 and centre distance 60 mm. (Fig 4)

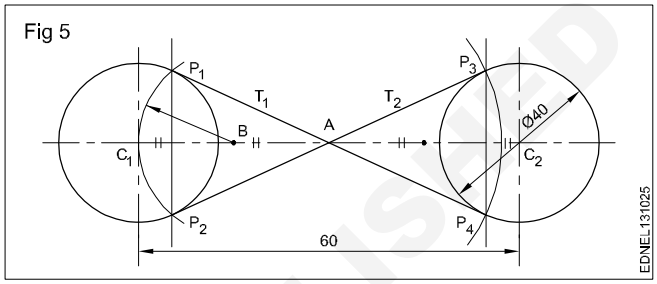

Fig 5

5 Draw internal tangents to circles of the same diameter 40 each and a centre distance of 60 mm. (Fig 5)

© NIMI
NOT TO BE REPUBLISHED

Drawing of geometrical figures - Square, rectangle and parallelogram

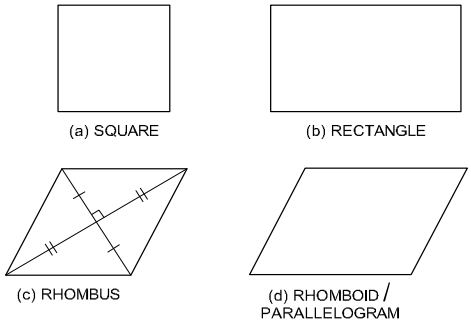

Fig 1

A quadrilateral is a plane figure bounded by four sides and four angles. The sum of the four angles in a quadrilateral is (interior angles) equal to 360°. The side joining opposite corners is called diagonal. To construct a quadrilateral out of four sides, four angles and two diagonals a minimum of five dimensions are required of which two must besides. Quadrilaterals are also referred as Trapezium. (Fig 1)

Types of quadrilaterals (Fig 1)

- Square
- Rectangle
- Rhomboid / Parallelogram

Square: In a square all the four sides are equal and its four angles are at right angles. The two diagonals are equal and perpendicular to each other.

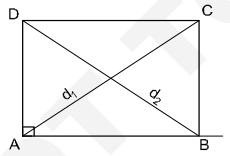

Fig 2

Rectangle (Fig 2): In a rectangle, opposite sides are equal and parallel and all four angles are right angles.

Fig 2 shows a rectangle ABCD, Sides AB = DC and BC = AD. Diagonals AC and BD are equal. Diagonals are not bisected at right angles.

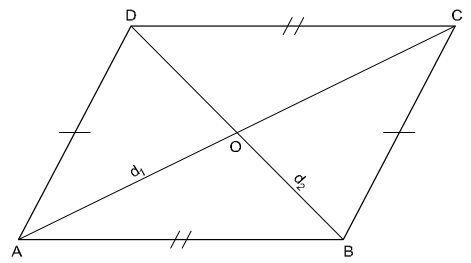

Fig 3

Rhomboid/Parallelogram (Fig 3): In a parallelogram, opposite sides are equal and parallel. Opposite angles are also equal. Diagonals are not equal but bisect each other.

Procedure to draw the square, rectangle and parallelogram

Square

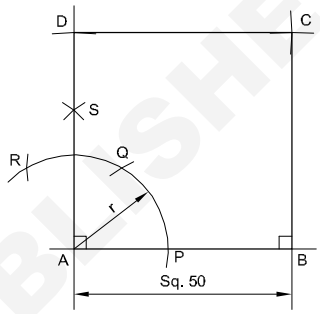

Fig 1

1 **1st method** (Fig 1)**:** A square of side 50 mm by erecting perpendicular using compass and 45° set square.

Draw a line 50mm. 'A' as centre draw an arc of convenient radius. Same arc cut and mark as PQR. Draw a line perpendicular, mark 50mm and make a square as shown in figure.

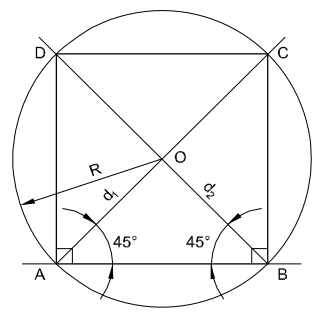

Fig 2

2 **2nd method (Fig 2):** A square of side 60 mm using 45° setsquare and compass.

Draw a horizontal line AB = 60 mm. From point 'A' & 'B' using 45° setsquare draw diagonal and circle of radius OA with centre 'O'. Join points AD, DC & CB to complete the required square.

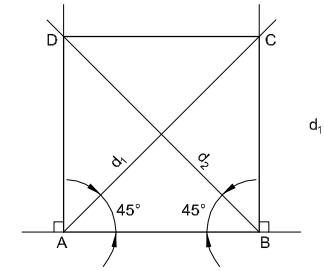

Fig 3

3 **3rd method (Fig 3):** A square of side 60 mm long by erecting perpendicular and also using 45° setsquare. Mark AD, BC and join ABCD to get the required square.

© NIMI NOT TO BE REPUBLISHED

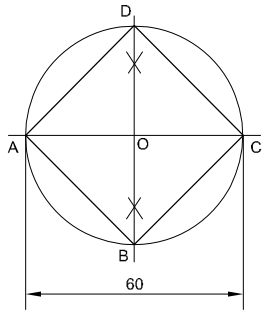

Fig 4

4 Square having diagonal 60 mm (Fig 4)

Draw horizontal and vertical centre lines intersect at 'O' and make a circle. Join all the points ABC&D to get the required square.

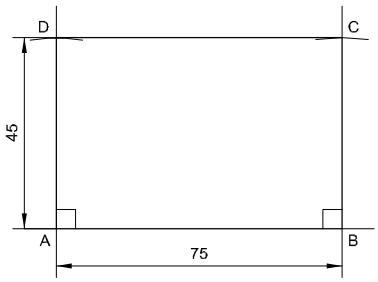

Fig 5

5 Rectangle (Fig 5)

Draw AB = 75 mm and side AD = 45 mm using setsquare and compass. Draw BC = 45 mm using setsquare and compass. Join ABCD to get the required rectangle.

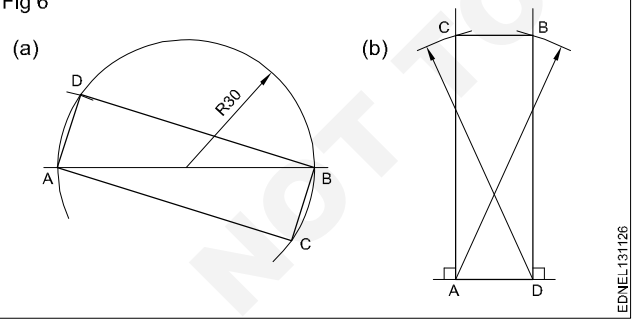

Fig 6

6 Rectangle - Diagonal - 60 mm and one side 20 mm
1st method (Fig 6a)

2nd method (Fig 6b)

ADBC is the required rectangle of side 20 mm and diagonal 60 mm by using setsquare and compass.

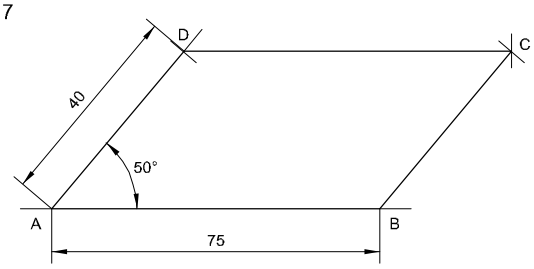

Fig 7

7 Parallelogram (Fig 7)

Sides = 75 mm and 40 mm, angle 50°

- Draw line AD equal to 40 mm and 50° angle to AB.
- 'D' as centre, draw an arc of radius equal to AB.
- 'B' as centre, draw an arc of radius equal at AD, upwards such that they meet at a point 'C'. Join ABCD to get the required parallelogram.

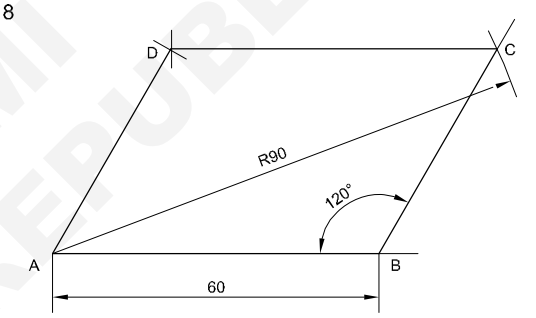

Fig 8

8 Parallelogram (Fig 8)

Parallelogram - Side AB = 60 mm

Diagonal AC = 90 mm ∠ABC = 120°

- Draw a line AB = 60 mm. Draw a line from B to an angle 120° to AB.
- 'A' as centre with radius 90 mm, draw an arc cutting 120° line from 'B' at 'C'.
- 'C' as centre, radius = AB, draw an arc.
- 'A' as centre and BC as radius, draw another arc, both arcs meet at 'D'. Join AD and DC.

  ABCD is the required parallelogram.

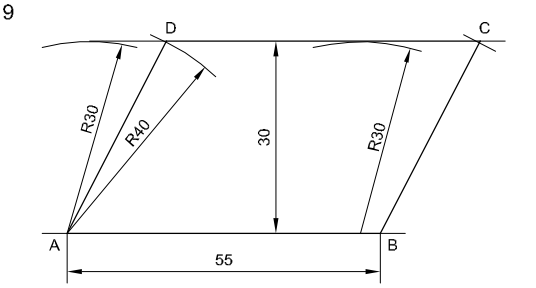

Fig 9

9 Parallelogram (Fig 9)

Sides AB = 55 mm, BC = 40 mm and vertical height = 30 mm.

- Draw the line AB = 55 mm long.
- 'A' and 'B' as centres and radius (R) 30 mm, draw arcs above the line.
- Draw a parallel tangential line to AB touching the arcs.
- 'A' and 'B' as centres, draw an arc of 40 mm radius cutting the line at 'D' and 'C'.

  ABCD is the required parallelogram.

© NIMI NOT TO BE REPUBLISHED

Lettering and numbering - Single stroke

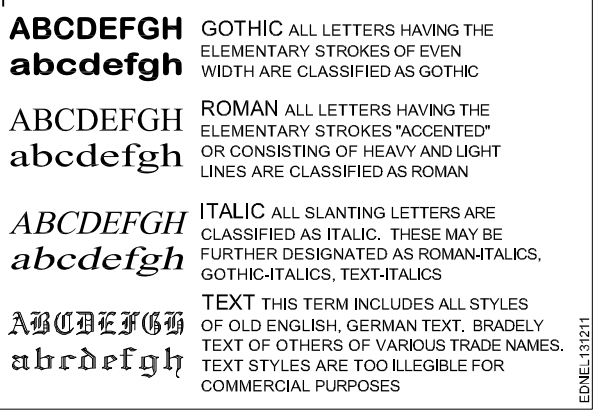

Fig 1

Styles of lettering: Many styles of lettering are in use today. However, a few styles which are commonly used are shown in Fig 1.

Standard heights/Width: The standard heights recommended by BIS SP: 46-2003 are in the progressive ratio of “square root 2”. They are namely 2.5 - 3.5 - 5 - 7 - 10 - 14 and 20 mm. The height of lower case letter (without tail or stem) are 2.5, 3.5, 5, 7, 10 and 14 mm.

There are two standard ratios for the line thickness “d”. They are A & B. In A = line thickness (d) is h/14 and in B=line thickness (d) is h/10.

Lowercase means small letters, as opposed to capital **letters**. The word yes, is for example, is in **lowercase**, while the word YES is in **upper case**. For many programmes, this distinction is very important. Programmes that distinguish between **uppercase** and **lowercase** are said to be case sensitive

The width of different letters in terms of “d” is as follows:

Lettering A

Width (W)	Capital letters	Width
1	I	1d
5	J,L	5d
6	C,E,F	6d
7	B,D,G,H,K,N,O,P,R,S,T,U & Z	7d
8	A,Q,V,X,Y	8d
9	M	9d
12	W	12d

Lower case letters and numerals

Width (W)	Letters/Numerals	Width
1	i	1d
3	j,l	3d
4	f,t,l	4d
5	c,r	5d
6	a,b,d,e,g,h,k,n,o,p,q,s,u,v;3;5	6d
7	a,0 (zero), 2,4,6,7,0,8,9	7d
9	m	9d
10	w	10d

The width of different letters in terms of stroke (line) is as follows:

Uppercase Lettering BIS SP: 46-2003

Width (W)	Capital letters
1	I
4	J
5	C,E,F,L
6	B,D,G,H,K,N,O,P,R,S,T,U & Z
7	A,M,Q,V,X,Y
9	W

Lower case letters and numerals

Width (W)	Letters/Numerals
1	i
2	l
3	j,l
4	c,f,r,t
5	a,b,d,e,g,h,k,n,o,,q,s,u,v,x,y,x
	0,2,3,5 to 9
	0,2,3,5 to 9
6	a,4

NOT TO BE REPUBLISHED © NIMI

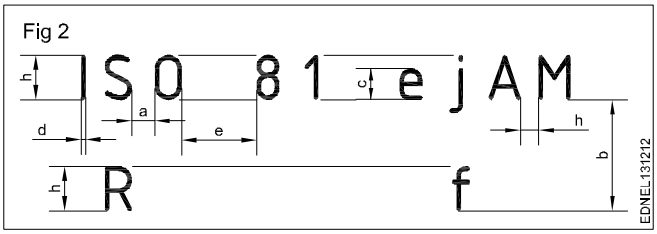

Fig 2

Spacing of letters: Recommended spacing between characters, a minimum spacing of baselines and minimum spacing between words as per BIS SP: 46-2003 are given below in Fig 2.

Lettering

Procedure

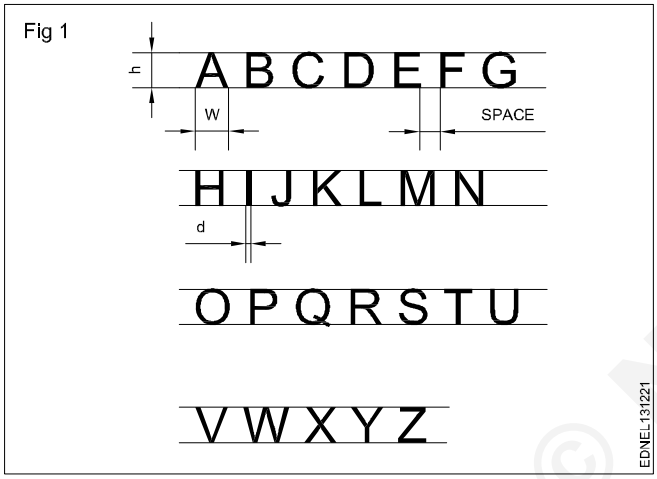

Fig 1

1 Print 10 mm single stroke capital letters and numerals in vertical style using either scale or set-square and by freehand. (Fig 1)

- Draw horizontal parallel lines (thin lines) of 10 mm distance.

10 mm distances denote the height of the letter.

- Mark the width of the letters recommended by BIS (IS:9609-1983)

The width of different letters in terms of `d' is as follows: `d' indicates stroke thickness i.e d: h/10.

Width (W)	Capital letters
1	I
4	J
5	C,E,F,L
6	B,D,G,H,K,N,O,P,R,S,T,U & Z
7	A,M,Q,V,X,Y
9	W

For curved letters use a smooth freehand curve.

Print straight line letters using either scale or set-squares.

To maintain the uniform thickness of the line, use a conical point soft grade pencil and avoid too much sharpness.

Guidelines of both top and bottom should always be drawn with a sharp pencil.

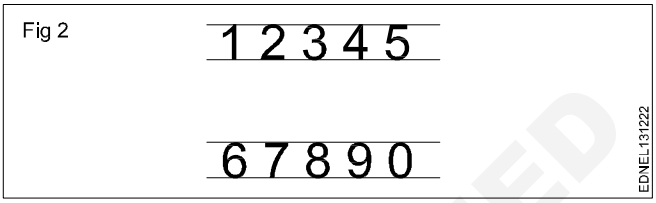

Fig 2

Numerals 2.1 (Fig 2)

- Follow the same procedure of letters.
- `h' is height of numerals and `d' is the stroke thickness.

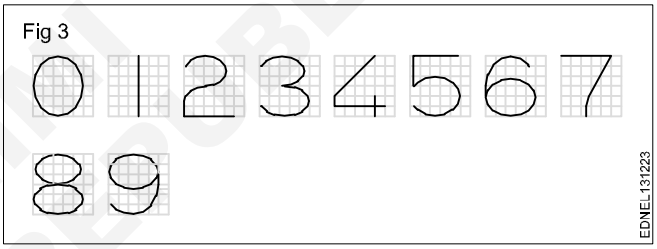

Fig 3

- Width of numerals in terms of `d' is as follows shown in square grid (Fig 3).

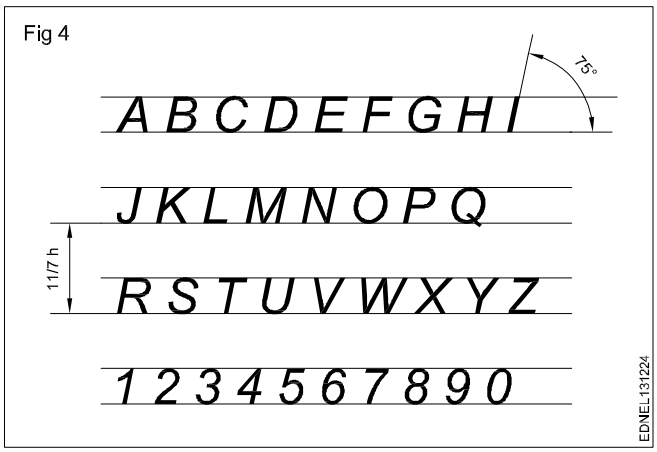

Fig 4

2 Print 10 mm single stroke capital letters and numerals in inclined style (Fig 4).

© NIMI NOT TO BE REPUBLISHED

Practice the following lettering exercises in A3/A4 paper as per the given ratio

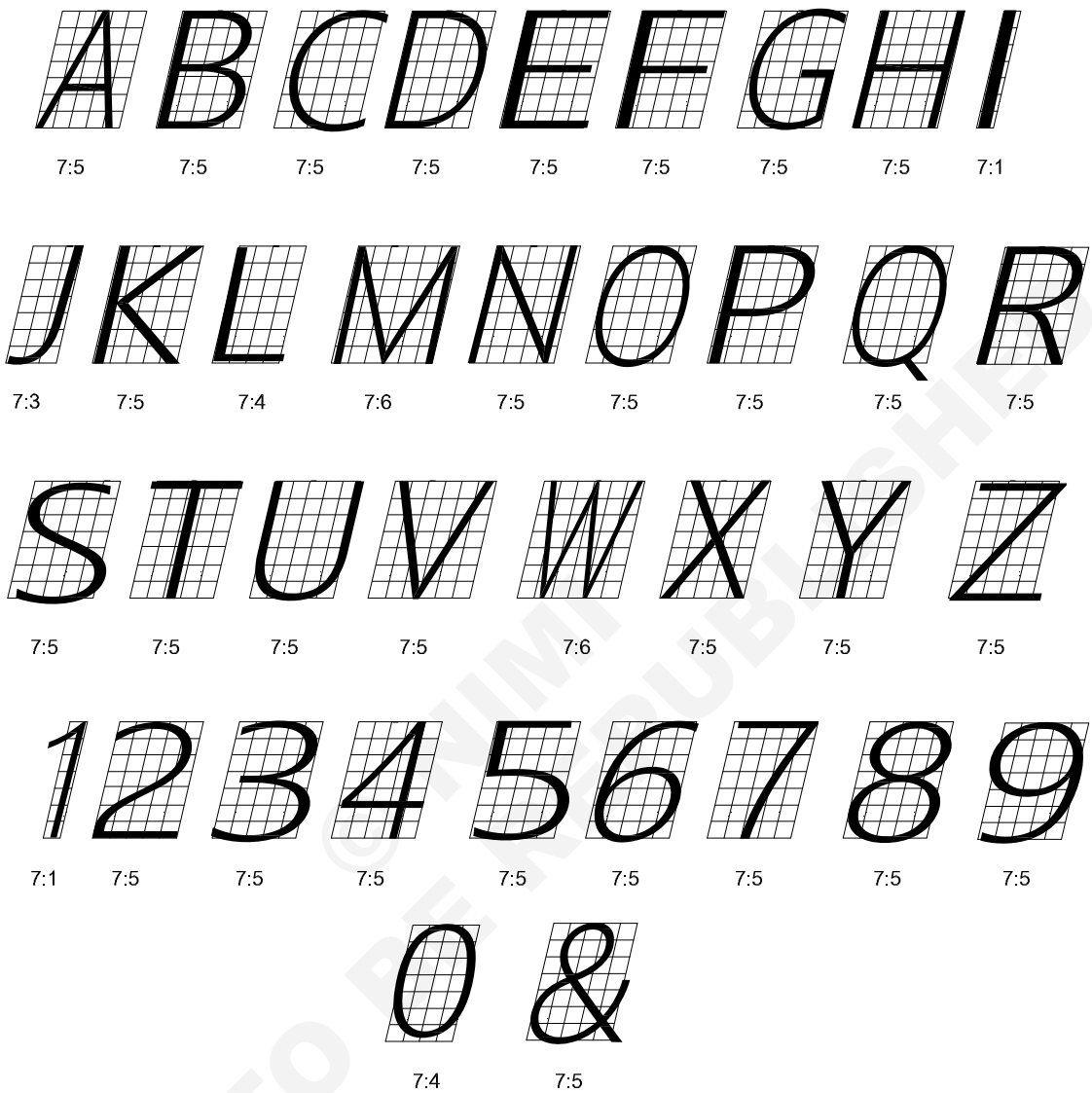

Fig 5

1 Single stroke inclined letters of ratio 7:6, 7:5, 7:4, 7:3, 7:1 (Fig 5)

SINGLE STROKE INCLINED LETTERS

EDNEL131225

NOT TO BE REPUBLISHED © NIMI

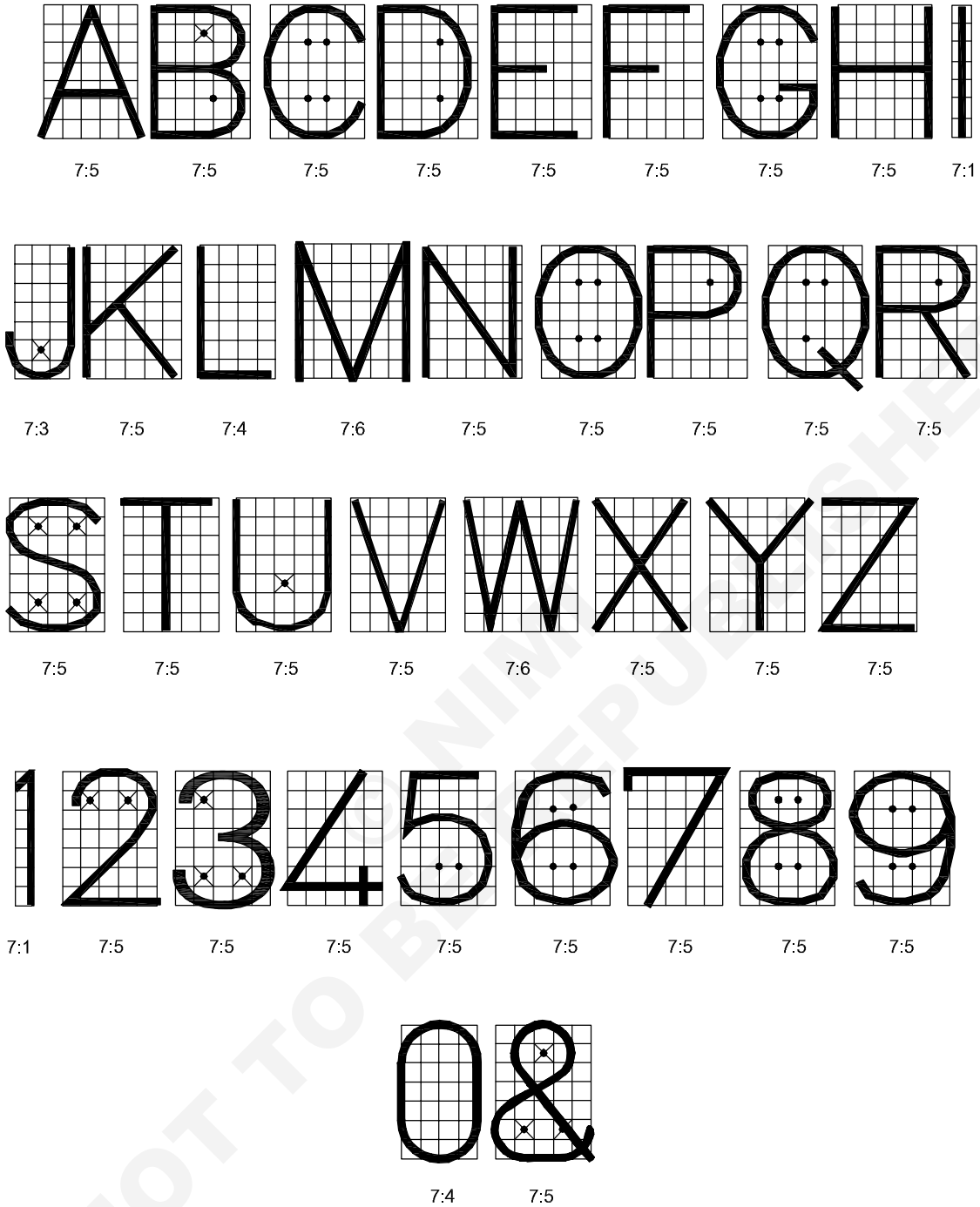

Fig 6

2 Single stroke vertical letters of ratio 7:6, 7:5, 7.4, 7:3, 7:1 (Fig 6)

SINGLE STROKE VERTICAL LETTERS

EDNEL131226

© NIMI NOT TO BE REPUBLISHED

Dimensioning Practice - Types of arrowhead

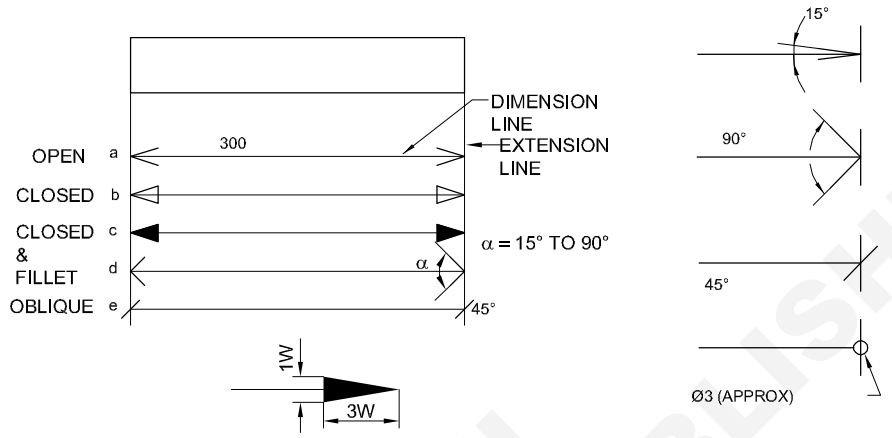

Fig 1

Dimension line: These are thin continuous lines, terminated at ends by arrowheads, dots or oblique lines touching the extension line. (Fig 1)

A dimension line may cut or cross another dimension line where there is no other way.

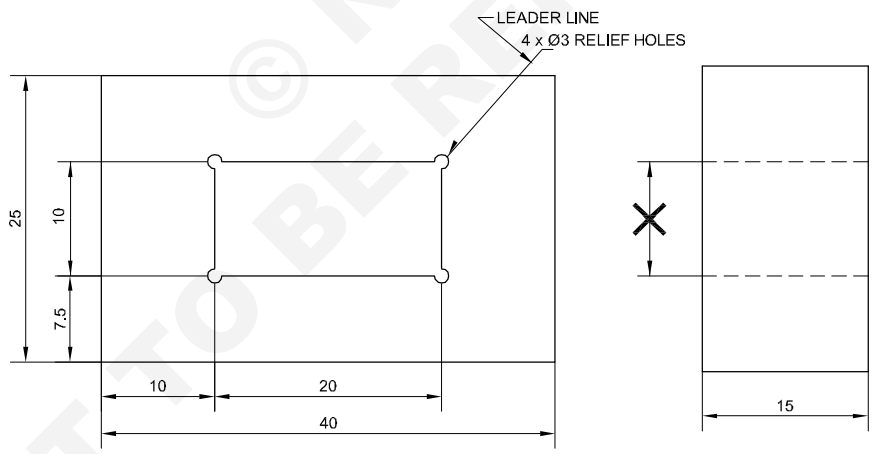

Fig 2

Dimension to the hidden lines be avoided. (Fig 2)

Arrowheads may be placed outside where space is insufficient.

Leader line: It is a thin continuous line. It connects a note or dimension with the features to which it applies. (Fig 2)

Termination and Origin indication: The size of the terminations (arrowheads/oblique strokes) shall be proportional to the size of the drawing. Only one style of arrowhead shall be used on a single drawing. However, where the space is too small for the arrowheads, it may be substituted by a dot or by an oblique line. Arrowheads are drawn as short lines forming barbs at any convenient included angle between 15° and 90°. They may be open, closed or closed and filled in. Oblique strokes are drawn as short lines inclined at 45°. (Fig 1)

Indicating dimensional values on drawings: All dimensional values shall be shown on drawings in characters of sufficient size to ensure complete legibility on the original drawings as well as on reproductions made from micro-filming.

They shall be placed in such a way that they are not crossed or separated by any other line on the drawing.

© NIMI NOT TO BE REPUBLISHED

Dimensioning - Position of dimensioning (aligned, unidirectional)

Definitions related to dimensioning

Dimension: It is a numerical value expressed as an appropriate unit of measurement and indicated graphically on technical drawings with lines, symbols and notes.

Dimensions are classified according to the following types:

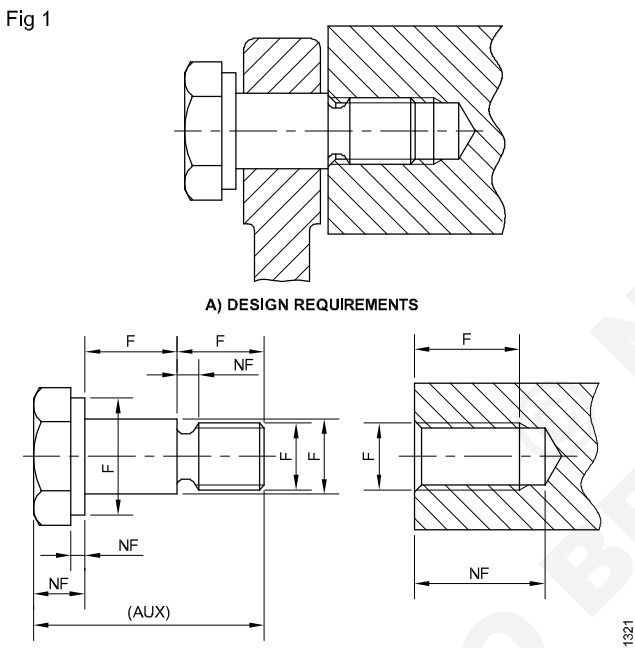

Fig 1

Functional dimension (F): It is a dimension that is essential to the function of the component or space. They are generally shown with limits. (Fig 1)

Non-functional dimension (NF): It is a dimension that is not essential for the function of the component or space.

Auxiliary or Reference dimension (AUX/REF): It is the dimension given for information only. It is derived from the values given on the drawing or related documents and it will not be given for production or inspection. (Fig 1)

Methods of indicating values

Methods of indicating values: There are two methods used for indicating the values. Only one method should be used on anyone drawing.

Method 1 Aligned system

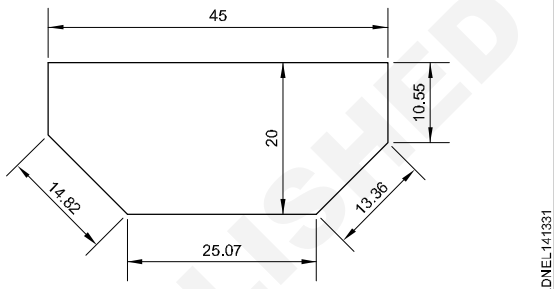

Fig 1

Dimensional values shall be placed parallel to their dimension lines and preferably near the middle, above and clear of the dimension line. However, values shall be indicated so that they can be read from the bottom of the the right-hand side of the drawing. Dimension lines should not be broken. Dimensioning of angles is also given in the same way. (Fig 1) This method is known as an **aligned system** of dimensioning.

Method 2 Unidirectional system

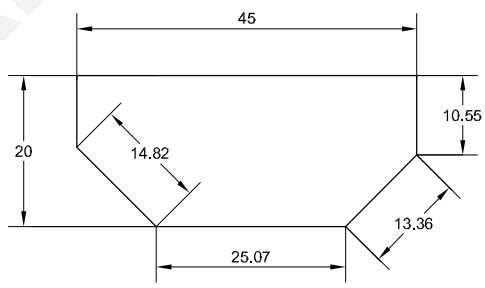

Fig 2

Dimensional values shall be indicated so that they can be read from the bottom of the drawing sheet. Non-horizontal dimension lines are interrupted, preferably near the middle so that the value can be inserted. (Fig 2). This method is termed a **unidirectional system** of dimensioning.

NOT TO BE REPUBLISHED

Symbolic representation - Different electrical symbols used in the related trades

Sign and symbols for Electrical group trades

S.No.	Description	Symbol
1	D.C.	
2	A.C.	
3	Positive	
4	Negative	
5	Single Phase A.C. 50 Hz	1Ø 50 Hz
6	Three Phase A.C., 50 Hz	3Ø 50 Hz
7	A.C. / D.C.	
8	3-Phase line	L_1 L_2 L_3
9	Neutral line	
10	Earth	

S.No.	Description	Symbol
11	Cell	+ -
12	Battery	+ -
13	Single pole single throw switch	
14	Push-button switch	
15	Energy meter	Kwh
16	Alternator	A
17	Generator	+ G -
18	D.C. Motor	+ M -

© NIMI NOT TO BE REPUBLISHED

S.No.	Description	Symbol
19	A.C.Motor Single phase	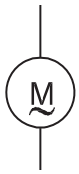
20	3-phase squirrel cage motor	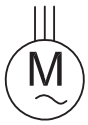
21	3-phase slip ring motor	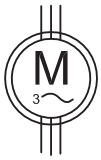
22	Capacitor: Fixed, variable	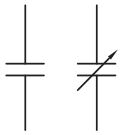
23	Electrolytic Capacitor	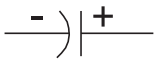
24	Two-way switch	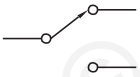
25	Fuse: ordinary catridge	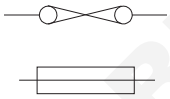
26	Socket 2 pin, 3 pin	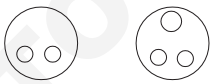
27	Aerial / Antenna	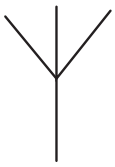
28	Voltmeter	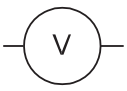
29	Ammeter	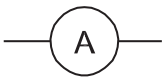

S.No.	Description	Symbol
30	Ohm Meter	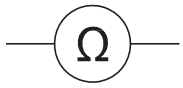
31	Watt Meter	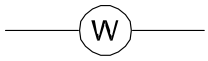
32	Lamp	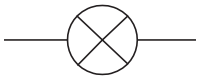
33	Electric bell	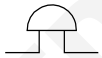
34	Buzzer	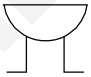
35	Connections: star, Delta	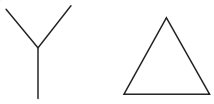
36	Choke	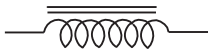
37	Transformers	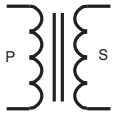
38	Resistor : Fixed	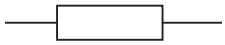
39	Resistor: variable	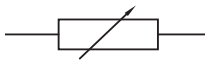
40	Diode	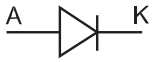
41	Auto transformer	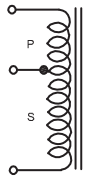
42	SCR	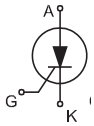

© NIMI NOT TO BE REPUBLISHED

S.No.	Description	Symbol
43	UJT	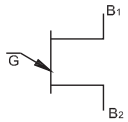
44	SPS T switch	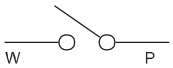
45	DPS T switch	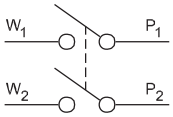
46	SPD T switch	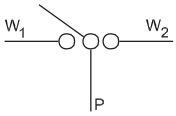
47	DPD T switch	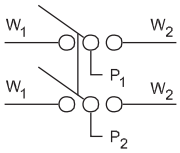
48	Single Pole 5 way rotary switch	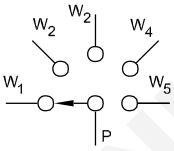
49	SPDT slide switch	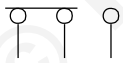
50	Relay contacts	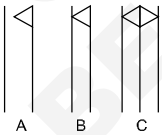
51	Transformer tapped secondary	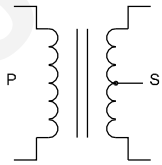
52	Shielded wire	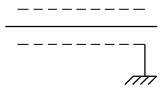
53	Zener diode	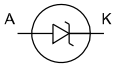
54	Schottky diode	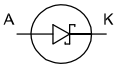
55	Diac	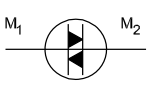

S.No.	Description	Symbol
56	SCR	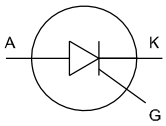
57	TRIAC	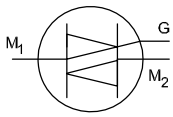
58	PNP transistor	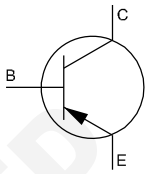
59	NPN transistor	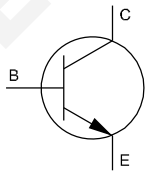
60	FET N-channel	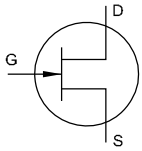
61	FET P-channel	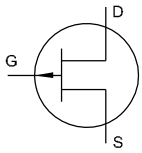
62	Unijunction transistor	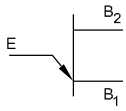
63	LED diode	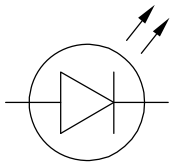
64	Photo voltaic cell	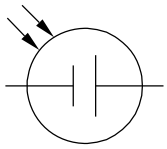
65	AND Gate	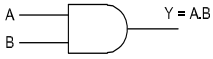

© NIMI NOT TO BE REPUBLISHED

S.No.	Description	Symbol
66	NAND Gate	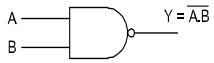
67	OR Gate	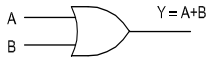
68	NOR Gate	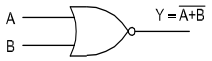
69	NOT Gate	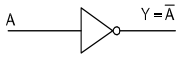
70	EX-OR Gate	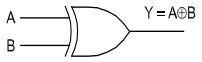
71	EX-NOR Gate	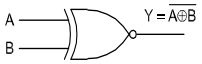
72	Piezo-electric buzzer	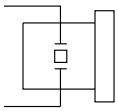

S.No.	Description	Symbol
73	Galvanometer	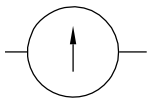
74	Analog multimeter	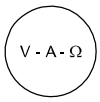
75	Thermo couple meter	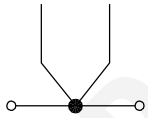
76	IGBT	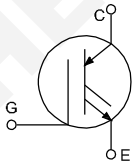
77	IC	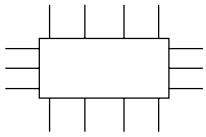

© NIMI NOT TO BE REPUBLISHED

Reading of electrical circuit diagram

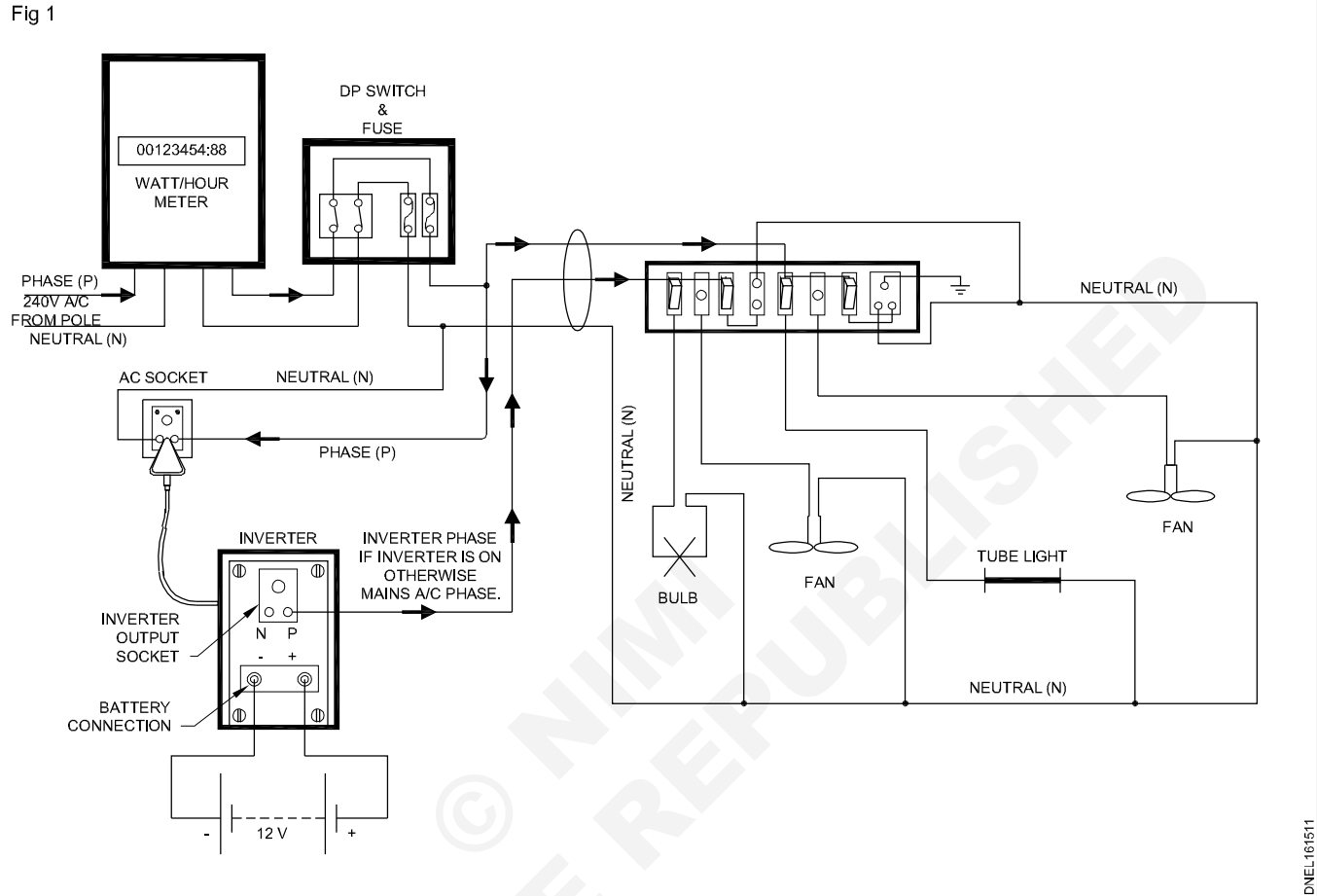

Fig 1

Inverter installation (Fig 1)

Read and write the Following (Fig 1)

1 How to make panel board?

2 What is the purpose of inverter?

3 What is the use of MCB?

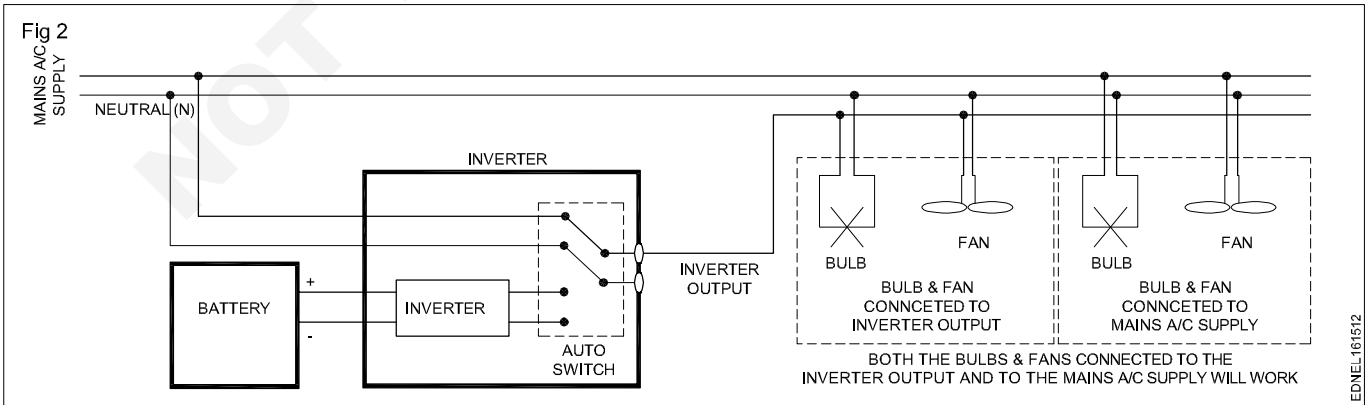

Fig 2

When A.C supply returns, the inverter will once again connect the load, which are connected to its output to the main supply (Fig 2)

Read and write the Following (Fig 2)

1 Draw the installation diagram of inverter?

2 Whether inverter output is AC or DC?

3 What are the safety required to connect battery?

4 How to connect battery in the inverter circuit?

© NIMI NOT TO BE REPUBLISHED

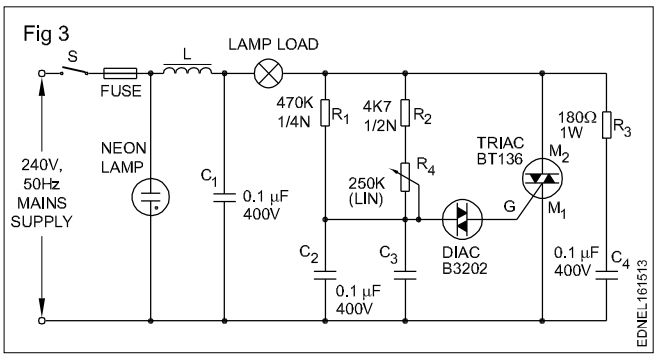

Lamp dimmer cum universal speed controller circuit (Fig 3)

Read and write the Following (Fig 3)

1 What are the power electric component used in the circuit?

2 Why fuse is used in the circuit?

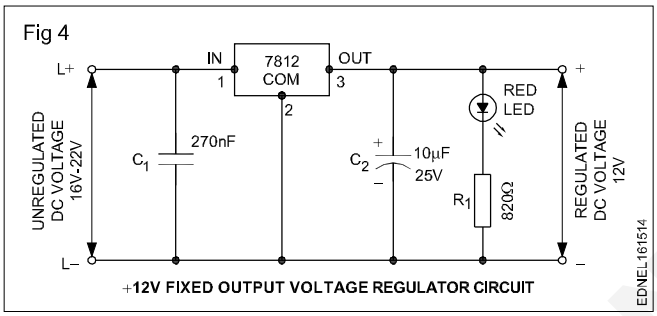

Fig 4 shows the circuit connections of a 12V, 1A regulated power supply using 7812.

Read and write the Following (Fig 4)

1 What is the use of 7812?

2 What is the output of 7812?

3 What type of power supply is used for this circuit?

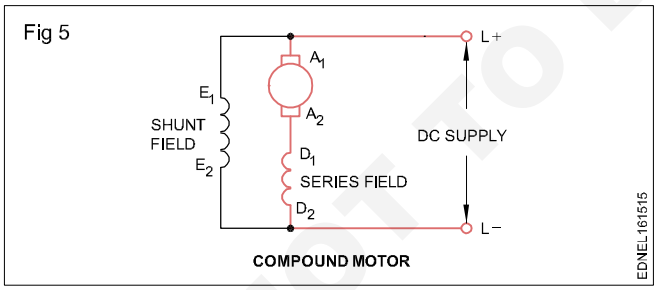

Compound motor (Fig 5)

Read and write the Following (Fig 5)

1 How many coils are used?

2 What is the use of series field?

3 Why shunt field is used?

Control circuit diagram using ELCB (Fig 6)

Read and write the Following (Fig 6)

1 What is the use of ELCB?

2 Expand the term ELCB?

3 What is the function of MCB?

4 Why 5K/1W resistor used in the circuit?

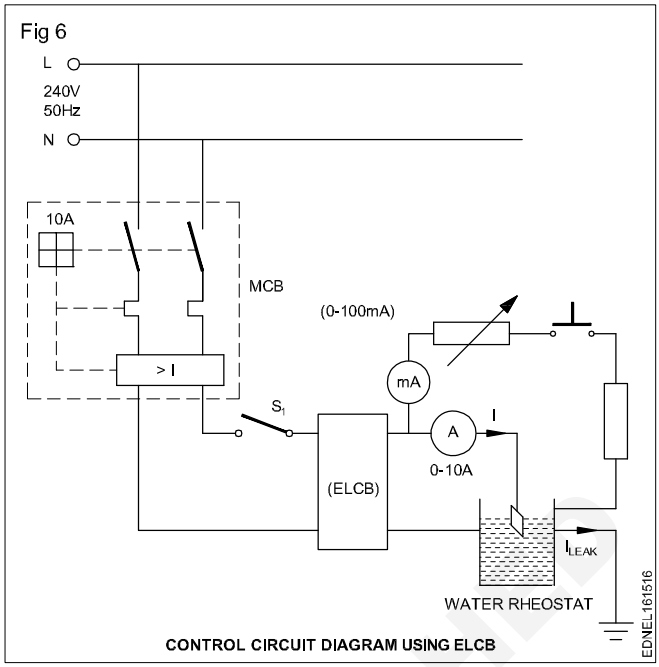

Circuit diagram of residual current ELCB (Fig 7)

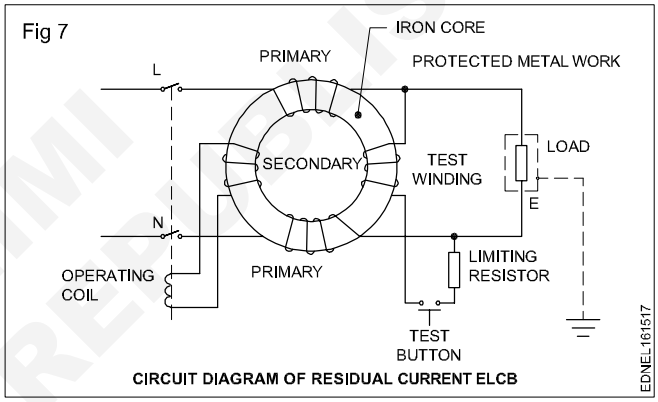

Read and write the Following (Fig 7)

1 What type of core used in the circuit diagram?

2 Why limiting resistor is used?

3 What is the purpose of secondary coil?

Stepped voltage stabilizer-manual (Fig 8)

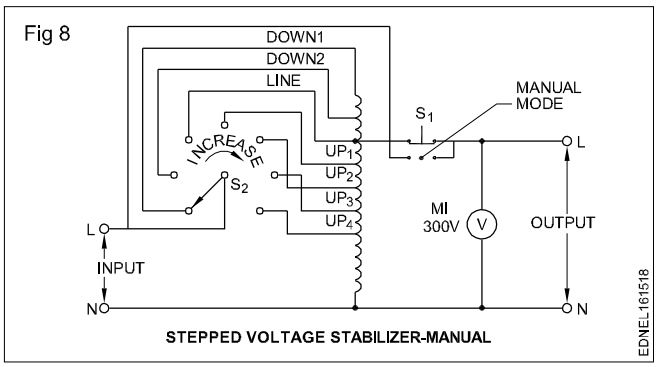

Read and write the Following (Fig 8)

1 What type of switch is used in the diagram?

2 How to increase the voltage?

© NIMI NOT TO BE REPUBLISHED

3-phase squirrel cage motor. (Fig 9)

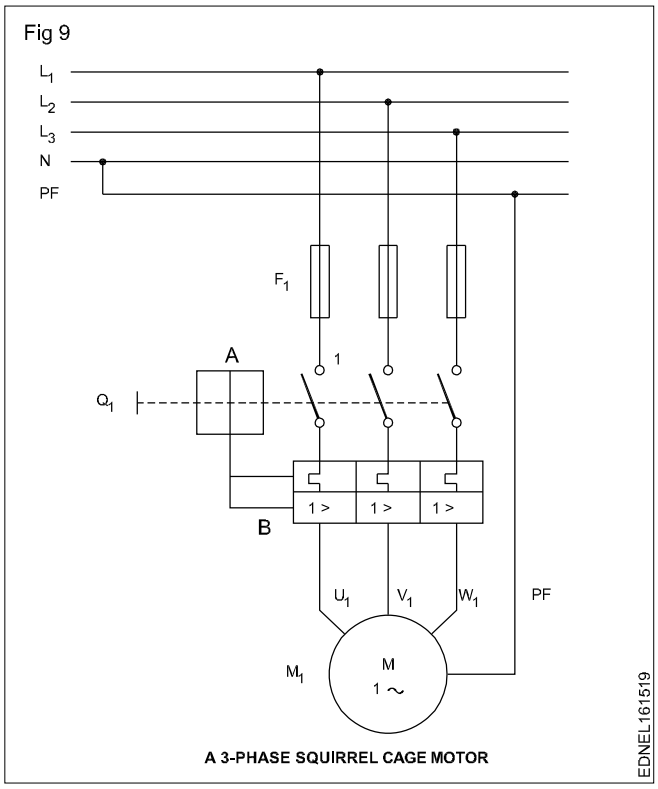

A 3-PHASE SQUIRREL CAGE MOTOR

Read and write the Following (Fig 9)

1 What type of power supply is used?

2 Draw the squirrel cage motor?

3 Explain the 'PF'?

Automatic voltage regulation (Fig 10)

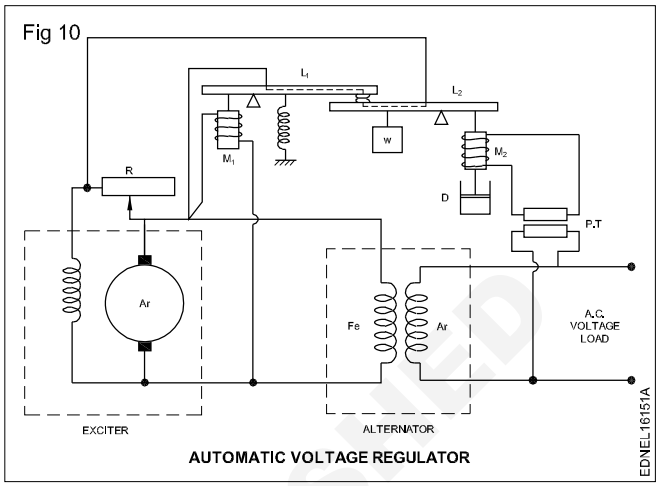

AUTOMATIC VOLTAGE REGULATOR

Read and write the Following (Fig 10)

1 What is the use of R in the diagram?

2 What is the function of alternator?

3 Explain EXCITER?

Connections of 3-phase alternator with load (Fig 11)

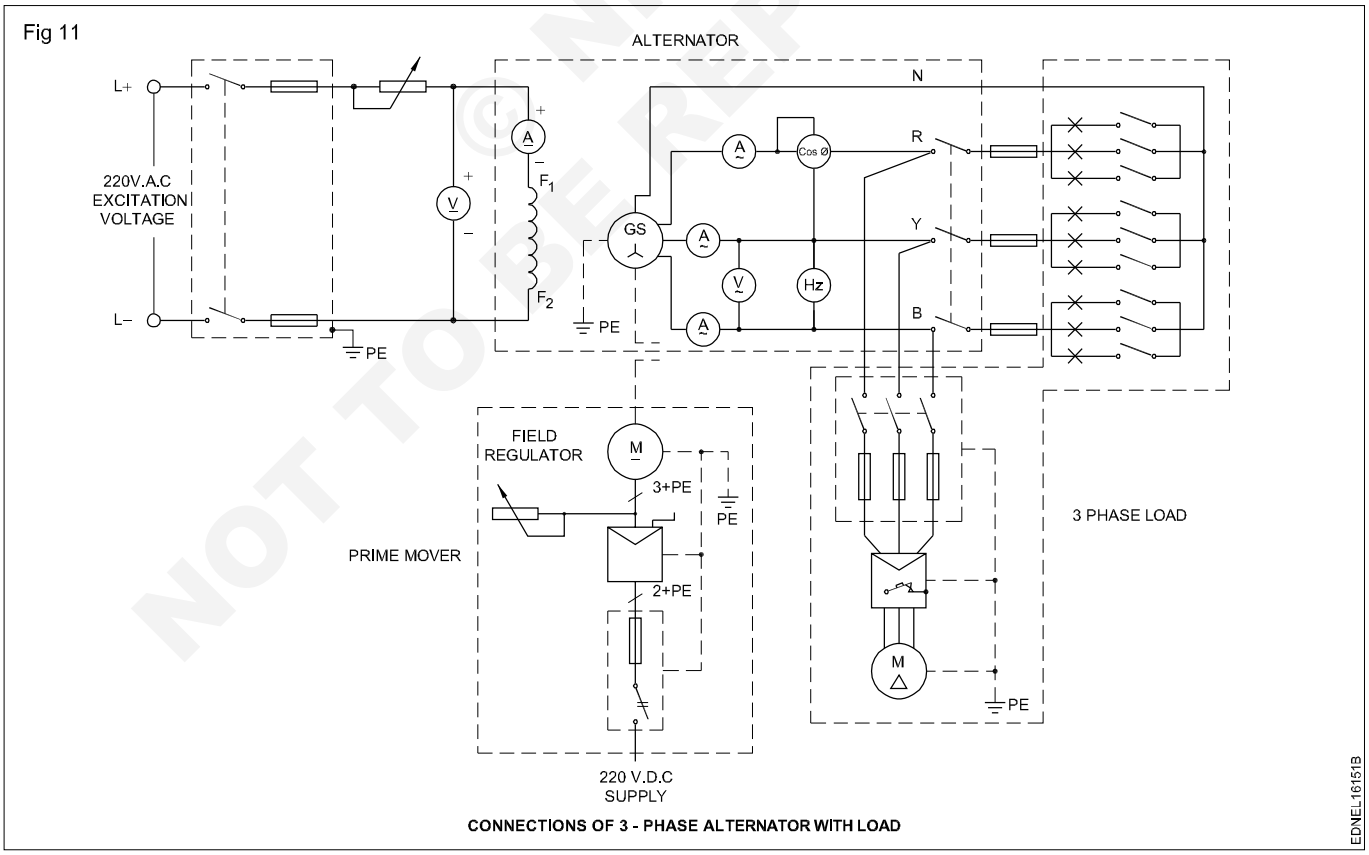

CONNECTIONS OF 3 - PHASE ALTERNATOR WITH LOAD

Read and write the Following (Fig 11)

1 What is the function of prime mover section?

2 How to connect the 3 phase load.

3 What is the use of alternator?

4 What are the safety methods used?

© NIMI NOT TO BE REPUBLISHED

Connection diagram of auto-transformer starter (Fig 12)

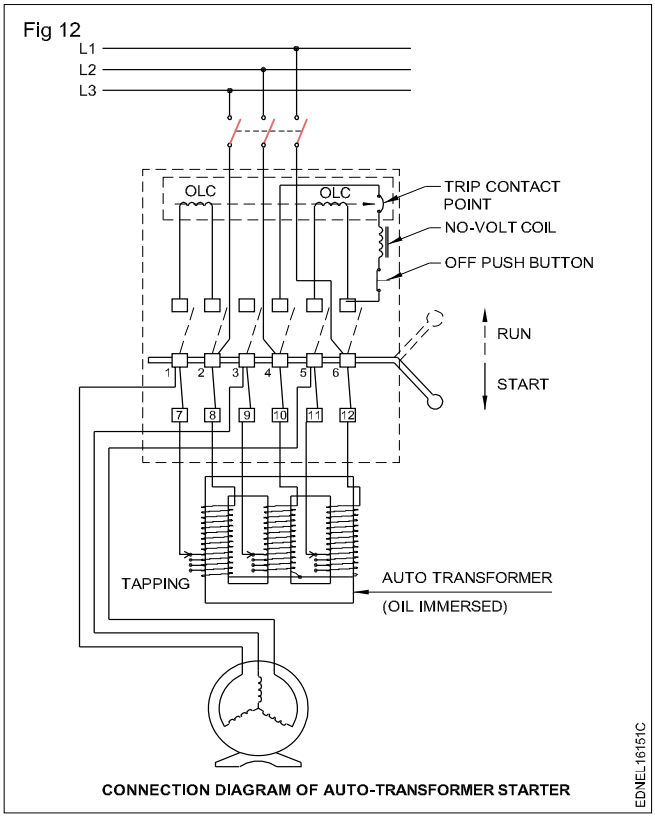

CONNECTION DIAGRAM OF AUTO-TRANSFORMER STARTER

Read and write the Following (Fig 12)

1 Why auto-transformer is used?

2 What is the purpose of auto-transformer immersed in oil?

Wiring diagram of a direct online starter with protective devices (Fig 13)

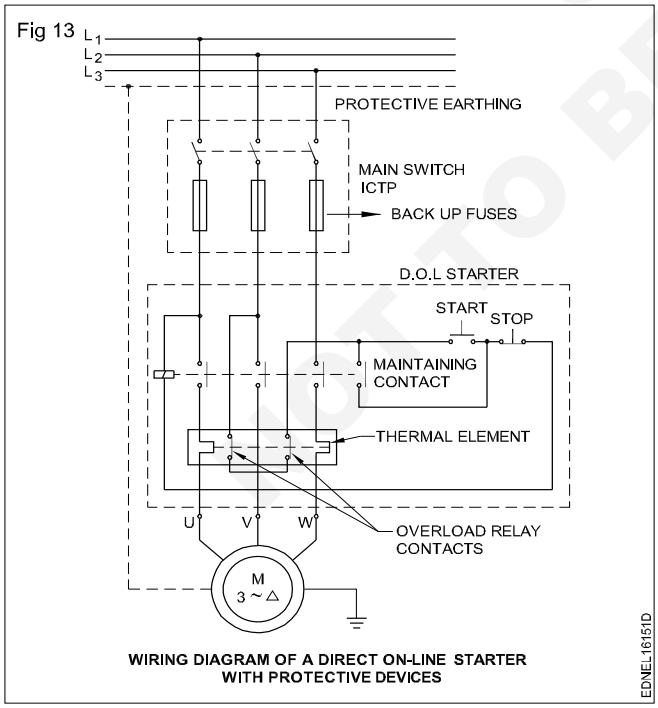

WIRING DIAGRAM OF A DIRECT ON-LINE STARTER WITH PROTECTIVE DEVICES

Read and write the Following (Fig 13)

1 What is the use of DOL starter?

2 How to maintain the contact inDOL starter?

3 What is the purpose of overload relay?

Detecting short circuit (Fig 14)

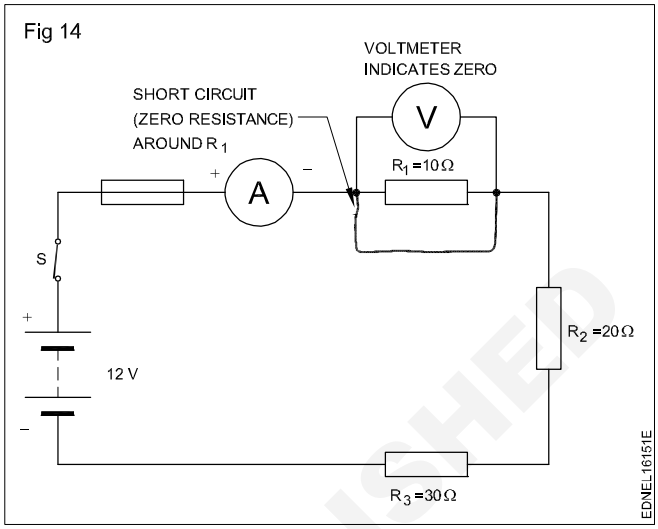

Open circuit in series circuit (Fig 15)

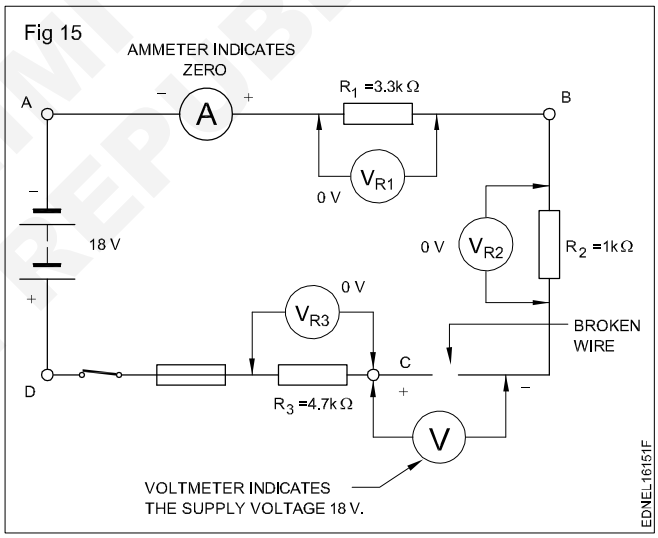

An open circuit results whenever a circuit is broken or is incomplete, and there is no continuity in the circuit.

In a series circuit, open circuit means that there is no path for the current, and no current flows through the circuit. Any ammeter in the circuit will indicate no current as shown in Fig 15.

© NIMI NOT TO BE REPUBLISHED

Shorts in parallel circuit (Fig 16)

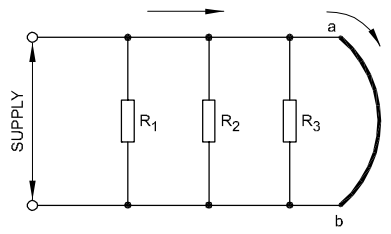

Fig 16

Fig 16 shows a parallel circuit with short between points 'a' and 'b'.

Series type ohmmeter: construction (Fig 17)

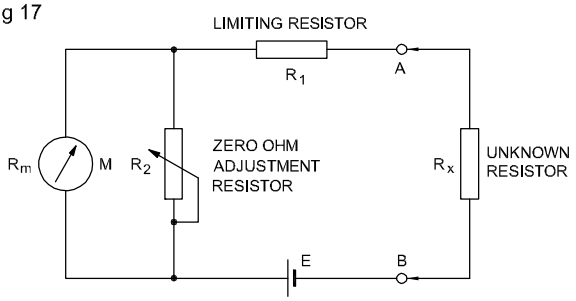

Fig 17

SERIES TYPE OHMMETER

Multiple ohmmeter range (Fig 18)

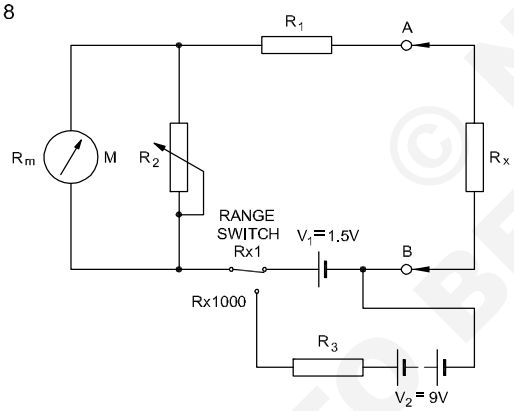

Fig 18

MULTI-RANGE SERIES TYPE OHMMETER

Read and write the Following (Fig 14 to 18)

1 How to find the short circuit in one resistance? (Fig 14)

2 Why broken wire used? (Fig 15)

3 How to measure resistance? (Fig 18)

4 How to find the open circuit in series circuit? (Fig 15)

5 How to find the short circuit in parallel circuit? (Fig 16)

6 What type of ohmmeter is used in Fig 17?

7 What is the purpose of range switch? (Fig 18)

8 How to get the actual value? (Fig 18)

Voltage divider (Fig 19)

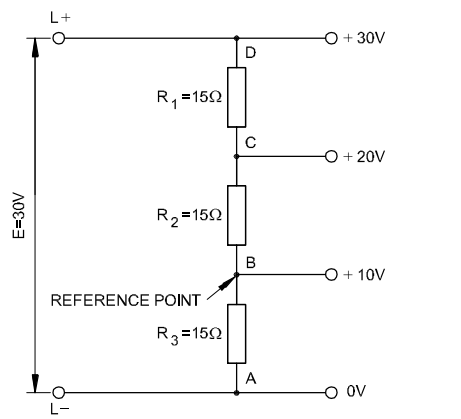

Fig 19

VOLTAGE VALUES ARE GIVEN FOR VOLTAGE DROP TESTS TAKEN ACROSS RESISTORS FROM A TO B (+ 10V), B TO C (+ 10V) AND B TO D (+ 20V). NOTE THAT THE CIRCUIT IS GROUNDED AT REFERENCE POINT B.

Inductor series connection (Fig 20)

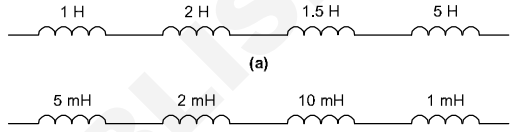

Fig 20

Inductor parallel connection (Fig 21)

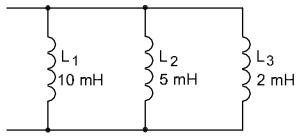

Fig 21

Current flow through a coil connected to a DC source is limited by the wire resistance of the coil only (Fig 22a) Current flow through the same coil connected to an AC source is limited by the wire resistance and the inductive reactance (Fig 22b)

Inductance connected to an AC and DC source (Fig 22)

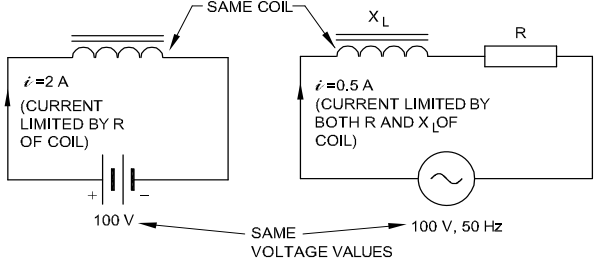

Fig 22

a) DC CIRCUIT b) AC EQUIVALENT CIRCUIT

INDUCTANCE CONNECTED TO AN AC AND DC SOURCE

© NIMI NOT TO BE REPUBLISHED

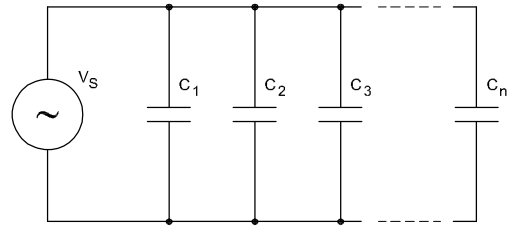

Fig 23

Connection of parallel grouping: Parallel grouping of capacitors is shown in Fig 23 and is analogous to the connection of resistance in parallel or cells in parallel.

Total capacitance: When capacitors are connected in parallel, the total capacitance is the sum of the individual capacitances, because the effective plate area increases. The calculation of total parallel capacitance is analogous to the calculation of total resistance of a series circuit.

CAPACITORS IN PARALLEL

EDNEL16151N

Capacitor connected in parallel (Fig 24)

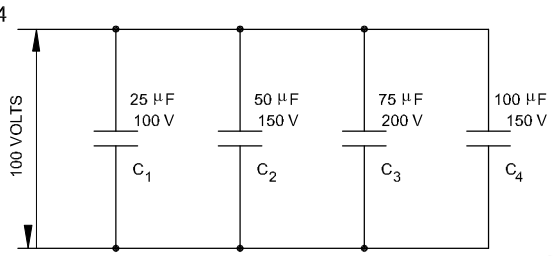

Fig 24

EDNEL16151O

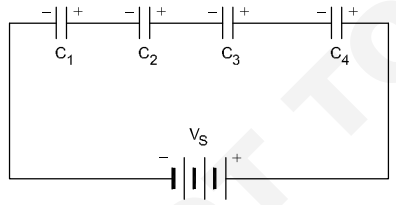

Fig 25

Connection in series grouping: Series grouping of capacitors, as shown in Fig 25 is analogous to the connection of resistances in series or cells in series.

Total capacitance: When capacitors are connected in series, the total capacitance is less than the smallest capacitance value.

SERIES CONNECTION OF CAPACITORS

EDNEL16151P

Read and write the Following (Fig 19 to 25)

1 What type of circuit is shown? (Fig 19)

2 What is the total inductor value? (Fig 20a)

3 Find the total inductor value? (Fig 20b)

4 How to find the 'R' value? (Fig 22)

5 How to find the total capacitance value in parallel connection? (Fig 24)

6 How to find the total capacitance in series circuit? (Fig 25)

Simple diagram of washing machine with heater (Fig 26)

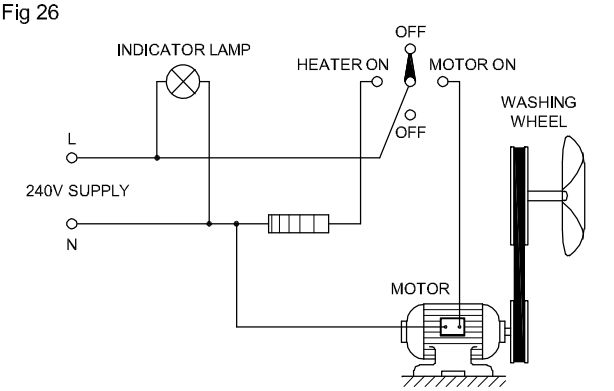

Fig 26

SIMPLE WASHING MACHINE WITH HEATER

EDNEL16151Q

Diagram of a typical portable 5 speed food mixture (Fig 27)

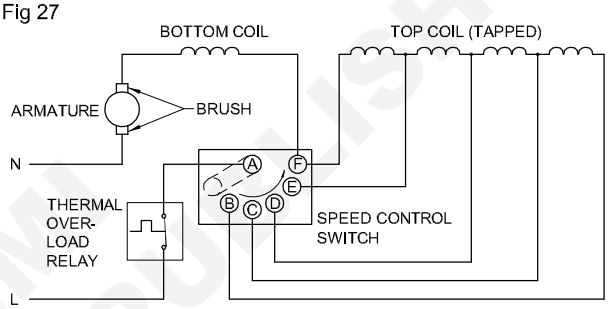

Fig 27

SCHEMATIC DIAGRAM OF A TYPICAL PORTABLE 5 SPEED FOOD MIXER

EDNEL16151R

Electronic fan regulators (Fig 28)

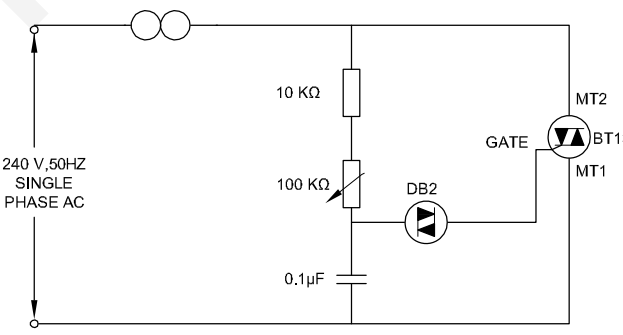

Fig 28

CIRCUIT DIAGRAM

EDNEL16151S

It is an electronic controlling device which regulates / controls the speed of the fan.

The conventional type regulators which are bulky in size, use a tapped resistor to control the speed of fan, consumes considerable amount of energy. The number of speed can be achieved is only limited upto 5 different speed. But the electronic regulators over come these problems by using electronic components. Circuits diagram of electronic regulator using triac and diac is given in Fig 28.

© NIMI NOT TO BE REPUBLISHED

Electrical circuit diagram of dielectric test unit (Fig 29)

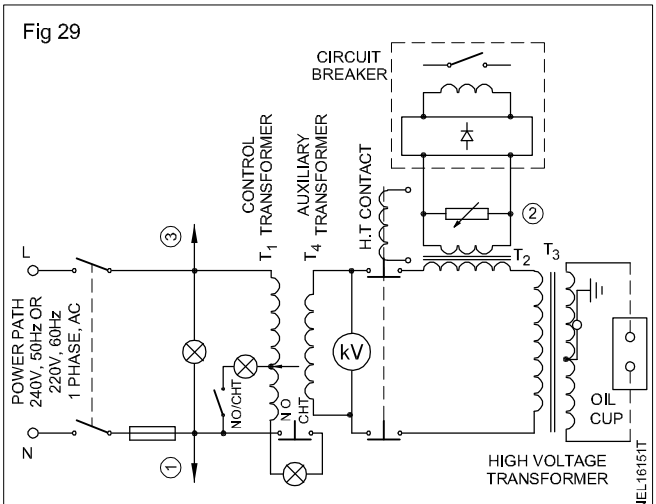

Fig 29

CIRCUIT DIAGRAM OF DIELECTRIC TEST

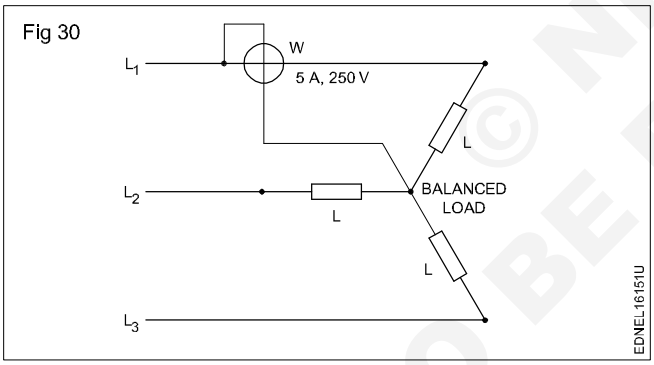

Fig 30

Single wattmeter method: Fig 30 shows the circuit diagram to measure the three-phase power of a star-connected, balanced load with the neutral point accessible the current coil of the wattmeter being connected to one line, and the voltage coil between that line and neutral point. The wattmeter reading gives the power per phase. So the total is three times the wattmeter reading.

Power/phase = $3V_PI_P \cos\theta = 3P = 3W$.

Read and write the Following (Fig 26 to 30)

1 How washing machine works?

2 What is the purpose washing wheel in the diagram? (Fig 26)

3 How food mixer works? (Fig 27)

4 How speed is controlled in fan regulator circuit? (Fig 28)

5 What is the the purpose of BT 136? (Fig 28)

6 What is the use of 100KΩ potentiometer? (Fig 28)

7 How to test the dielectric? (Fig 29)

8 Why high voltage transformer is used? (Fig 29)

9 How to measure the three phase power? (Fig 30)

10 What is the safety required while testing dielectric? (Fig 30)

Schematic diagram of a geyser (Fig 31)

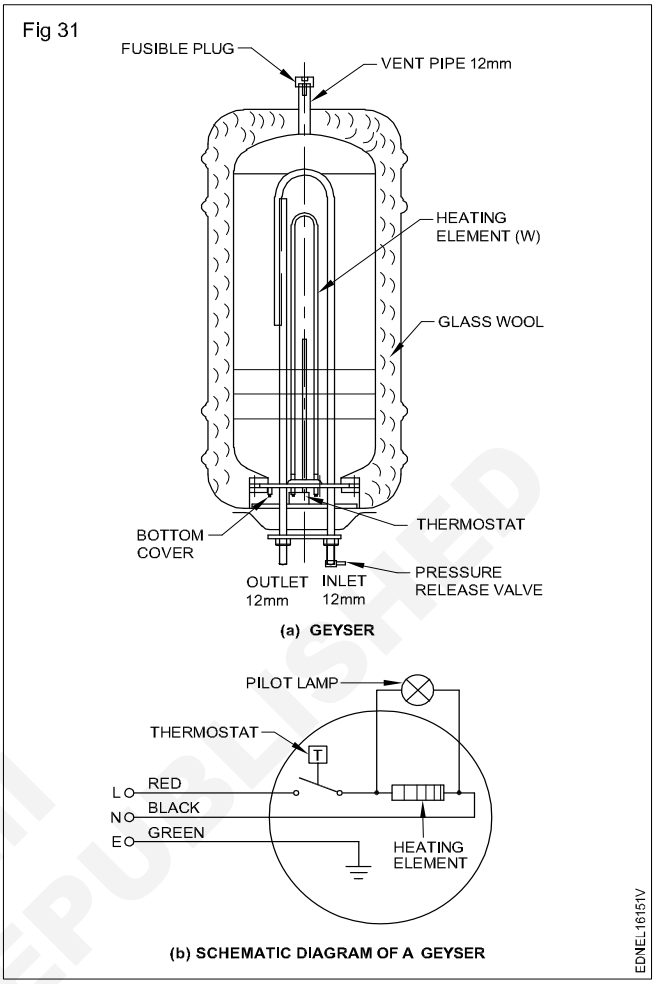

Fig 31

Measurement of insulation resistance between the body and the terminals (Fig 32)

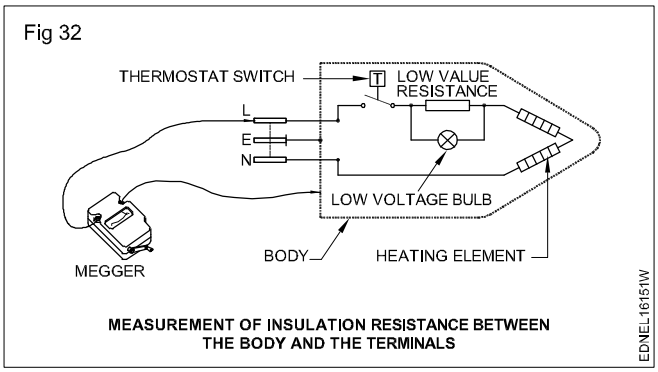

Fig 32

MEASUREMENT OF INSULATION RESISTANCE BETWEEN THE BODY AND THE TERMINALS

Short circuit for determination of copper loss of a single phase transformer (Fig 33)

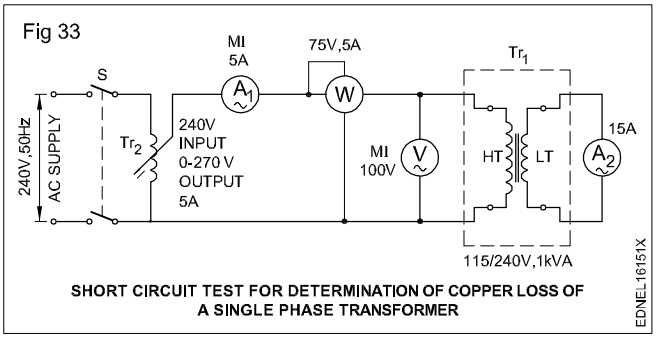

Fig 33

SHORT CIRCUIT TEST FOR DETERMINATION OF COPPER LOSS OF A SINGLE PHASE TRANSFORMER

© NIMI NOT TO BE REPUBLISHED

Read and write the Following (Fig 31 to 33)

1 What is the purpose of thermostat? (Fig 31)

2 What is the use of pressure release valve? (Fig 31)

3 Why glass wool is used in geyser? (Fig 31)

4 What is the use of heating element? (Fig 32)

5 Why thermostat switch is used? (Fig 32)

6 What is the use of transformer? (Fig 33)

Circuit diagram for determining the efficiency of transformer (Fig 34)

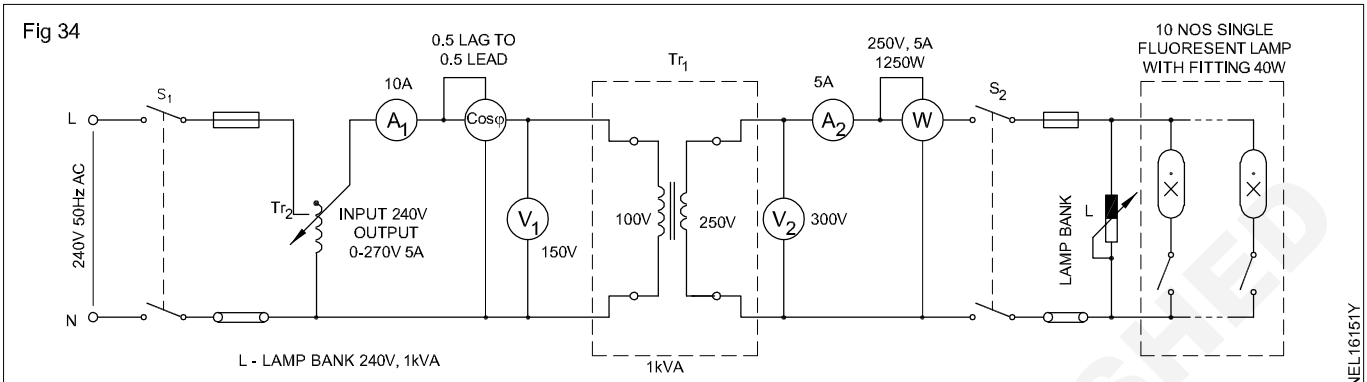

Fig 34

CIRCUIT DIAGRAM FOR DETERMINING OF EFFICIENCY OF TRANSFORMER

Connection diagram of semi automatic washing machine (Fig 35)

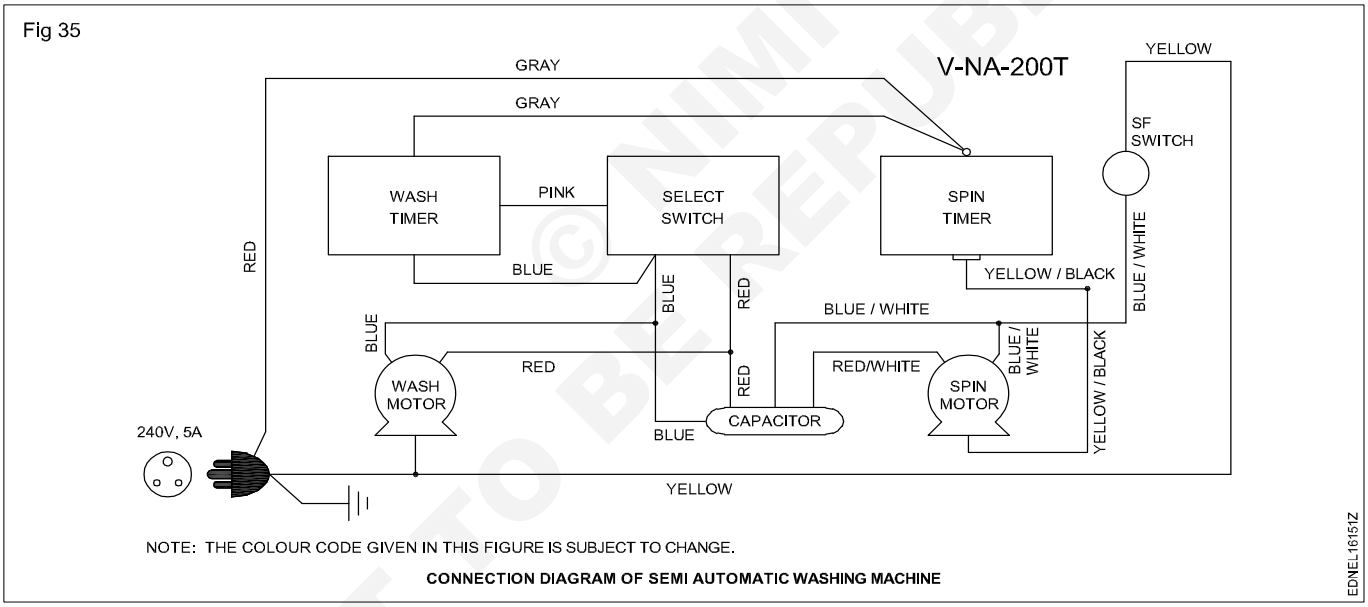

Fig 35

NOTE: THE COLOUR CODE GIVEN IN THIS FIGURE IS SUBJECT TO CHANGE.

CONNECTION DIAGRAM OF SEMI AUTOMATIC WASHING MACHINE

Read and write the Following (Fig 34&35)

1 What is the disadvantage of semi automatic washing machine?

2 What is the purpose of spin motor?

3 Why SF switch is used?

4 How to check the efficiency of transformer? (Fig 34)

5 What is the purpose of 1KVA transformer? (Fig 34)

6 What is the advantage of select switch?

7 Explain wash timer and spin timer?

8 How wash motor and spin motor works?

9 Why color codes are used in connecting wires?

© NIMI NOT TO BE REPUBLISHED

Reading of electrical layout drawing

Layout diagram

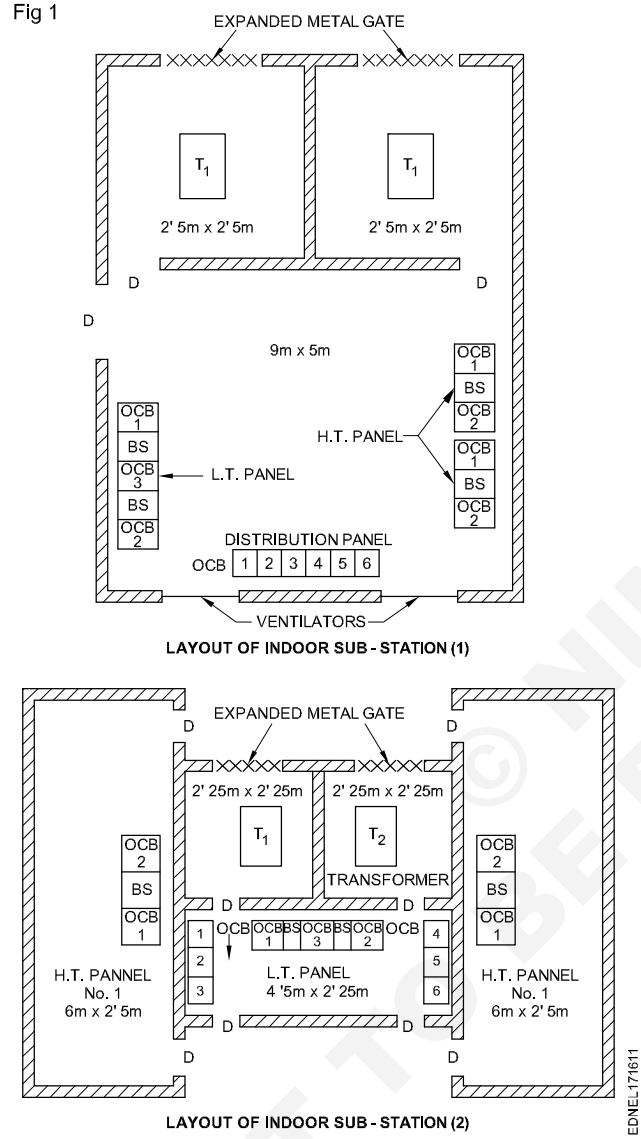

Fig 1

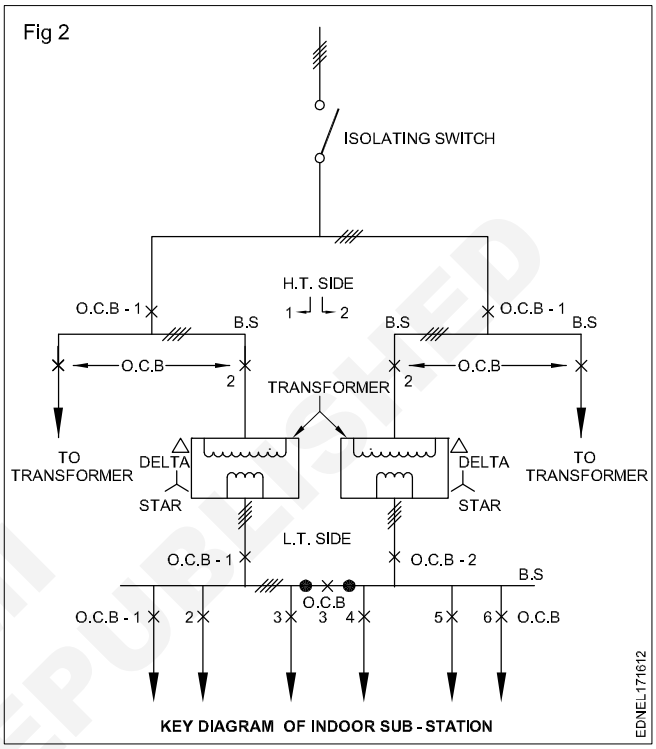

Fig 2

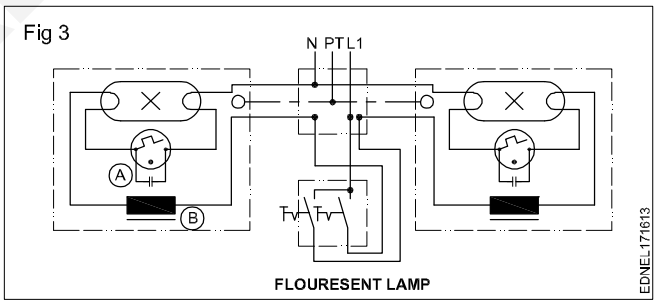

Fig 3

Read and write the Following (Fig 1,2&3)

1 Why key diagram is necessary?

2 How to make layout diagram for Indoor sub-station?

3 What is the purpose of distribution panel?

4 What is the safety precaution required for indoor-sub-station?

NOT TO BE REPUBLISHED © NIMI

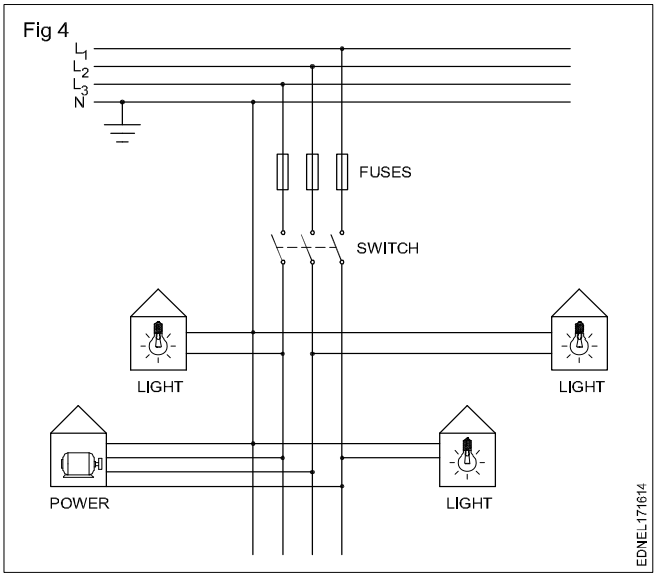

Fig 4

This offers the possibility of supplying three-phase, as well as single-phase current, to users simultaneously. Supply to buildings can be arranged as in the given example. (Fig 4)

However, certain equipment which needs single or two phase supply can be connected to the individual phases so that the phases will be differently loaded, and this means that there will be unbalanced loading of the phases of the four-wire, three-phase network.

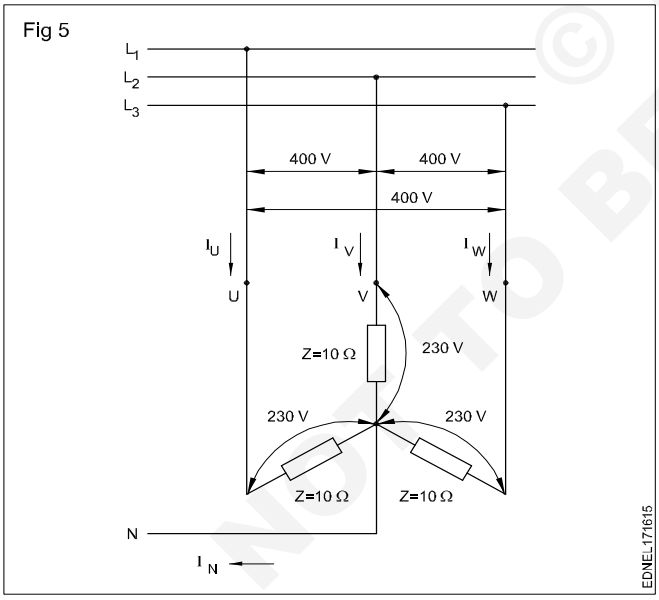

Fig 5

Balanced load in a star connection: In a star connection, each phase current is determined by the ratio of phase voltage and load impedance `Z'. (Fig 5)

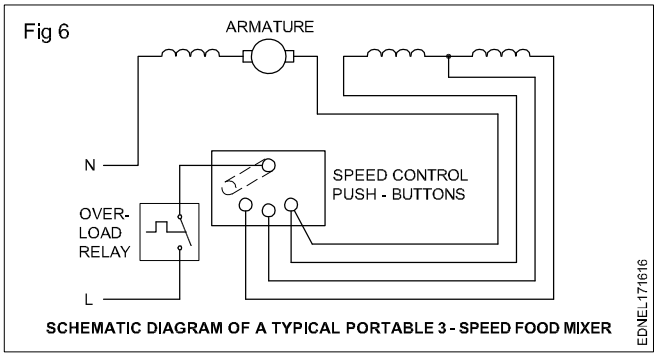

Fig 6

Schematic diagram of a typical portable 3-speed food mixer (Fig 6)

SCHEMATIC DIAGRAM OF A TYPICAL PORTABLE 3 - SPEED FOOD MIXER

Advantages of AC over DC:

1 AC voltages can be raised or lowered with ease. This makes it ideal for transmission purposes.

2 Large amounts of power can be transmitted at high voltage and low currents with minimum loss.

3 Because the current is low, smaller transmission wires can be used to reduce installation and maintenance costs.

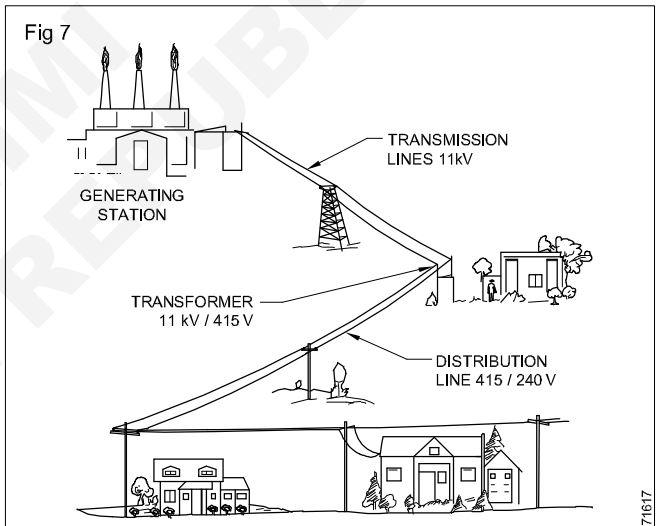

Fig 7

Power transmission and distribution (Fig 7)

TRANSMISSION AND DISTRIBUTION LINES FROM GENERATING STATION TO RESIDENCES

Read and write the Following (Fig 4 to 7)

1 How the phase current is determined? (Fig 5)

2 What is load impedance? (Fig 5)

3 What is unbalanced load? (Fig 4)

4 What are the advantage of AC over DC?

5 What is the use of overload relay? (Fig 6)

6 What is the purpose of speed control panel button? (Fig 6)

7 How power is distributed from generation station to residence? (Fig 7)

© NIMI NOT TO BE REPUBLISHED

Two single phase transformer connected in parallel (Fig 8)

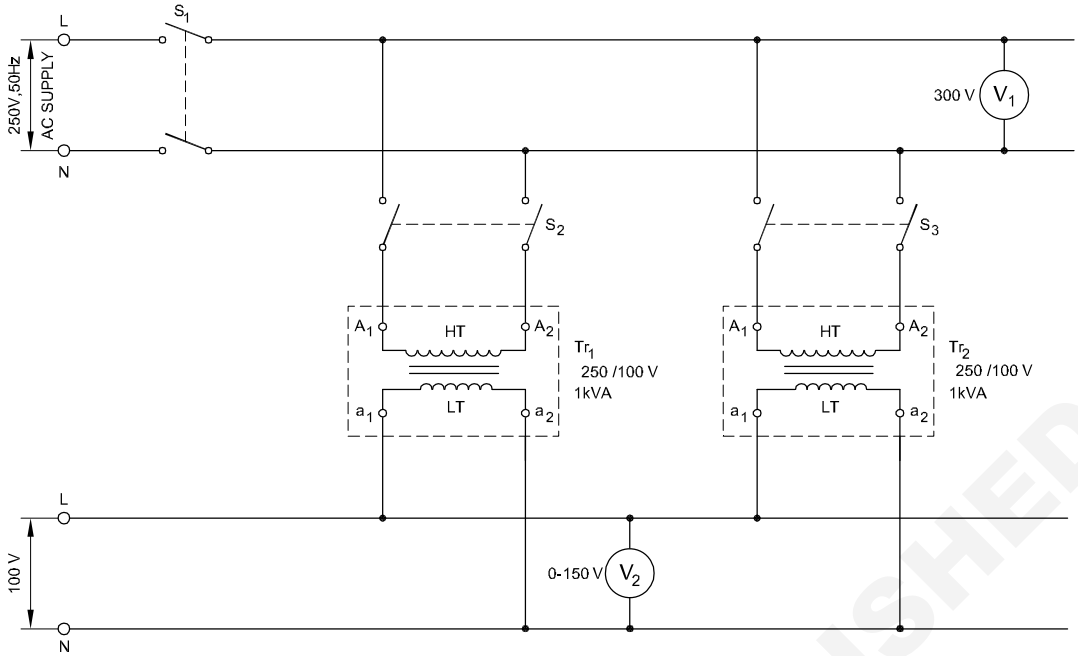

Fig 8

TWO SINGLE PHASE TRANSFORMERS CONNECTED IN PARALLEL

Conduit layout diagram of pump set (Fig 9)

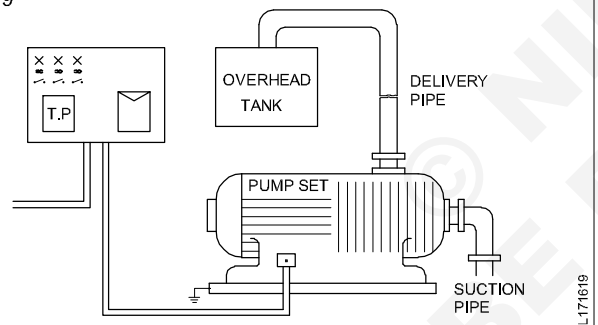

Fig 9

CONDUIT LAYOUT DIAGRAM OF PUMP SET

Floor plan (Fig 10)

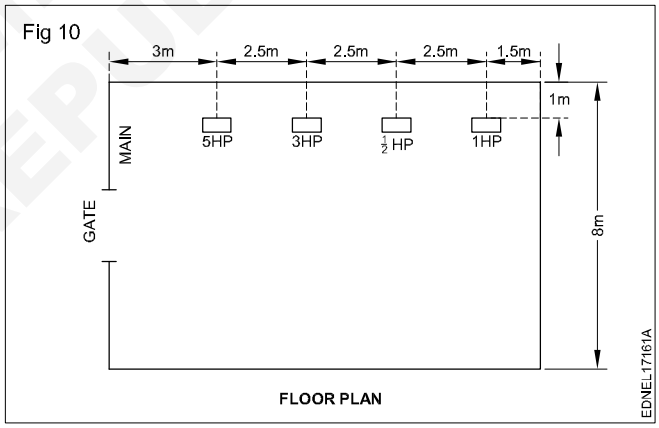

Fig 10

FLOOR PLAN

Single line diagram of power wiring in workshop (Fig 11)

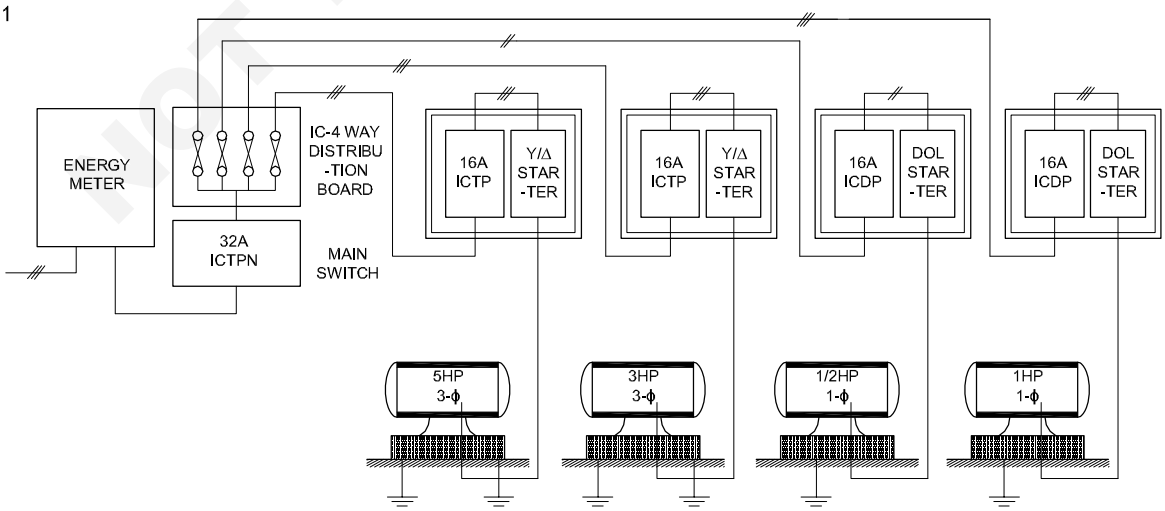

Fig 11

SINGLE LINE DIAGRAM OF POWER WIRING IN WORKSHOP

NOT TO BE REPUBLISHED © NIMI

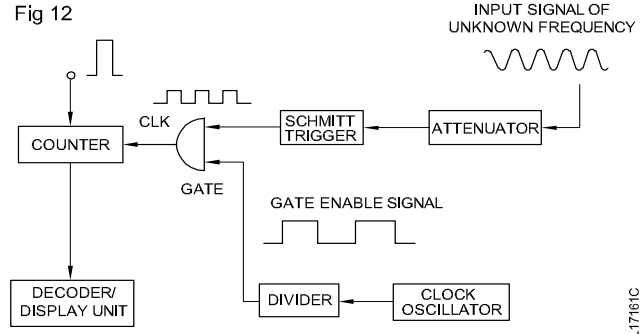

Fig 12

The simplified form of block diagram of frequency counter is in Fig 12. It consists of a counter with its associated display/decoder circuitry, clock oscillator, a divider and an AND gate. The counter is usually made up of cascaded Binary Coded Decimal(BCD) counters and the display/ decoder unit converts the BCD outputs into a decimal display for easy monitoring.

Digital power factor meter:

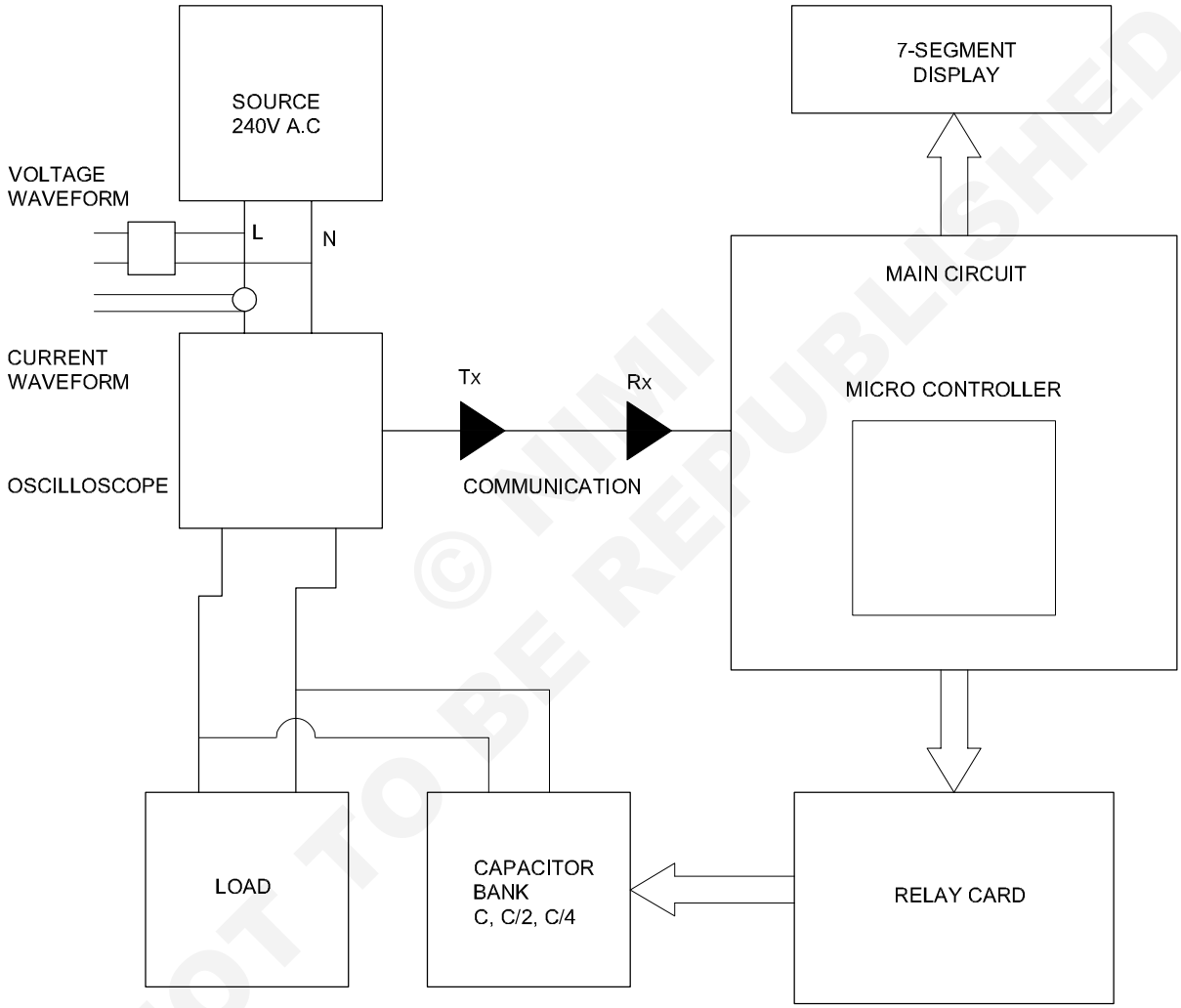

Fig 13

The Fig 13 Shows the block diagram of digital power factor meter.

BLOCK DIAGRAM OF FREQUENCY COUNTER

BLOCK DIAGRAM OF APFC

© NIMI NOT TO BE REPUBLISHED

Read and write the Following (Fig 8 to 13)

1 How to connect single phase transformer in parallel? (Fig 8)

2 What is the function of 1KVA transformer? (Fig 8)

3 How to make conduit layout diagram of pump set? (Fig 9)

4 How microcontroller works? (Fig 13)

5 What is the use of suction pipe? (Fig 9)

6 How to make a single line diagram? (Fig 11)

7 What is the use of frequency counter? (Fig 12)

8 What is the function of relay card? (Fig 13)

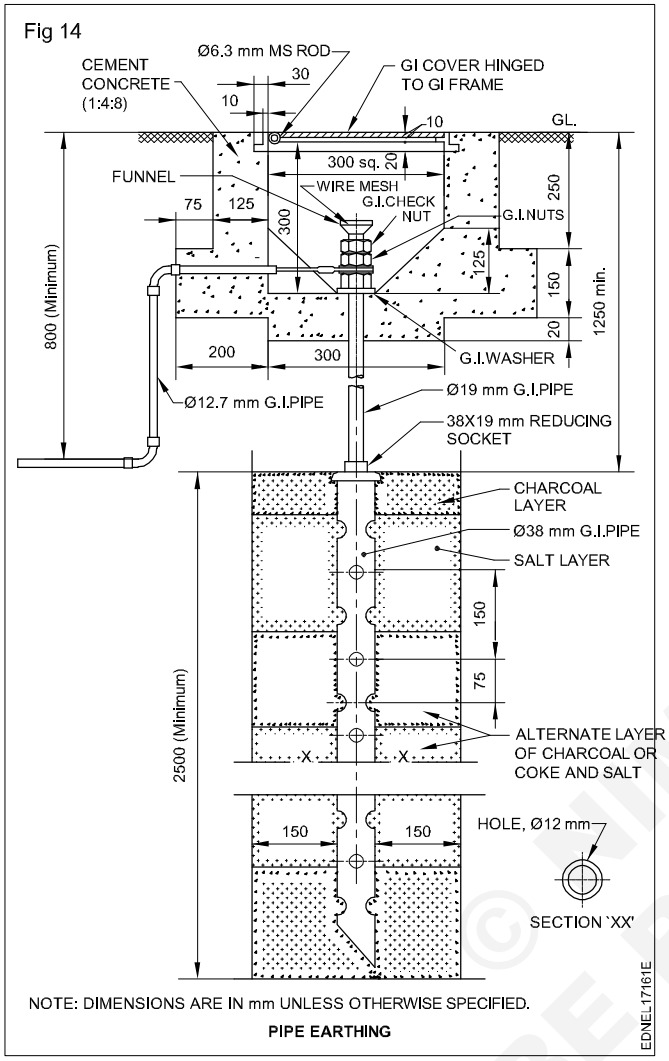

Rod and pipe electrodes (Fig 14): These electrodes shall be made of metal rod or pipe having a clean surface not covered by paint, enamel or other poorly conducting material.

Read and write the Following (Fig 14 to 15)

1 What is the length of pipe electrode?

2 Why charcoal layer is used?

3 Why plate earthing is necessary?

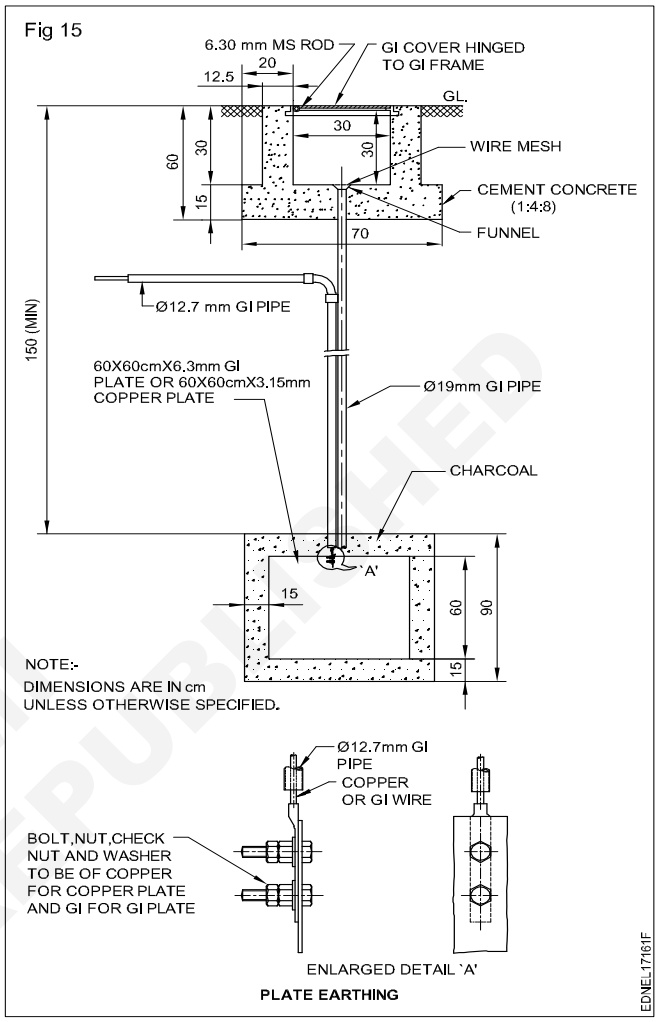

Plate electrodes (Fig 15): Plate electrodes, when made of galvanised iron or steel, shall not be less than 6.3 mm in thickness. Plate electrodes of copper shall be not less than 3.15 mm in thickness. Plate electrodes shall be of a size, at least 60 cm by 60 cm.

4 Which material is used for plate electrodes?

5 Why cement concrete is used in pipe earthing?

6 What is the internal diameter of the pipe electrodes?

7 Differentiate pipe earthing and plate earthing?

NOT TO BE REPUBLISHED © NIMI